BeCALM: Division Concepts

Beginning Curriculum for Adults Learning Math Remote-Ready Curriculum

STUDENT PACKET

Created with funding from the Adult and Community Learning Services division of the Massachusetts Department of Elementary and Secondary Education by the SABES Mathematics and Adult Numeracy Curriculum & Instruction PD Center, which is managed by TERC, Inc.

Acknowledgements

The activities on pages 11–13, 17, 31, 38, 45, 61–62, 63–66, 68, 70, 73–74, 89–91:
EMPower Plus book *Everyday Number Sense: Mental Math and Visual Models*

The activities on pages 16 and 41: OpenMiddle.com

UNIT 1: Division as Equal Sharing

Financial Literacy: Loans and Debt

1. I try to avoid having any debt or borrowing any money.

   ○ Not true about me
   ○ A little true about me
   ○ Very true about me

2.

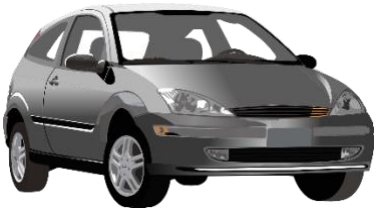

I am willing to borrow money for certain things: for example, to buy a car, or to pay for college.

   ○ Not true about me
   ○ A little true about me
   ○ Very true about me

3. If I have to borrow money, I would prefer to borrow from a:

   ○ Person I know
   ○ Credit card
   ○ Payday loan provider
   ○ Bank
   ○ The government

Common Types of Loans/Debt

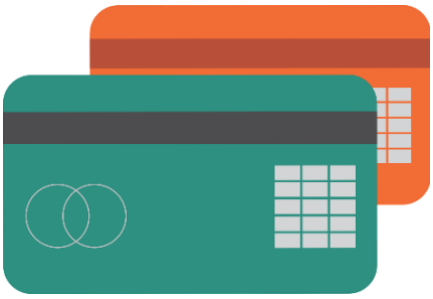

Credit Cards: Credit cards allow you to borrow money and pay it back with monthly payments. If you pay back the whole amount each month, you don't pay any interest. If you don't, the interest rates can be pretty high.

Payday Loans: These are short-term loans that are meant to be paid back within a week or two. They come from payday loan and check cashing businesses. They often have very high fees and very high interest rates.

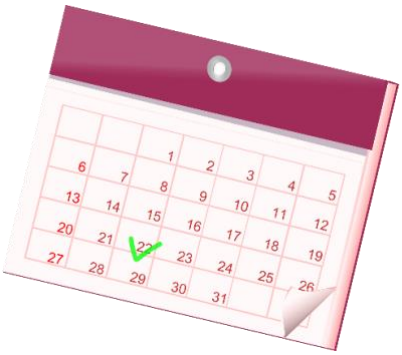

Auto loan: This is a loan to buy a car. The dealership will usually offer a loan when you buy the car, which allows you to pay back the price of the car in monthly payments, plus interest.

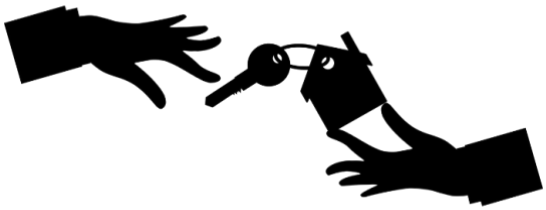

Mortgages: This is a loan to buy a house. Mortgages usually come through a bank. You usually must apply and have the mortgage approved before you can close on the house. ("to close" means to complete the sale of a house)

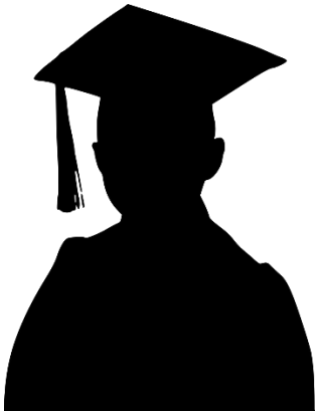

Student Loans: These are loans for college or other higher education. The federal government offers student loans with fairly low interest rates and a variety of borrower protections. There are also private student loans offered through banks, although the interest rates are usually higher.

Vocabulary List for This Unit

Word	Definition	Example

Word	Definition	Example

Out to Dinner

Four friends go out to dinner. They decide to share the bill evenly. For each bill, figure out how much each friend should pay. Then write an equation.

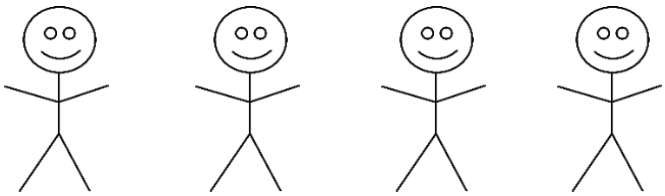

$44

$56

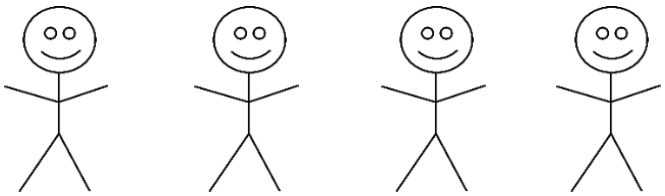

$72

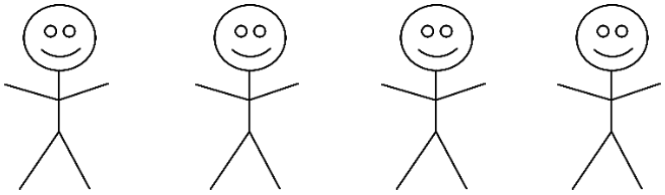

$104

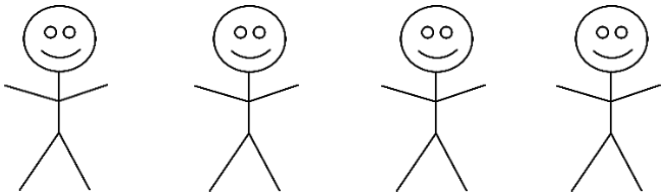

Easy Payments

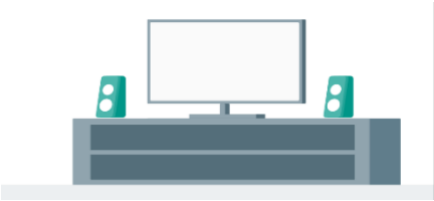

Figure how much you would pay each month if you spread out the payments.

Expensive items are often paid off over several months.

$360 over 3 months

$360 over 4 months

$360 over 6 months

$360 over 12 months

Extension: Easy Payments

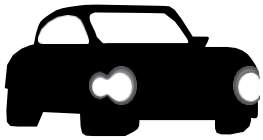

Figure how much you would pay each month if you spread out the payments.

Expensive items are often paid off over several months.

$9,600 over 3 months

$9,600 over 4 months

$9,600 over 6 months

$9,600 over 12 months

Source: EMPower Plus book Everyday Number Sense: Mental Math and Visual Models

Four Ways to Write Division

Division can be written in several ways.

If this is a picture of one candy bar... 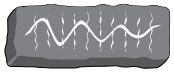

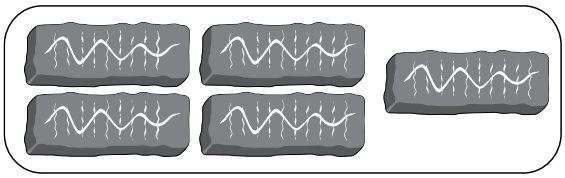

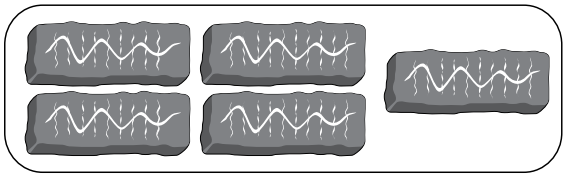

This would mean 10 candy bars divided between 2 people.

$2\overline{)10}$	$10 \div 2$	$\frac{10}{2}$	**10 divided by 2**

Be careful: The order of the numbers makes a difference in division.

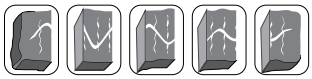

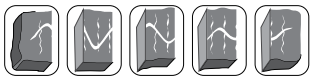

But the representations below mean 2 candy bars divided among 10 people.

$10\overline{)2}$	$2 \div 10$	$\frac{2}{10}$	**2 divided by 10**

Complete each row by writing the division three other ways.

$8\overline{)56}$	$56 \div 8$	$\frac{56}{8}$	56 divided by 8
	$30 \div 5$		
$6\overline{)180}$			
	$40 \div 1$		
			2 divided by 7
		$\frac{x}{y}$	
			m divided by 10
$\$.50\overline{)\$10.00}$			

Source: EMPower Plus book Everyday Number Sense: Mental Math and Visual Models

Which Is Not the Same?

Order makes a difference in division:
10 ÷ 5 is not the same as 5 ÷ 10!

Choose the one expression that is NOT the same as the others.

Set 1	**Set 2**
a. 28 ÷ 7 **b.** 28 divided by 7 **c.** $28\overline{)7}$ **d.** $\frac{28}{7}$	**a.** $\frac{3}{60}$ **b.** 60 ÷ 3 **c.** 3 **d.** $\frac{60}{3}$
Set 3	**Set 4**
a. 10 divided by 60 **b.** (64 – 4) ÷ 10 **c.** $10\overline{)60}$ **d.** $\frac{60}{10}$	**a.** (100 + 80) ÷ 4 **b.** (100 + 80) ÷ 4 **c.** 100 +(80 ÷ 4) **d.** (100 ÷ 4) + 20 **e.** 25 + 20

Source: EMPower Plus book Everyday Number Sense: Mental Math and Visual Models

Monthly Payments Dialogue

Sales representative:	The total for the washing machine is $600.
Customer:	Do you offer **financing**?
Sales rep:	Yes, we can offer you financing with **zero interest** for 3, 6, or 12 months.
Customer:	Let's see. If I pay the total in 3 months, my monthly payments would be _____. That's a little high for me.
Sales rep:	If you choose the 12-month financing, you would only have to pay _____ each month.
Customer:	That's true, but I would like to pay it off sooner. I'll pay it back in 6 months. Then I will pay _____ **per** month, which I can afford.

Open Middle: Multiplying Multiples of Ten

Put digits in the boxes to make the product as close to 500 as possible.

$$\square \times \square 0 = \square\square\square$$

Source: https://www.openmiddle.com/multiplying-multiples-of-ten-2 by Robert Kaplinsky
Open Middle© problems are licensed under a Creative Commons Attribution-NonCommerical-ShareAlike 4.0 International License

Test Practice

1. Thirty people were waiting to check out at the store. If the three check-out lines were equal, how many people were in each line? Which of the following expressions matches the story?

(a) 3 divided by 30

(b) 30 divided by 3

(c) $\frac{3}{30}$

(d) 3×30

(e) $\frac{10}{30}$

2. The car insurance payment is $789.50 a year. If Jo pays it quarterly (4 times per year), that means she pays about how much each time?

(a) Less than $10

(b) Less than $100

(c) About $150

(d) About $200

(e) About $400

Source: EMPower Plus book Everyday Number Sense: Mental Math and Visual Models

Exit Ticket/Homework

Choose one of the options below.

Choice 1: Create a payment plan to pay back $120.

Choice 2: Create a payment plan to pay back $450. The monthly payment cannot be higher than $100.

Name _____ Date _____

Division Concepts: Unit 1, Division as Equal Sharing

Objective	My Progress (Struggling, Learning, Mastery)
I can divide an amount by sharing or passing out the amount into equal groups.	
I can read and write division equations correctly.	
I can write expressions equal to a target number. (Number of the Day)	
I can write true equations with operations on both sides.	
I can keep working on a challenging problem even if I don't understand it right away.	

UNIT 2: Connecting Multiplication and Division

Financial Literacy: Problem Solving

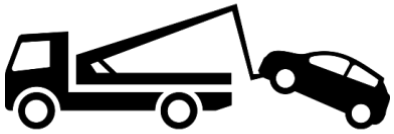

Sten is having a very difficult month. He got laid off from his job, and his unemployment checks have not come yet. Last week, his car broke down, and it will cost $500 to fix it. He has $600 in the bank, but he also has to pay rent next week, and he needs to buy groceries. Sten is not sure what to do.

1. What are some options?

2. Choose one and list the pros and cons of that option.

Pros	Cons

3. After hearing about the pros and cons of different options, what do you think Sten should do and why?

Financial Literacy: Saving

I save money every month, even if I can only save a small amount.

- ○ Not true about me
- ○ A little true about me
- ○ Very true about me

If I have extra money, I usually end up spending it.

- ○ Not true about me
- ○ A little true about me
- ○ Very true about me

When I save money, I:

- ○ Keep it as cash
- ○ Give it to someone else to hold on to
- ○ Put it in a savings or checking account
- ○ Use financial products like a CD or a savings bond
- ○ Invest it
- ○ Other:_____

Vocabulary List for This Unit

Word	Definition	Example

Word	Definition	Example

Multiplication and Division (with Arrays)

Arrays can show both multiplication and division.

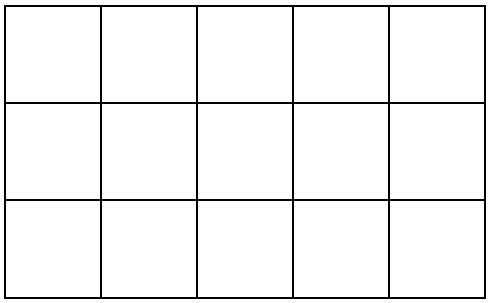

For example, this 5 by 3 array has 15 squares.

How can you see each of these multiplication and division equations in the array above?

$3 \times 5 = 15$	$15 \div 5 = 3$
$5 \times 3 = 15$	$15 \div 3 = 5$

The related multiplication and division equations for an array are called a **fact family**.

Fact Families

Write the fact family for each array.

_____ × _____ = _____ _____ ÷ _____ = _____

_____ × _____ = _____ _____ ÷ _____ = _____

_____ × _____ = _____ _____ ÷ _____ = _____

_____ × _____ = _____ _____ ÷ _____ = _____

_____ × _____ = _____ _____ ÷ _____ = _____

_____ × _____ = _____ _____ ÷ _____ = _____

_____ × _____ = _____ _____ ÷ _____ = _____

_____ × _____ = _____ _____ ÷ _____ = _____

_____ × _____ = _____ _____ ÷ _____ = _____

_____ × _____ = _____ _____ ÷ _____ = _____

_____ × _____ = _____ _____ ÷ _____ = _____

_____ × _____ = _____ _____ ÷ _____ = _____

Inequalities

Inequalities are math sentences where the two sides are NOT equal.

We use symbols to show which side is larger.

smaller < larger

$2 < 5$

larger > smaller

$5 > 2$

The symbol opens towards the larger amount.

Inequalities Practice

Practice writing the correct symbol to make each inequality true (< or >).

3	8
12	9
10 + 1	13
20	6 × 3
3 × 2	18 ÷ 2
20 ÷ 5	36 ÷ 3
40 ÷ 2	60 ÷ 4
42 ÷ 3	50 ÷ 5

Talking About Inequalities

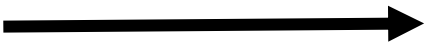

When we read inequalities, we read from left to right.

The word describes the first number (or expression).

2 < 5

"Two is ***less*** than five."

(less describes the 2)

5 > 2

"Five is ***more*** than two."

(more describes the 5)

<u>Note:</u> It is also common to use the word "greater".

5 > 2

"Five is ***greater*** than two."

Practice reading the inequalities on the previous page.

Two Truths and a Lie

Two of these statements are true, and one is false.

Can you find the lie?

A) $4 \times 2 > 7$

B) $5 + 5 < 4 + 4 + 4$

C) $6 \times 3 > 10 \times 2$

Two of these statements are true, and one is false.

Can you find the lie?

A) $10 \div 2 > 5 \times 2$

B) $2 \times 3 + 2 < 12$

C) $6 \div 3 < 24 \div 6$

How Do You See It—Multiplication or Division?

John just got a new car that gets 50 miles per gallon. If he is planning to drive 500 miles, how many gallons will he use?

a) How did you solve the problem above? Did you think of it as a division problem or a multiplication problem?

b) Now solve the problem using the **inverse operation** and write the expression or equation used.

Source: EMPower Plus book Everyday Number Sense: Mental Math and Visual Models

For each word problem, explain if you solved it using multiplication or division.

Then write both a multiplication and division equation for each problem.

1. Phill has to pay for rental insurance 4 times a year. The annual premium (cost for the entire year) is $60. How much are his payments?

2. Neusa and two friends go out to dinner and decide to split the bill evenly. They owe $18. How much should they each contribute?

3. Christine bought 4 pounds of beef and paid a total of $20. How much did she pay per pound?

More Word Problem Practice

1. Saul wants to save $20 per month for the next 4 months. How much will he save in total?

2. Melissa bought 5 loaves of bread and paid a total of $10. How much did each loaf cost?

3. Avery paid for three movie tickets, for a total of $24. How much did they pay for each ticket?

Making the Trip

Jean Louis is planning a 300 mile trip. If he is hoping to make the drive in 5 days, how far will he drive each day?

Michelle wants to drive from New Orleans to Lafayette. The trip is 150 miles, and she wants to complete it in 3 days. How far does she have to drive each day?

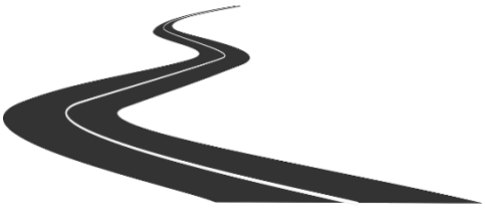

Marc wants to bike 75 miles in 3 days.
How far does he have to bike each day?

Gas Mileage

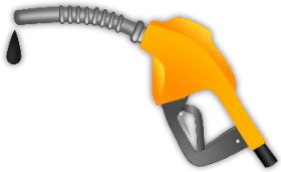

Marina drove 132 miles on 6 gallons of gas. How far can she drive on 1 gallon?

Jeanette drove 320 miles and used 10 gallons of gas. How far can she drive on 1 gallon?

Renee drove a total of 240 miles. They used 8 gallons of gas. How far can they drive on 1 gallon?

Savings Plans

Savings Goal:

Three Months:

Four Months:

Five Months:

Savings Goal:

Three Months:

Four Months:

Five Months:

Those Monthly Payments

In the following problems, is the monthly payment for the first payment given greater than (>), less than (<), or equal to (=) the monthly payment for the second amount?

Example:

$1,800 over 3 months > $2,000 over 4 months

1. $1,500 over 5 months $1,200 over 3 months

2. $1,000 over 4 months $600 over 3 months

3. $2,000 over 5 months $1,800 over 4 months

4. $500 over 3 months $700 over 4 months

Source: EMPower Plus book Everyday Number Sense: Mental Math and Visual Models

Cell Phone Plans

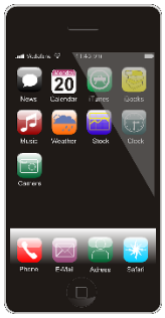

Each of the following charts below represents the cost of a different cell phone plan. Fill in the blanks and show how you found your answers.

Shira's Cells

Months	Total Cost
12 months	
10 months	$120
6 months	
2 months	$24
Monthly	

Alejandro's Data

Months	Total Cost
12 months	
10 months	$230
6 months	
2 months	$46
Monthly	

Ellen's Direct Line

Months	Total Cost
24 months	
12 months	
6 months	
3 months	$54
Monthly	

Daniel's Continuous Coverage

Months	Total Cost
24 months	
12 months	
10 months	$240
2 months	
Monthly	

Which cell plan is the cheapest?

Which is the most expensive?

Open Middle: Multiplication and Division within 100

Put any digits 1–9 (no zeros) in the boxes to make a true equation. See how many equations you can make.

$$\square \times \square = \square\square \div \square$$

Source: https://www.openmiddle.com/multiply-and-divide-within-a-hundred-1 by Robert Kaplinsky
Open Middle© problems are licensed under a Creative Commons Attribution-NonCommerical-ShareAlike 4.0 International License

Test Practice

1. George works 5 days a week, and his total weekly salary is $650 per week. How much does George earn per day?

(a) $65

(b) $105

(c) $130

(d) $200

(e) $210

2. Use the information in Problem 1 (above) to decide how much George's total monthly salary should be. (Assume that a month has four weeks.)

(a) Less than $2,000

(b) Between $2,000 and $2,800

(c) Between $2,800 and $3,500

(d) Between $3,500 and $4,000

(e) More than $4,000

Source: EMPower Plus book Everyday Number Sense: Mental Math and Visual Models

Exit Ticket/Homework

Write three true inequalities.

Include multiplication and division somewhere in your inequalities.

Name _____ Date _____

Division Concepts: Unit 2, Connecting Multiplication and Division

Objective	My Progress (Struggling, Learning, Mastery)
I can use multiplication to help me solve and check division problems.	
I can write fact families for factors and products.	
I can use the symbols < and > to show which amount is greater or less.	
I can write expressions equal to a target number. (Number of the Day)	
I can decide if a math sentence is true or false. (Two Truths and a Lie)	
I can keep working on a challenging problem even if I don't understand it right away.	

UNIT 3: How Many _____ in _____?

Financial Literacy:
Savings and Loans in the American Financial System

Interest

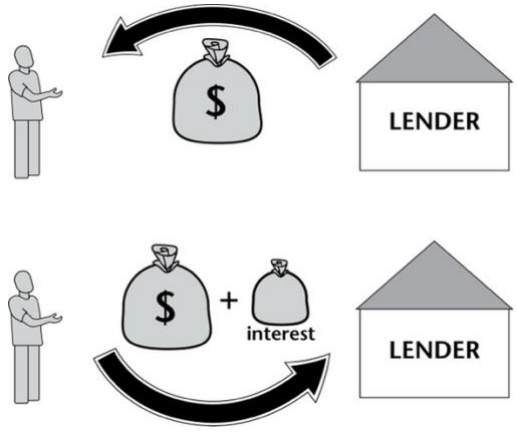

When you borrow money, you pay back the money you borrowed, plus extra. The extra money is called **interest**. This is how lenders make a profit from lending the money to you.

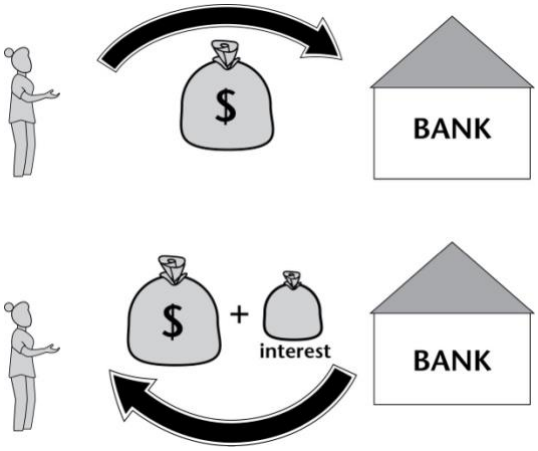

When you put your money in a savings account, the bank will usually pay YOU interest. In this case, they are using your money while it is in your account, and they pay you for allowing them to use it.

Interest plays an important role in the American banking and financial system.

What are some pros and cons of interest?

Credit

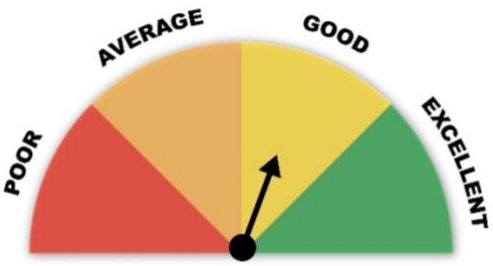

In America, there are companies that keep track of all the money you borrow and pay back. They give you a score, called a credit score, based on how well you pay back the money that you borrow.

What is your **credit score**?

If you have a good credit score, it will be easier and cheaper for you to borrow money in the future. Companies and banks will trust you to pay it back.

If you have a bad credit score, it will be harder and more expensive for you to borrow money in the future. Companies and banks will consider you a risk.

If you do not borrow any money (no credit cards, loan payments, etc.), you will have no credit score at all. This can make it difficult to get a loan if you need one, for example, if you want to buy a car or a house.

Credit scores play an important role in the American banking and financial system.

What are some pros and cons of credit?

Vocabulary List for This Unit

Word	Definition	Example

Word	Definition	Example

How Many Cups in a Quart?

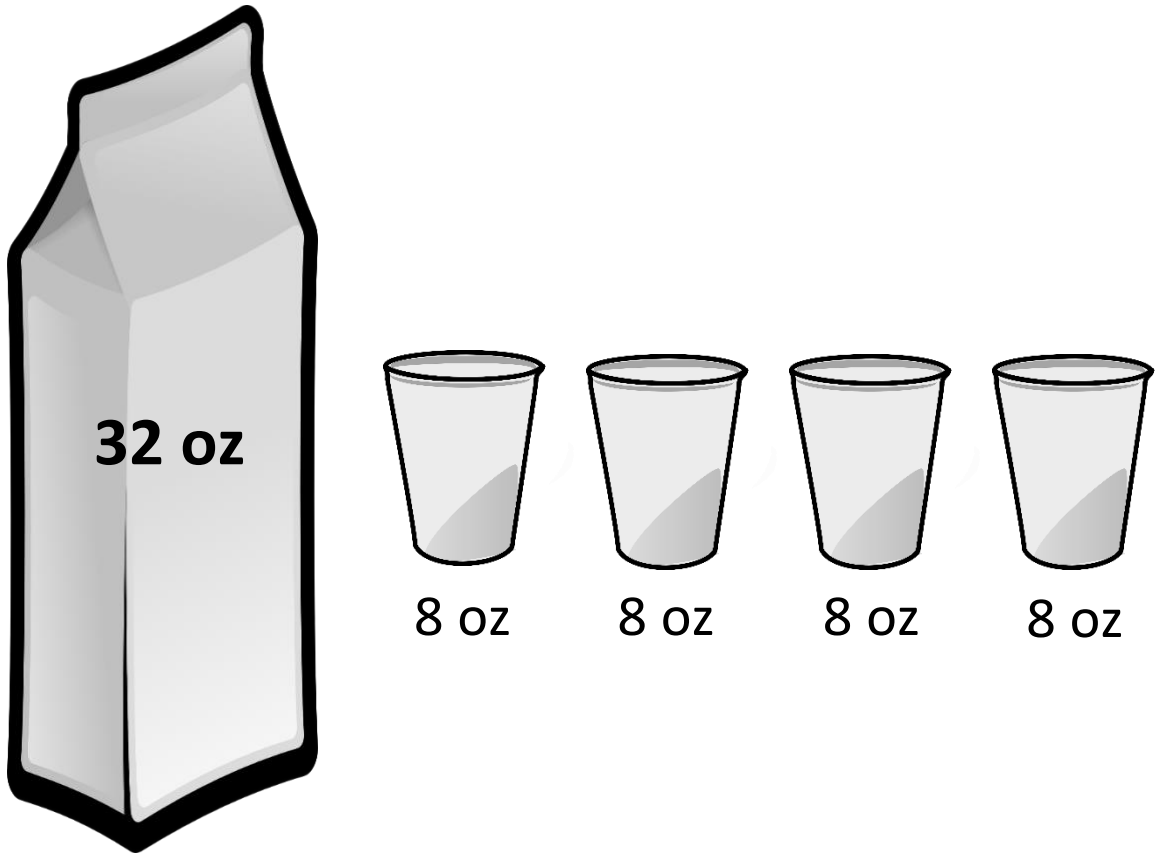

How many 8's in a 32?

$32 - 8 - 8 - 8 - 8 = 0$

We can scoop out (subtract) four 8's from 32.

$32 \div 8 = 4$

Another Way to Think about Division

How many ____ in ____?

Size of group Total

How many <u>8 oz.</u> cups in a <u>32 oz.</u> quart?

$$32 \div 8 = 4$$

Total Size of group How many groups

How Many Cups in a Quart?

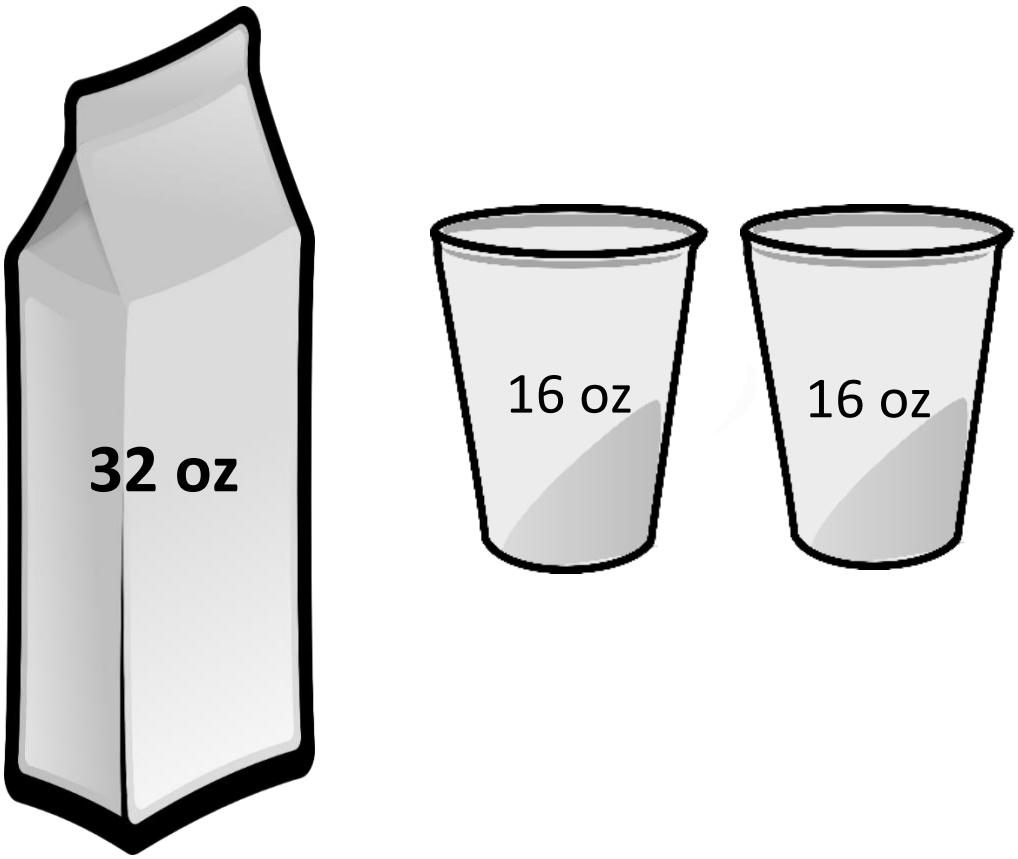

How many 16's in a 32?

Write the repeated subtraction.

Write the division problem.

How Many Cups in a Quart?

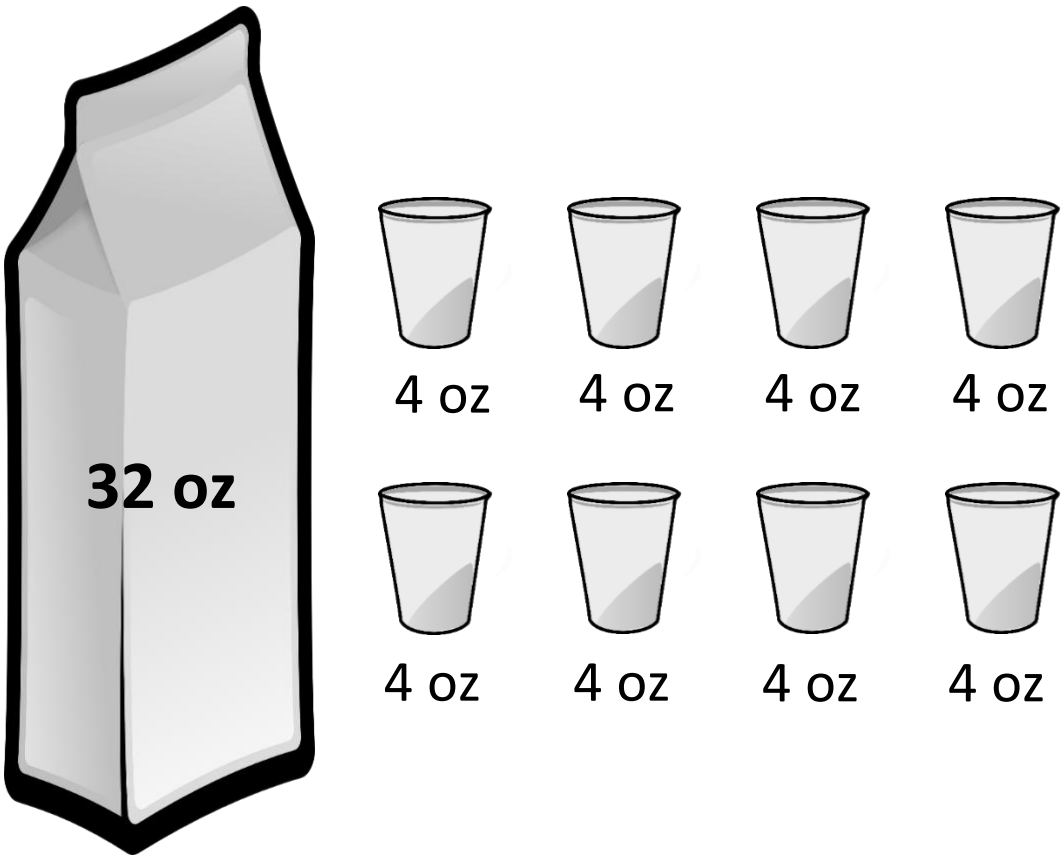

How many 4's in a 32?

Write the repeated subtraction.

Write the division problem.

Operations on a Number Line

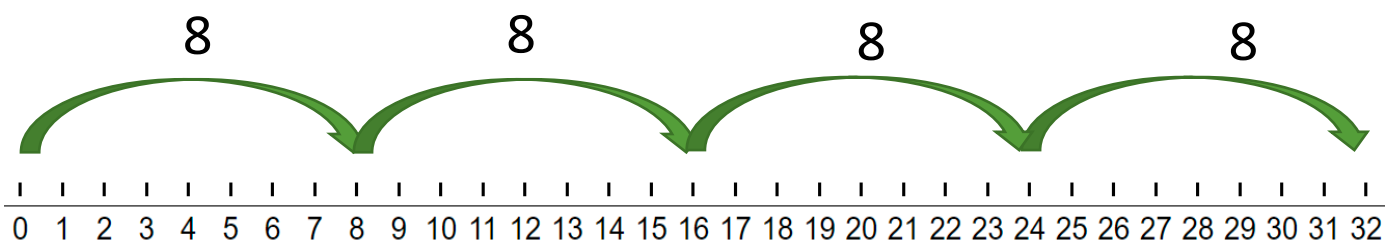

How many 8's in a 32?

Write a repeated subtraction equation.

Write a multiplication equation.

Write a division equation.

Use the number line to solve, then write the division equation.

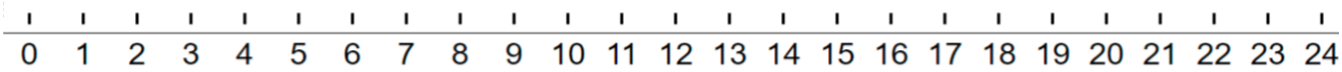

How many 8's in a 24?

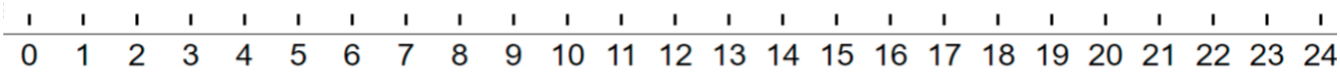

How many 6's in a 24?

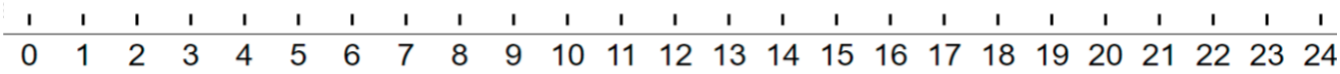

How many 12's in a 24?

How many 6's in an 18?

0 1 2 3 4 5 6 7 8 9 10 11 12 13 14 15 16 17 18

How many 9's in an 18?

0 1 2 3 4 5 6 7 8 9 10 11 12 13 14 15 16 17 18

How many 3's in an 18?

0 1 2 3 4 5 6 7 8 9 10 11 12 13 14 15 16 17 18

Review: Talking About Groups

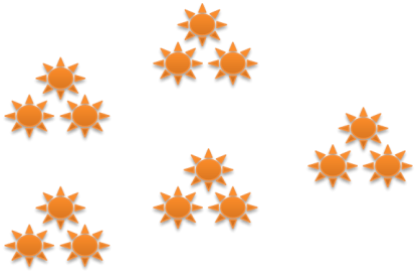

5 groups of 3

number of groups **size of the group**

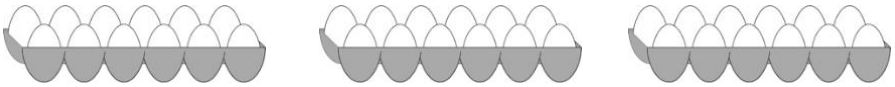

_____ groups of _____

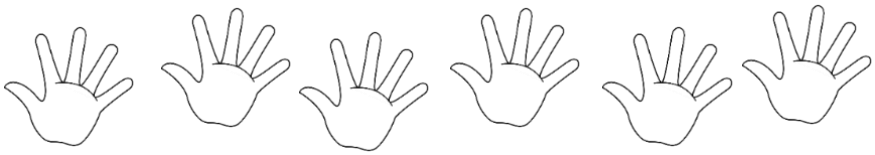

_____ groups of _____

Draw "3 groups of 2"	Draw "2 groups of 4"

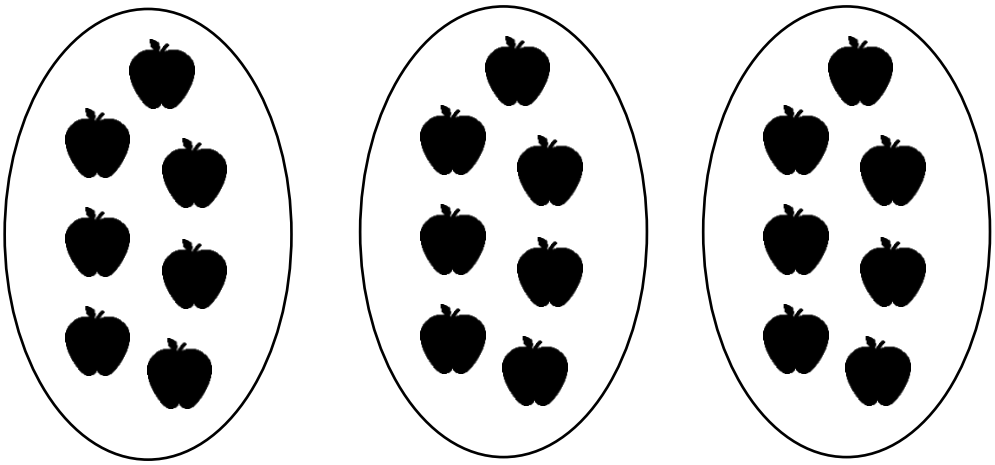

Which phrase describes this situation:

A) 3 groups of 7
B) 7 groups of 3

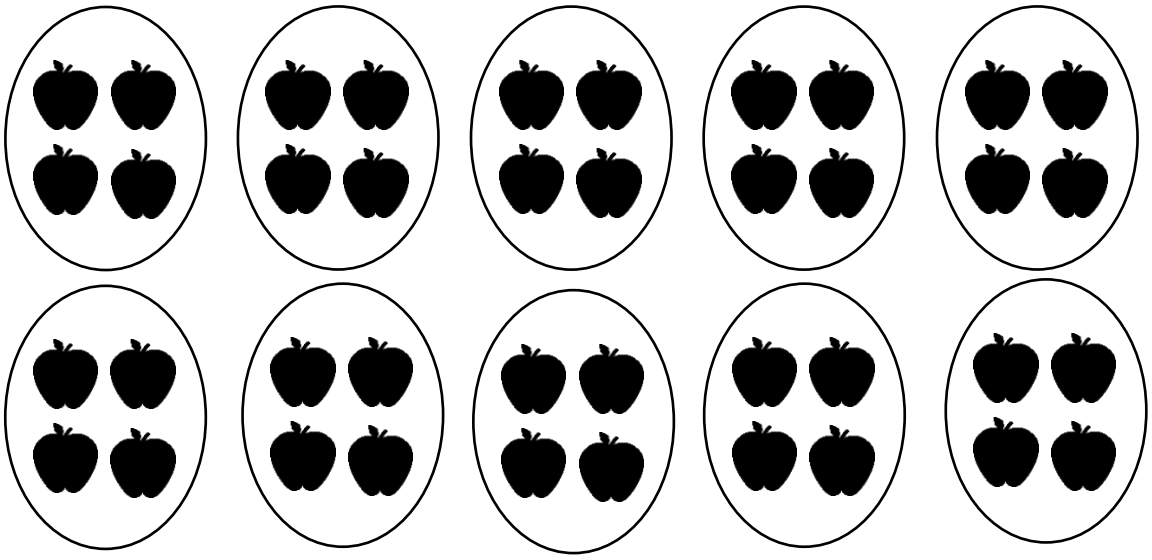

Which phrase describes this situation:

A) 4 groups of 10
B) 10 groups of 4

Which Type of Division?

How are these two problems the same?

How are they different?

A) The class has 24 students. They need to get into 8 teams. How many students are on each team?	**B)** The class has 24 students. They need to get into teams of 8. How many teams can they make?

Draw a picture of each situation.

A)	**B)**

A) The class has 24 students. They need to get into <u>8 teams</u>. How many students are on each team?

B) The class has 24 students. They need to get into <u>teams of 8</u>. How many teams can they make?

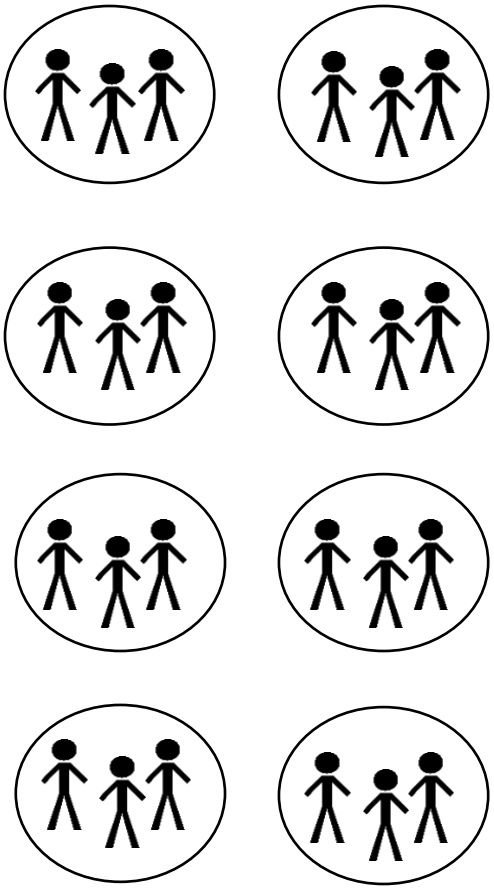

In Example A, 8 is the number of teams. The 24 students are shared equally among the 8 teams. (equal sharing)

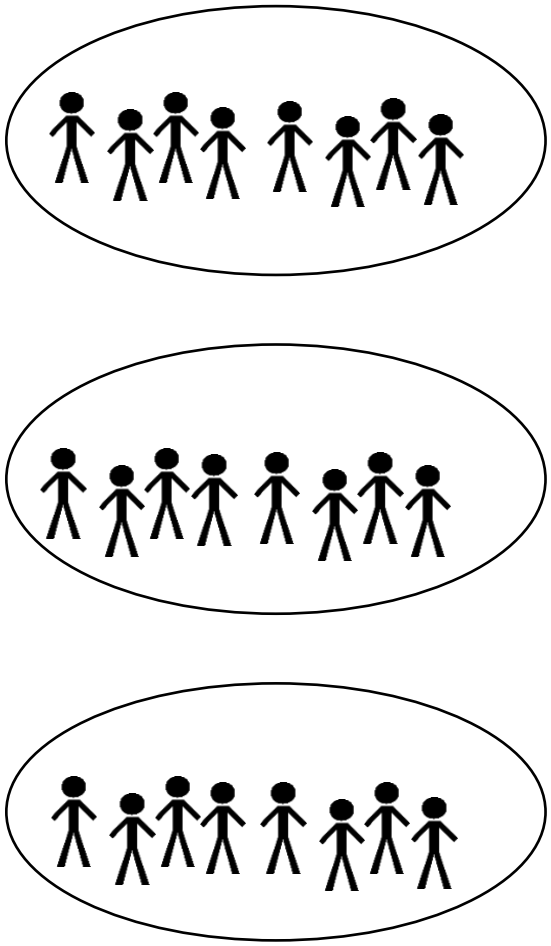

In Example B, 8 is the size of a team. We need to know how many teams of 8 students we can get out of 24. (How many ___ in ___?)

Word Problem Practice

Draw a picture and write an equation to help you solve each word problem.

1) The class needs to get into groups of 4. There are 20 students in the class. How many groups will there be?

2) Melissa needs to buy 36 notebooks to give to her students. The notebooks come in packs of 6. How many packs does she need to buy?

3) The medicine must be taken for 21 days. How many weeks is that?

How Many _____ in _____?

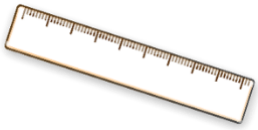

1. **a)** Write an equation:
How many 12" rulers fit in a 36" yardstick?

b) Draw a picture or number line to show the situation.

c) Solution:

2.

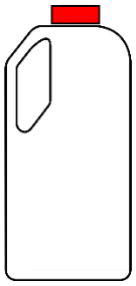

a) Write an equation: How many 15-minute periods are in a 60-minute game?

b) Draw a picture or number line to show the situation.

c) Solution:

3. **a)** Write an equation: How many 16-oz. glasses of milk are in a 128-oz. (gallon) jug?

b) Draw a picture or number line to show the situation.

c) Solution:

Source: EMPower Plus book Everyday Number Sense: Mental Math and Visual Models

Rental Vehicles

Adelaide Adult Education wants to rent vehicles to take 50 students to a job fair in the city. For each type of vehicle, how many would the school need to rent? Show how you know.

a) Rental car, midsize 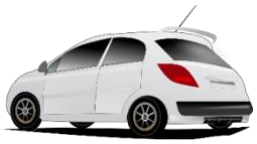 Can fit 5 people each	How many would they need to take everyone?
b) Rental van, extra large 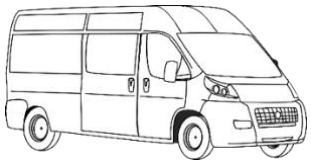 Can fit 10 people each	How many would they need to take everyone?

c) Rental bus 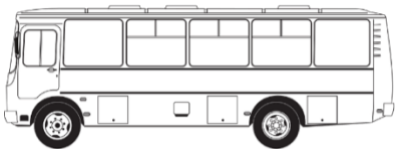 Can fit 20 people each	How many would they need to take everyone?
d) Rental minivan 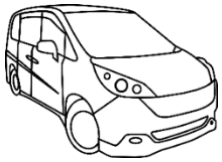 Can fit 6 people each	How many would they need to take everyone?
e) Rental bus, small 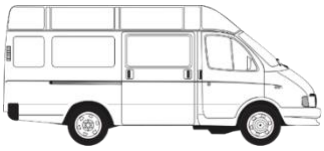 Can fit 15 people each	How many would they need to take everyone?

Look back at your answers. Are there cases where some of the vehicles are not full? Why does that happen?

The Commutative Property and the Four Operations

Decide whether each statement below is true or false. Then explain your reasoning.

1. You can add up when you have a subtraction problem.

2. It does not matter in what order you add numbers together.

3. One way to multiply two numbers is to do repeated addition.

4. It does not matter in what order you subtract two numbers.

5. It does not matter in what order you multiply two numbers.

6. Division can be solved with repeated subtraction.

7. It does not matter in what order you divide two numbers.

8. Division is the inverse of subtraction.

Source: EMPower Plus book Everyday Number Sense: Mental Math and Visual Models

Factors

Thinking about all the factors of a number can help you do multiplication and division.

Remember the factors of any whole number are the whole numbers that can be divided into the number evenly.

Some numbers have many factors. Others have only two.

- 12 has six factors: 1, 2, 3, 4, 6, and 12.
- 13 has only two factors: 1 and 13.

1. List all the factors of the following numbers:

a. 20

b. 23

c. 24

d. 25

Fill in the blanks, using the numbers 20, 23, 24, and 25, to make each sentence a true statement. (Some numbers will be used more than once.)

e. Five is a factor of _____ and _____.

f. Twelve is a factor of _____.

g. Ten is a factor of _____.

h. The number with only two factors is _____.

i. The number with the most factors is _____.

Source: EMPower Plus book Everyday Number Sense: Mental Math and Visual Models

Open Middle: Number with the Most Factors

Find a number less than 100 with as many factors as possible.

Remember, a factor of a number can divide the number with no remainder.

About How Many Times as Large?

Answer each of the following problems and show how you found an approximate (close) answer.

1. Luzita is seven years old. Her grandmother, Abuela Lupe, is 72. About how many times older is Abuela Lupe than Luzita?

2. Sergio weighs 140 pounds. His daughter, Marissa, weighs 68 pounds. About how many times heavier than Marissa is Sergio?

3. Marcel weighs 197 pounds. His kitten weighs only 2 pounds. About how many times heavier than his kitten is Marcel?

Source: EMPower Plus book Everyday Number Sense: Mental Math and Visual Models

Serving Size

When you buy a food product, the box or label will tell you the weight of the food, usually in grams (g).

The nutritional information will tell you the serving size (how much they expect you to eat at one time).

For food products below, determine about how many servings you get in the box. (You can round both the weight of the food and the serving size to friendly numbers. Then think about how many servings you could get out of the box.)

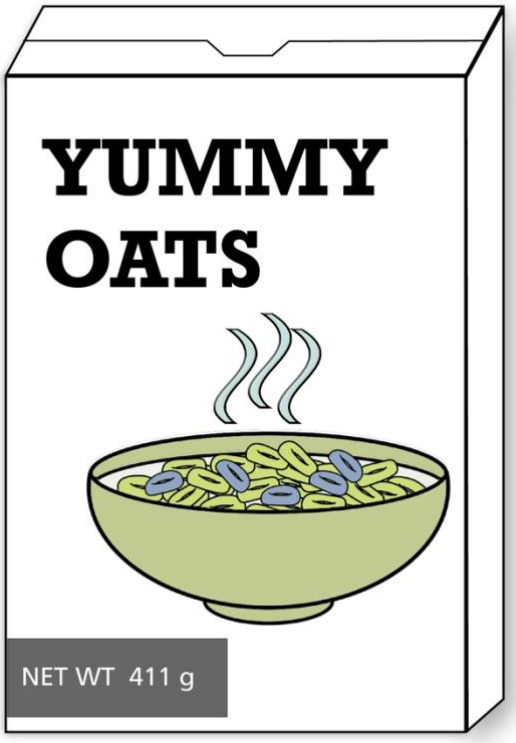

Serving Size: 56 g

About how many servings are in the box?

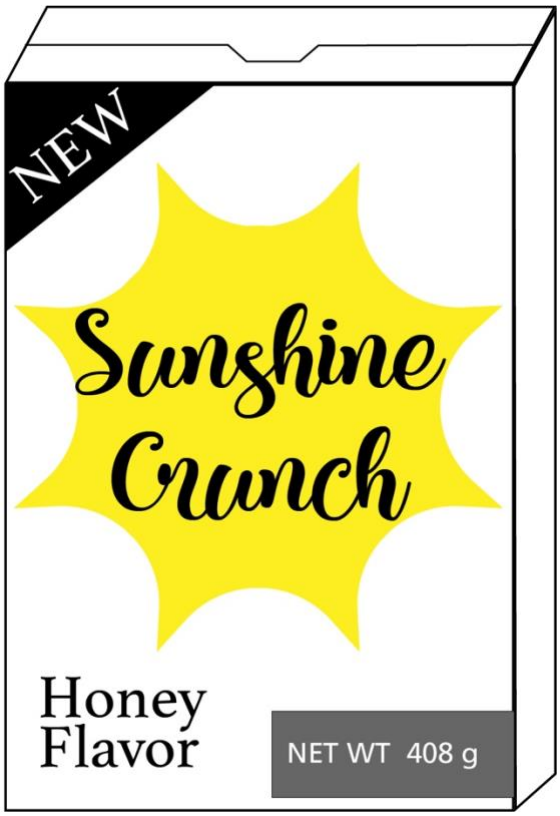

Serving Size: 31 g

About how many servings are in the box?

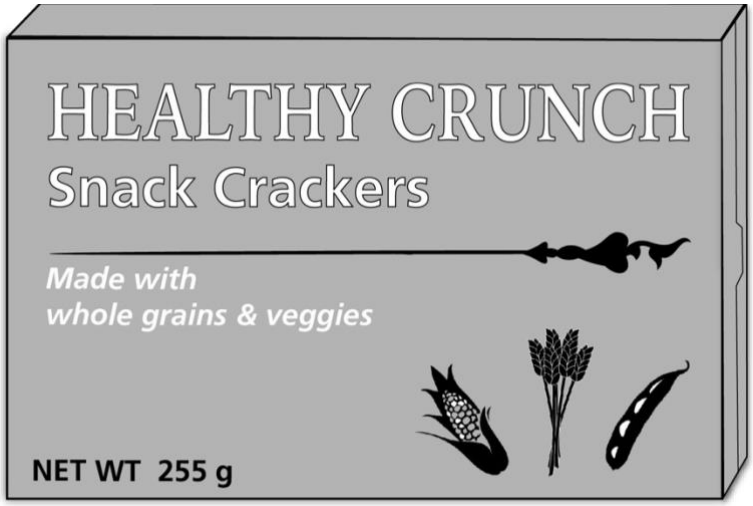

Serving Size: 28 g

About how many servings are in the box?

Test Practice

You can buy envelopes from the Acme Envelope Company individually or in packages. Here is the Acme price list:

Plain White Business Envelopes (4" x 9")

Single 5¢ each, 10-pack box 39¢
100-pack box $2.59, 1000-pack box $19.99

Specialty Invitation Envelopes (4" x 7")

Available in 6 pastel colors

Single 7¢ each, 10-pack box 69¢
100-pack box $5.99, 1000-pack box $38.99

Use the information above to answer the questions 1–3.

1. The office manager estimates that the staff uses 480 envelopes a year. Which expression could you use to find the number of envelopes used in a month?

a) 480×12

b) $\frac{480}{12}$

c) $12 \div 480$

d) $\frac{12}{480}$

e) 12×480

2. The purchasing officer of a small corporation decides to order 20,000 white envelopes for the coming year. She wants to order them in 1,000-pack boxes. How many boxes should she order?

a) 10

b) 20

c) 1,000

d) 2,000

e) 20,000

3. Tasha wants to buy 1,500 specialty envelopes for invitations for various community center functions in equal amounts of three pastel colors: yellow, green, and blue. How many 10-pack boxes should she buy of each color?

a) 15

b) 25

c) 50

d) 150

e) 500

Source: EMPower Plus book Everyday Number Sense: Mental Math and Visual Models

Exit Ticket/Homework:

Choose one to solve.

Choice 1:

How many 8-hour days in a 32-hour work week?

Show how you know, and write a division equation.

Choice 2:

How many dozens of eggs (12) in a gross of eggs (144)?

Show how you know, and write a division equation.

Name _____ Date _____

Division Concepts: Unit 3, How Many _____ in _____?

Objective	My Progress (Struggling, Learning, Mastery)
I can solve division problems using repeated subtraction (how many ___ in ___?)	
I can show division on a number line.	
I can find factors of a number.	
I can estimate the answer to a division problem.	
I can write expressions equal to a target number. (Number of the Day)	
I can decide if a math sentence is true or false. (Two Truths and a Lie)	
I can keep working on a challenging problem even if I don't understand it right away.	

UNIT 4: Application Project

Financial Literacy: Self-Reflection

	This is an area I want to improve.	This is fine the way it is.	This is a strength for me.
Income			
Spending			
Budgeting			
Borrowing Money			
Saving			
Avoiding Scams			

A short-term financial goal (6 months or less):

A medium-term financial goal (1–3 years):

Something I would like to learn more about:

Vocabulary List for This Unit

Word	Definition	Example

Word	Definition	Example

Weeks and Days

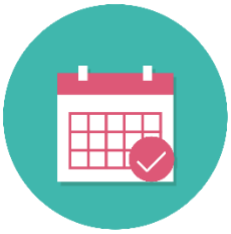

1. February has 28 days. How many weeks is that?
Show how you solved it.

2. March has 31 days. How many weeks is that?
Show how you solved it.

How is problem 2 different from problem 1? How do we make sense of problems like problem 2?

Activity: Measurement Stations

Station 1: Feet and Inches

Measure your height in inches.

Record your height in inches here:_____

Convert your height into feet and inches. Show all your work below.

Measure your arm span in inches.

Record your arm span in inches here: _____

Convert your arm span into feet and inches. Show all your work below.

Station 2: Hours and Minutes

Choose 3 movies.

Title:_____

Running time in minutes:_____

Convert the running time into hours and minutes. Show all your work below.

Title:_____

Running time in minutes: _____

Convert the running time into hours and minutes. Show all your work below.

Title:_____

Running time in minutes: _____

Convert the running time into hours and minutes. Show all your work below.

Station 3: Pounds and Ounces

Most baby weights at birth are given in pounds (lbs) and ounces (oz). Choose 3 babies.

Name:_____ Weight in ounces:_____

Convert the weight into pounds and ounces. Show all your work below.

Name:_____ Weight in ounces:_____

Convert the weight into pounds and ounces. Show all your work below.

Name:_____ Weight in ounces:_____

Convert the weight into pounds and ounces. Show all your work below.

Station 4: Quarts and Cups

For each recipe, explain how many quarts of chicken broth you would buy and how you made your decision.

Recipe:_____

Cups of chicken broth:_____

I would buy _____ quarts because…

Recipe:_____

Cups of chicken broth:_____

I would buy _____ quarts because…

Activity: Measurement Stations (Remote Version)

Station 1: Feet and Inches

Record Marta's height in inches here: _____

Convert her height into feet and inches. Show all your work below.

Record Marta's arm span in inches here: _____

Convert her arm span into feet and inches. Show all your work below.

Station 2: Hours and Minutes

Title:_____

Running time in minutes:_____

Convert the running time into hours and minutes. Show all your work below.

Title:_____

Running time in minutes:_____

Convert the running time into hours and minutes. Show all your work below.

Station 3: Pounds and Ounces

Most baby weights at birth are given in pounds (lbs) and ounces (oz).

Name:_____ Weight in ounces:_____

Convert the weight into pounds and ounces. Show all your work below.

Name:_____ Weight in ounces:_____

Convert the weight into pounds and ounces. Show all your work below.

Station 4: Quarts and Cups

For this recipe, explain how many quarts of chicken broth you would buy and how you made your decision.

Cups of chicken broth: _____

I would buy _____ quarts because…

Medicine Math

1. Ahmik tests his blood sugar three times a day using one strip each time. If he has 50 strips, how many days will they last?

2. Tracy takes two pills every four hours for three days. Then she takes two pills every six hours until they are used up. The pills come in bottles of 100. Will her pills last one month? Explain.

Source: EMPower Plus book Everyday Number Sense: Mental Math and Visual Models

Interpreting Remainders

Each situation has a matching answer. Label the situations with the letter from the answer column that is the best fit. One is done for you.

Situation	Answers
1. _h_ Six cups of milk for four children	**a.** 5.5
2. ____ Four office cubicles shared by eight people	**b.** four and one left over
3. ____ 30 paragraphs read aloud by three people	**c.** 45
4. ____ 20 miles per gallon on a trip of 1,100 miles	**d.** one-half
5. ____ 10 pages of space in a newsletter shared by four people	**e.** 16 and 4 left over
6. ____ 30 pounds of plaster for 12 students	**f.** 55
7. ____ 100 cans of dog food, six to a pack	**g.** 3 and one half
8. ____ Two pallets of stone (160 count each) for three walkways	**h.** 1 plus two fourths or 1½
9. ____ 90˚ angle divided into two parts	**i.** 2½
10. ____ 13 bricks in three rows	**j.** 10
11. ____ 11 hours of work in two equal shifts	**k.** 106 r2
12. ____ Seven balls of yarn for two baby sweaters	**l.** 2.5

Source: EMPower Plus book Everyday Number Sense: Mental Math and Visual Models

Meaningful Remainders

Read and solve the problems. Think about what the remainder means in each situation. Note the remaining amount if anything is left over.

1. Jody has $100 to spend on presents for her daughter's birthday. How many gift cards costing $15 each can she purchase?

2. A ferry can hold 30 cars. How many trips will it make to carry 175 cars across the river?

3. A rope is 75 feet long. How many nine-foot jump ropes can be made?

Source: EMPower Plus book Everyday Number Sense: Mental Math and Visual Models

Talking about Common Measurements

Length/Height

Unit	Plural	Abbreviation	Symbol
foot	feet	ft	’
inch	inches	in	”

Roberta is 5’ 2”.

Roberta is five feet, two [inches].

Weight

Unit	Plural	Abbreviation
pound	pounds	lb
ounce	ounces	oz

The baby weighs 8 lb. 6 oz.

The baby weighs eight pounds, six ounces.

Duration (length of time)

Unit	Plural	Abbreviation	Symbol
hour	hours	h	h:min
minute	minutes	min or m	h:min

The movie is 2:12.

The movie is 2h 12min.

The movie is two hours and twelve minutes.

<u>Practice:</u>
Take turns reading each sentence out loud to a partner. Read the symbols and abbreviations as regular words.

1. My husband is 6’ 3”.

2. I am 5’ 2”.

3. The baby weighs 9 lb. 2 oz.

4. When I was born, I weighed 7 lb. 8 oz.

5. The movie’s running time is 3:08.

6. The movie is 1h 46min long.

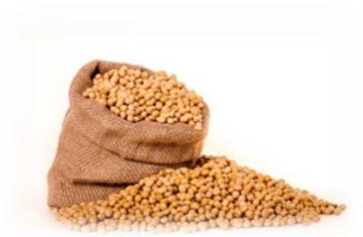

Extension: How Many Beans?

Use the number chart or some beans or counters to help you find the number of beans.

1. There are between 0 and 20 beans.

If you put the beans in groups of 2, you will have 1 left over.
If you put the beans in groups of 3, you will have none left over.
If you put the beans in groups of 4, you will have 3 left over.
If you put the beans in groups of 5, you will have none left over.

How many beans are there?

1	2	3	4	5	6	7	8	9	10
11	12	13	14	15	16	17	18	19	20

2. There are between 0 and 20 beans.

If you put the beans in groups of 2, you will have none left over.
If you put the beans in groups of 3, you will have 2 left over.
If you put the beans in groups of 4, you will have none left over.
If you put the beans in groups of 5, you will have 3 left over.

How many beans are there?

1	2	3	4	5	6	7	8	9	10
11	12	13	14	15	16	17	18	19	20

Name _____ Date _____

Division Concepts: Unit 4, Application Project

Objective	My Progress (Struggling, Learning, Mastery)
I can make sense of remainders in context.	
I can use division to convert common measurement units.	
I can write expressions equal to a target number. (Number of the Day)	
I can decide if a math sentence is true or false. (Two Truths and a Lie)	
I can keep working on a challenging problem even if I don't understand it right away.	

Multiplication Table (grid)

x	1	2	3	4	5	6	7	8	9	10
1	1	2	3	4	5	6	7	8	9	10
2	2	4	6	8	10	12	14	16	18	20
3	3	6	9	12	15	18	21	24	27	30
4	4	8	12	16	20	24	28	32	36	40
5	5	10	15	20	25	30	35	40	45	50
6	6	12	18	24	30	36	42	48	54	60
7	7	14	21	28	35	42	49	56	63	70
8	8	16	24	32	40	48	56	64	72	80
9	9	18	27	36	45	54	63	72	81	90
10	10	20	30	40	50	60	70	80	90	100

Multiplication Times Table Chart

1 × 0 = 0	2 × 0 = 0	3 × 0 = 0	4 × 0 = 0	5 × 0 = 0	6 × 0 = 0
1 × 1 = 1	2 × 1 = 2	3 × 1 = 3	4 × 1 = 4	5 × 1 = 5	6 × 1 = 6
1 × 2 = 2	2 × 2 = 4	3 × 2 = 6	4 × 2 = 8	5 × 2 = 10	6 × 2 = 12
1 × 3 = 3	2 × 3 = 6	3 × 3 = 9	4 × 3 = 12	5 × 3 = 15	6 × 3 = 18
1 × 4 = 4	2 × 4 = 8	3 × 4 = 12	4 × 4 = 16	5 × 4 = 20	6 × 4 = 24
1 × 5 = 5	2 × 5 = 10	3 × 5 = 15	4 × 5 = 20	5 × 5 = 25	6 × 5 = 30
1 × 6 = 6	2 × 6 = 12	3 × 6 = 18	4 × 6 = 24	5 × 6 = 30	6 × 6 = 36
1 × 7 = 7	2 × 7 = 14	3 × 7 = 21	4 × 7 = 28	5 × 7 = 35	6 × 7 = 42
1 × 8 = 8	2 × 8 = 16	3 × 8 = 24	4 × 8 = 32	5 × 8 = 40	6 × 8 = 48
1 × 9 = 9	2 × 9 = 18	3 × 9 = 27	4 × 9 = 36	5 × 9 = 45	6 × 9 = 54
1 × 10 = 10	2 × 10 = 20	3 × 10 = 30	4 × 10 = 40	5 × 10 = 50	6 × 10 = 60
1 × 11 = 11	2 × 11 = 22	3 × 11 = 33	4 × 11 = 44	5 × 11 = 55	6 × 11 = 66
1 × 12 = 12	2 × 12 = 24	3 × 12 = 36	4 × 12 = 48	5 × 12 = 60	6 × 12 = 72
7 × 0 = 0	8 × 0 = 0	9 × 0 = 0	10 × 0 = 0	11 × 0 = 0	12 × 0 = 0
7 × 1 = 7	8 × 1 = 8	9 × 1 = 9	10 × 1 = 10	11 × 1 = 11	12 × 1 = 12
7 × 2 = 14	8 × 2 = 16	9 × 2 = 18	10 × 2 = 20	11 × 2 = 22	12 × 2 = 24
7 × 3 = 21	8 × 3 = 24	9 × 3 = 27	10 × 3 = 30	11 × 3 = 33	12 × 3 = 36
7 × 4 = 28	8 × 4 = 32	9 × 4 = 36	10 × 4 = 40	11 × 4 = 44	12 × 4 = 48
7 × 5 = 35	8 × 5 = 40	9 × 5 = 45	10 × 5 = 50	11 × 5 = 55	12 × 5 = 60
7 × 6 = 42	8 × 6 = 48	9 × 6 = 54	10 × 6 = 60	11 × 6 = 66	12 × 6 = 72
7 × 7 = 49	8 × 7 = 56	9 × 7 = 63	10 × 7 = 70	11 × 7 = 77	12 × 7 = 84
7 × 8 = 56	8 × 8 = 64	9 × 8 = 72	10 × 8 = 80	11 × 8 = 88	12 × 8 = 96
7 × 9 = 63	8 × 9 = 72	9 × 9 = 81	10 × 9 = 90	11 × 9 = 99	12 × 9 = 108
7 × 10 = 70	8 × 10 = 80	9 × 10 = 90	10 × 10 = 100	11 × 10 = 110	12 × 10 = 120
7 × 11 = 77	8 × 11 = 88	9 × 11 = 99	10 × 11 = 110	11 × 11 = 121	12 × 11 = 132
7 × 12 = 84	8 × 12 = 84	9 × 12 = 108	10 × 12 = 120	11 × 12 = 132	12 × 12 = 144