BeCALM Geometry

Beginning Curriculum for Adults Learning Math Remote-Ready Packet for GLE 2–4

STUDENT PACKET

Created with funding from the Adult and Community Learning Services division of the Massachusetts Department of Elementary and Secondary Education by the SABES Mathematics and Adult Numeracy Curriculum & Instruction PD Center, which is managed by TERC, Inc.

Acknowledgement

The activities on pages 9, 13, 15, and 20-22 are from *Investigations Grade 2: Shapes, Blocks and Symmetry* © 2012 by Savvas Learning Company LLC, or its affiliates.
Used by permission. All Rights Reserved.

Geometry is the part of math where we study shapes, sizes, and positions.

Shapes

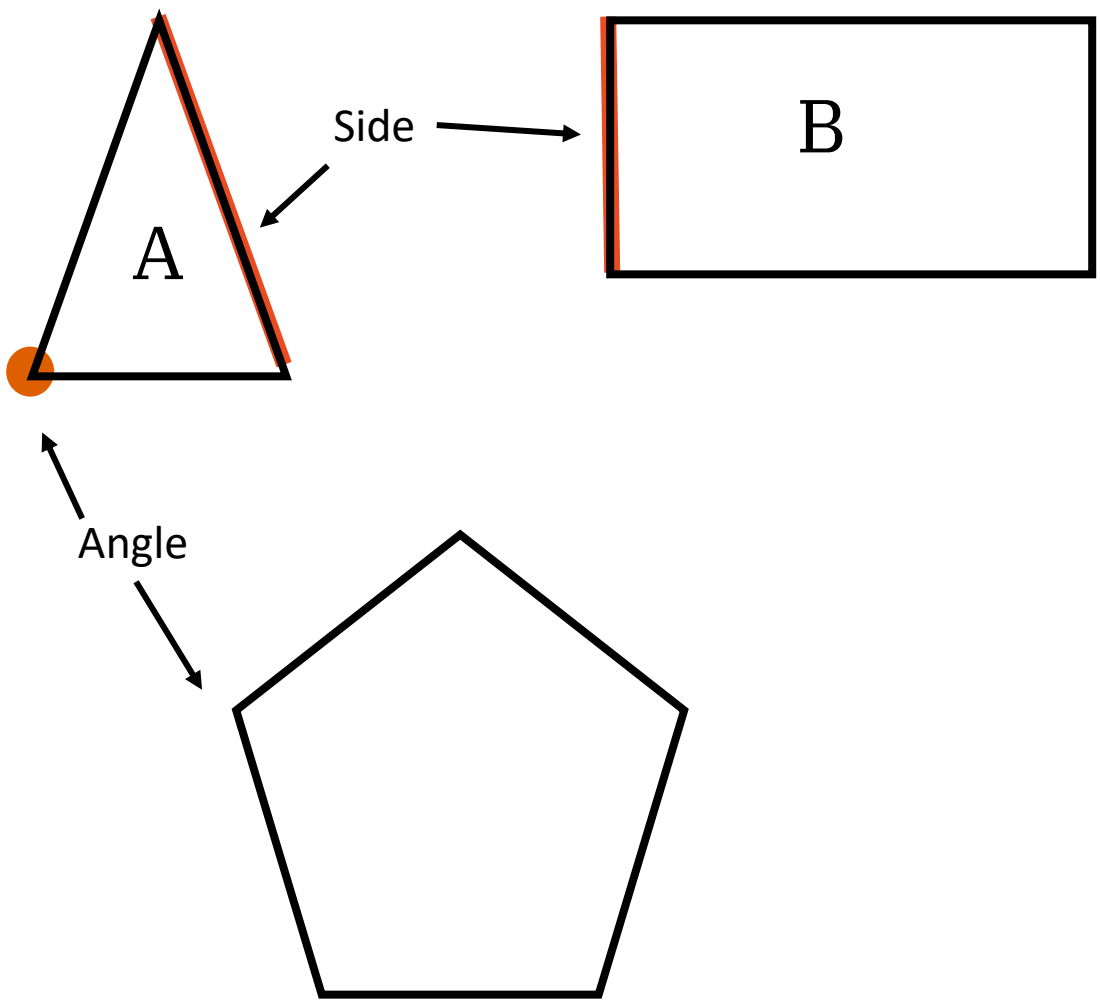

UNIT 1: Putting Together and Taking Apart Shapes

Which One Doesn't Belong?

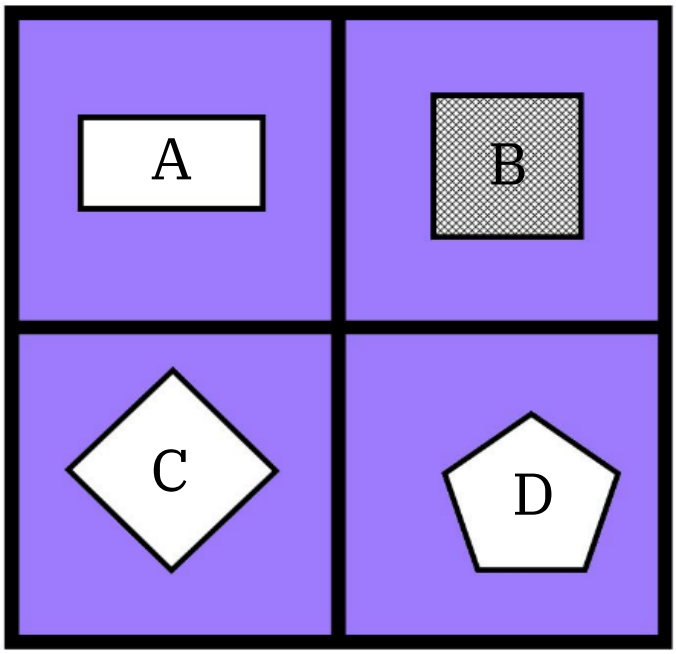

Choose one shape in this picture that you don't think belongs with the others. Explain why.

Can you pick another shape and give a different reason?

(Source: wodb.ca)

Shape Puzzles

Build the outlined shape using the shapes in your Shape Set. You can turn and flip over the shapes if you need to.

Here is an example:

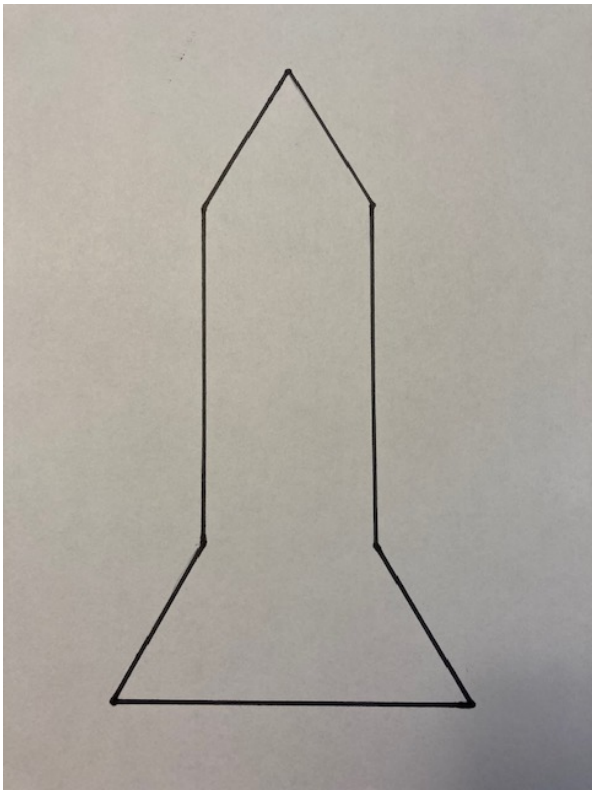

Shape Puzzle

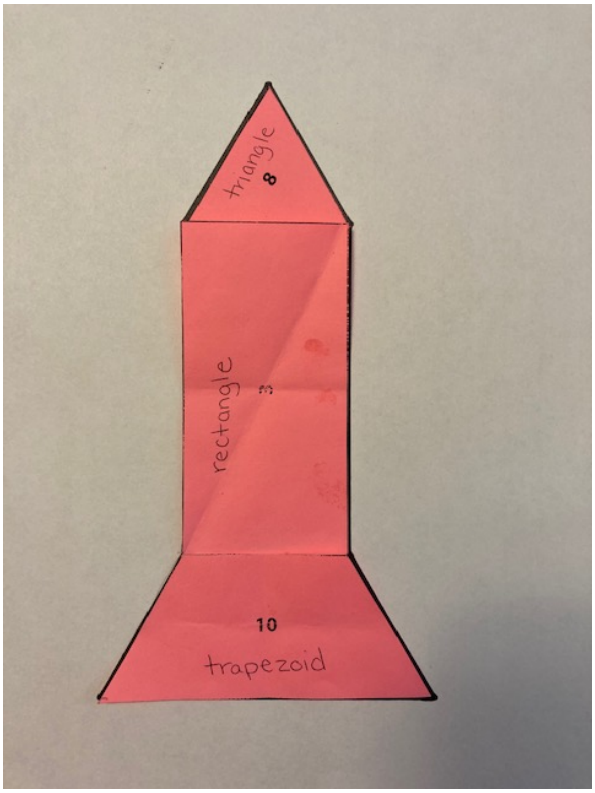

Possible Solution

Shape Puzzles

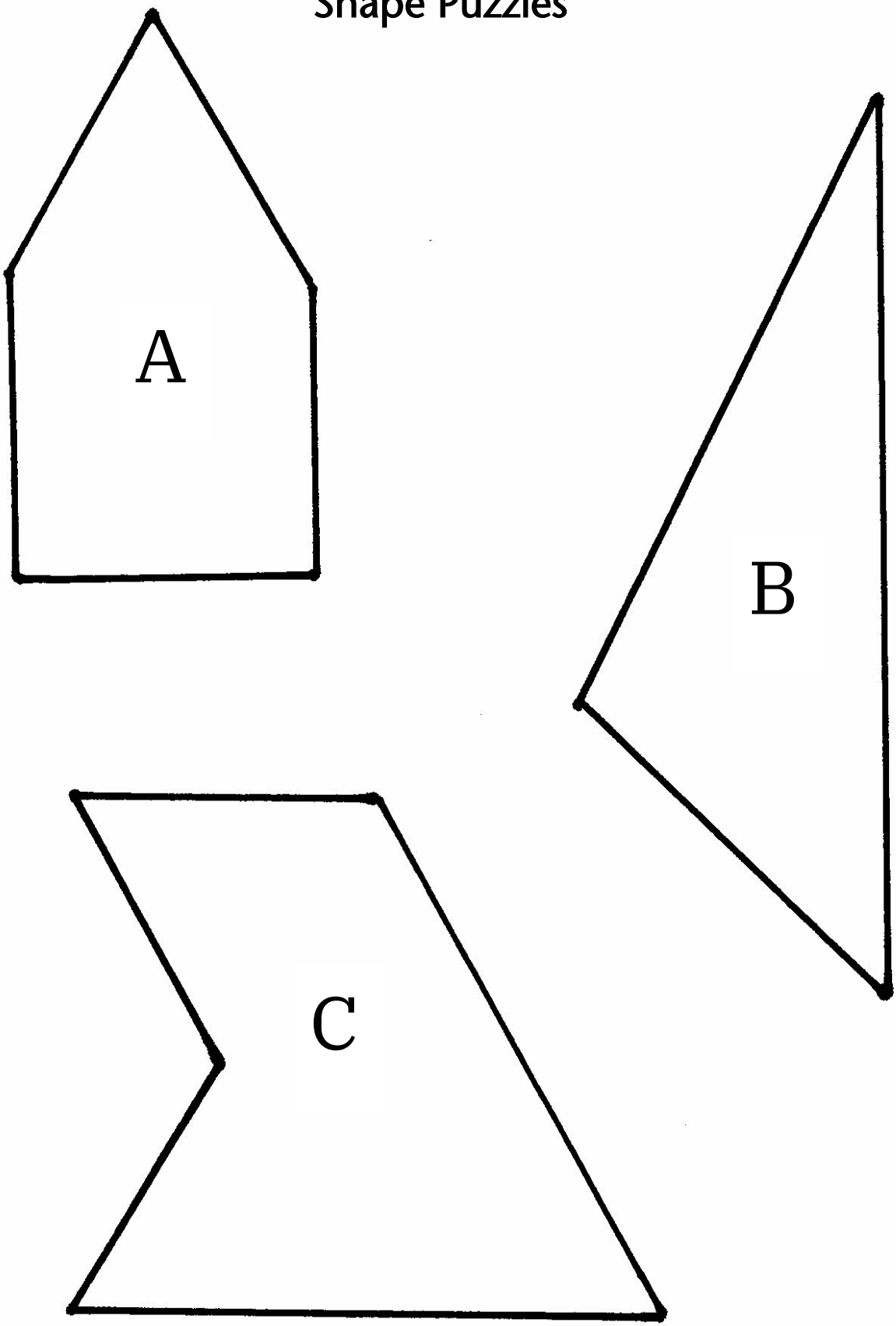

Shape Puzzles

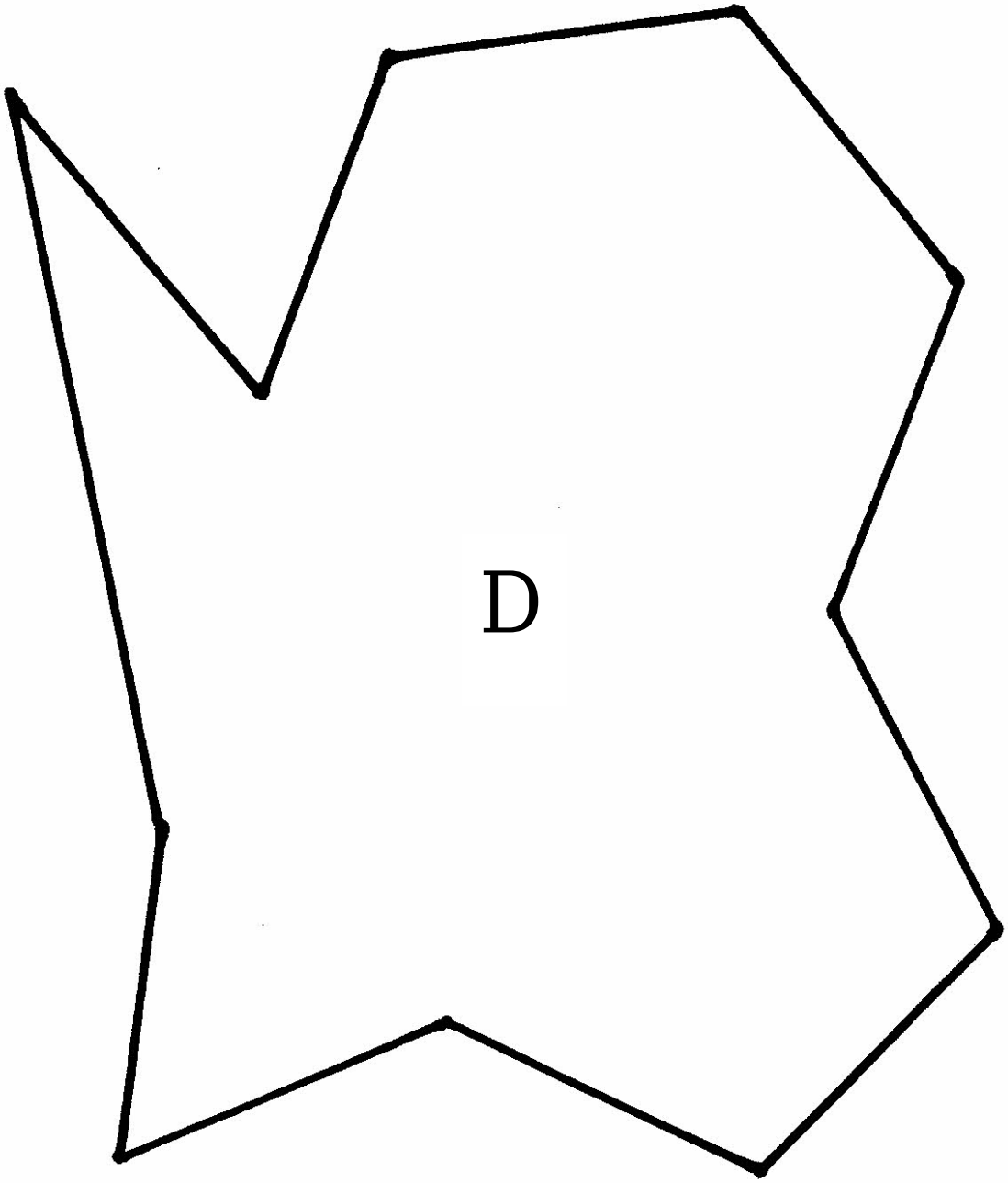

Shape Puzzles

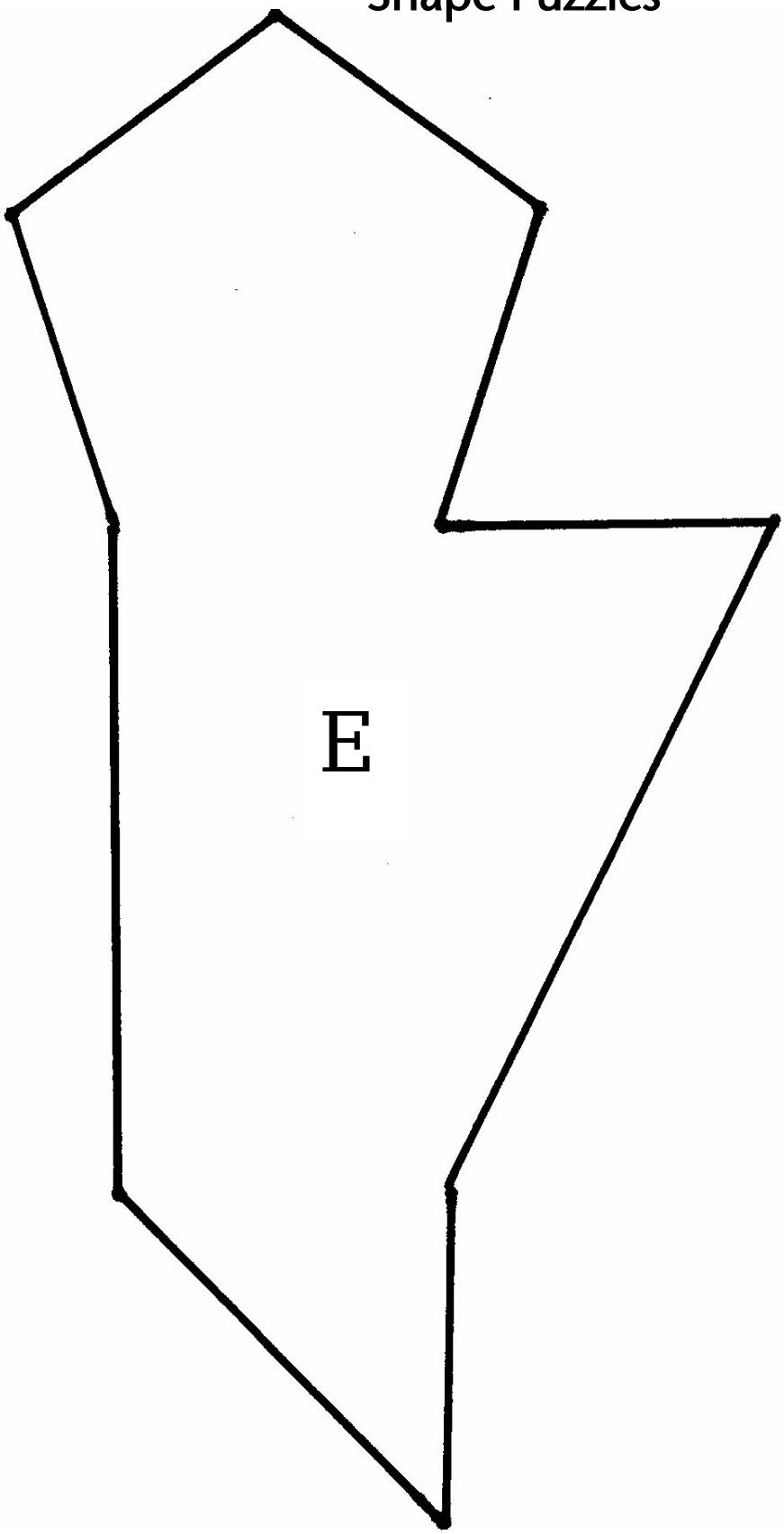

Shape Puzzles

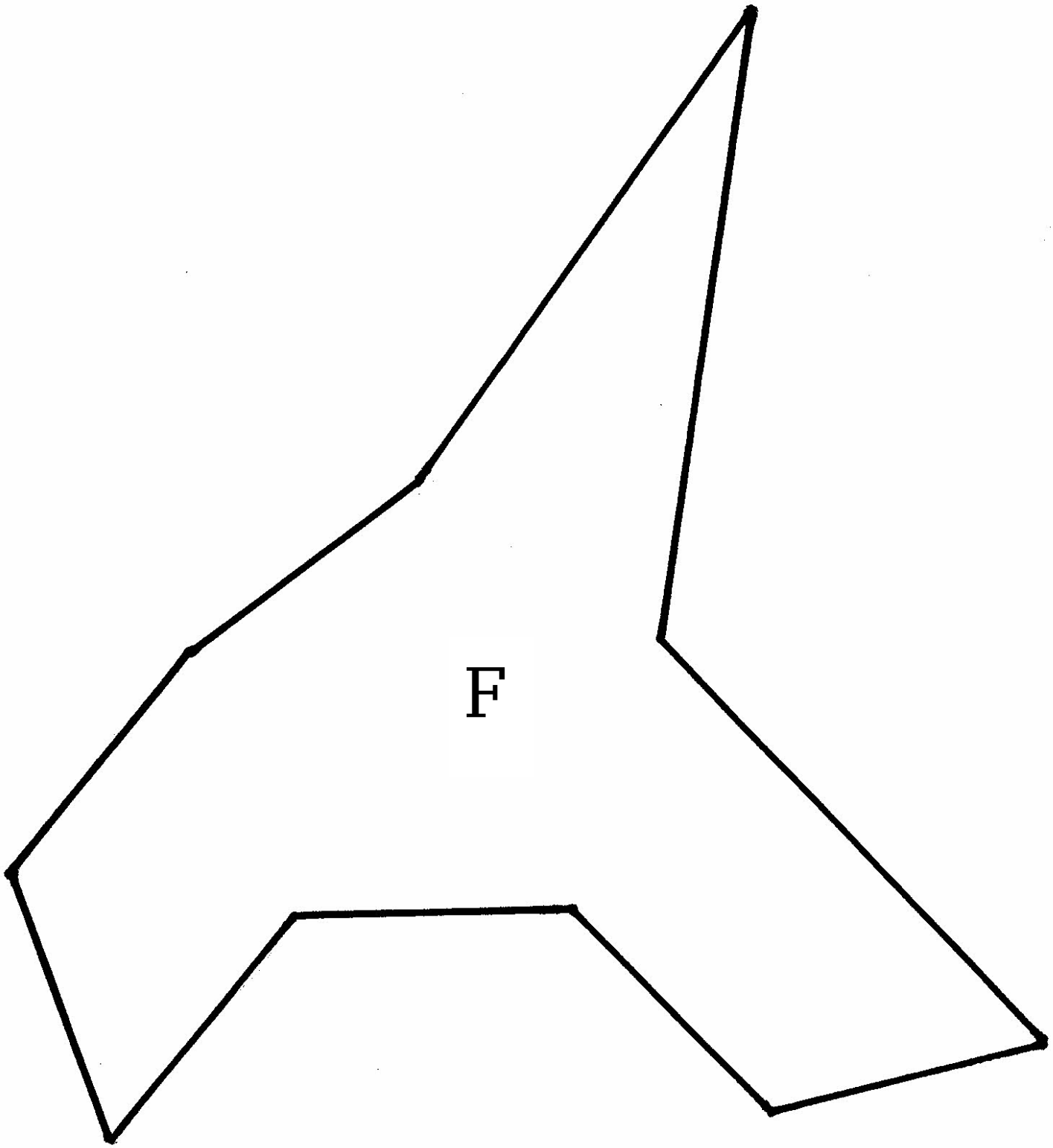

Shape Puzzles

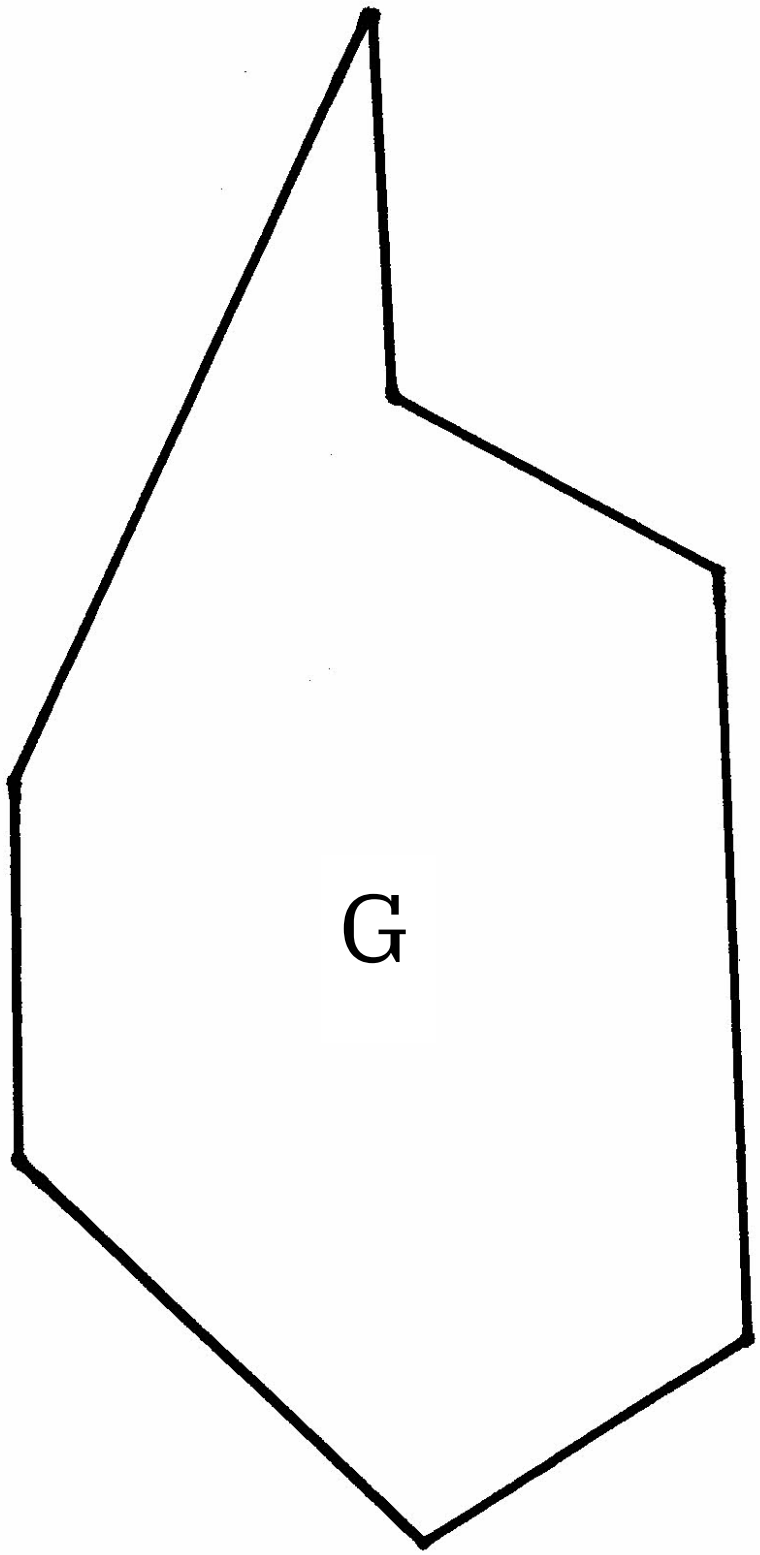

Squares from Investigations

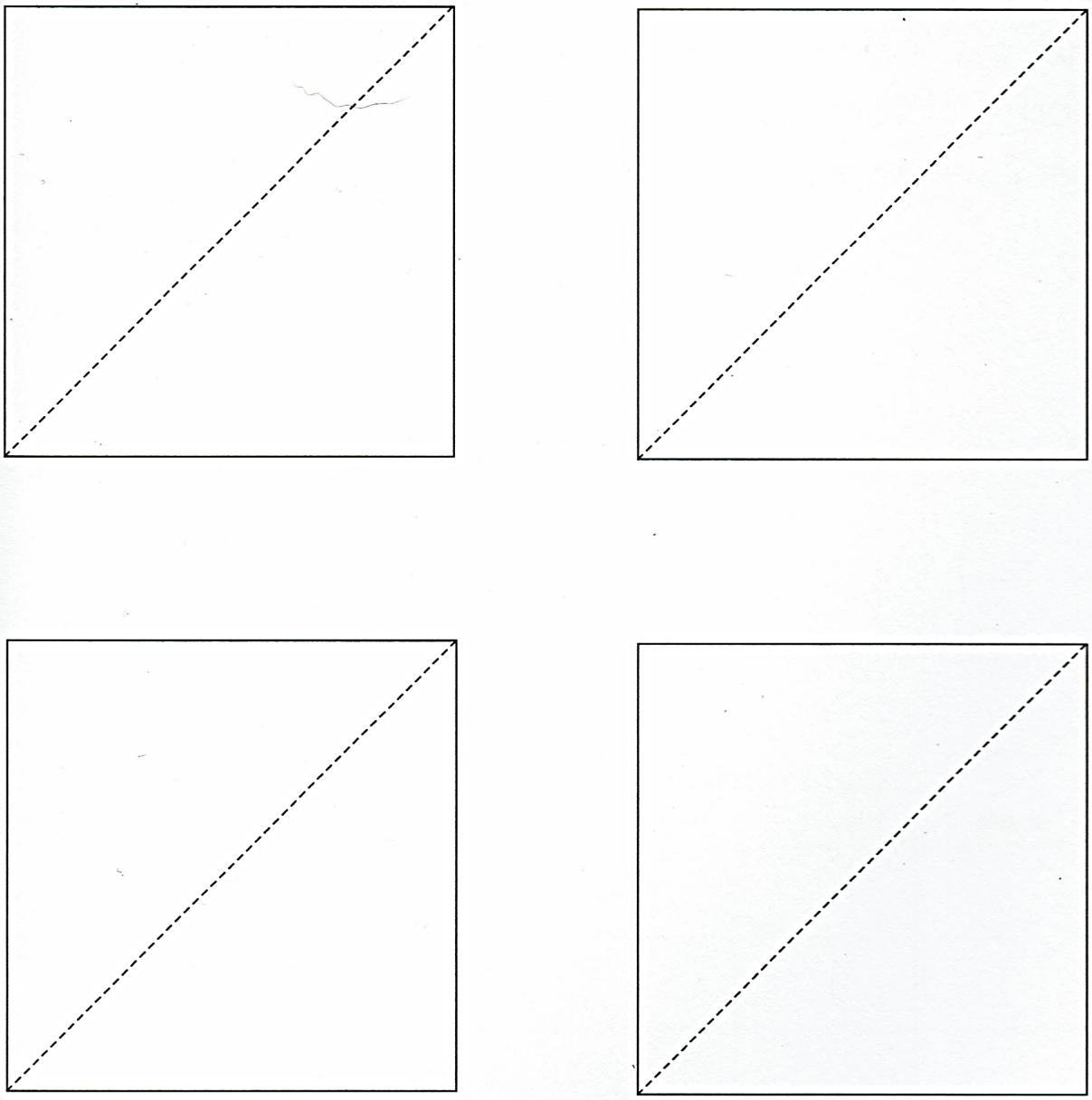

Cut out the squares. Cut each square in half along the dotted line.

From Investigations Grade 2: Shapes, Blocks and Symmetry © 2012 by Savvas Learning Company LLC, or its affiliates. Used by permission. All Rights Reserved.

Creating Shapes

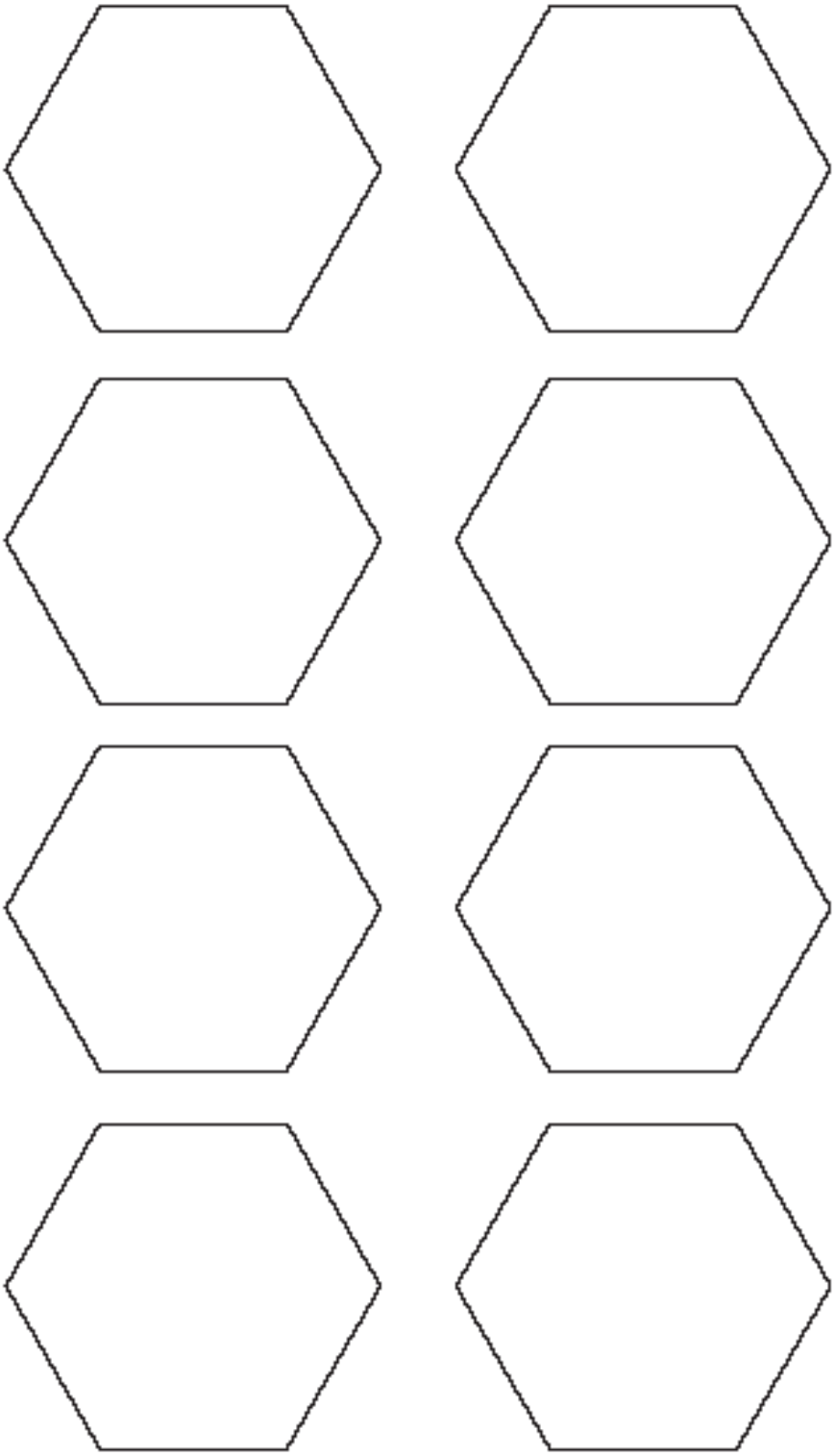

Create a Design

Use the shapes in your Shape Set. Trace the shapes on a blank piece of paper to create a design. Try to cover as much of the paper as possible.

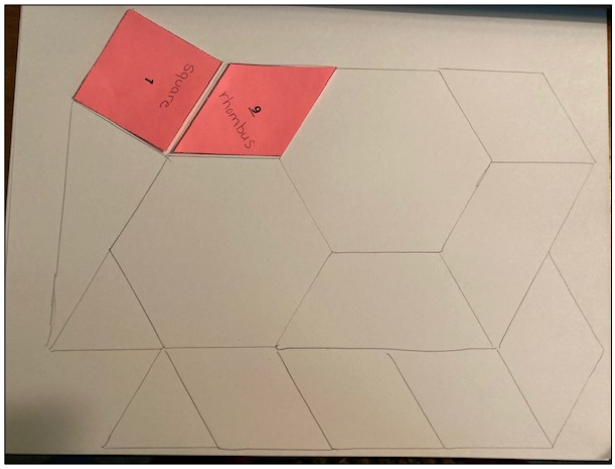

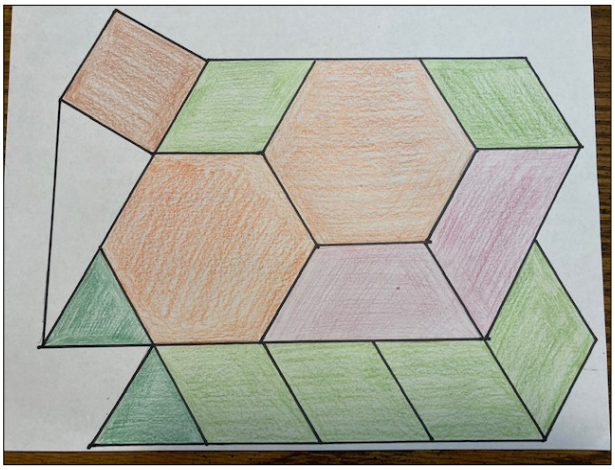

Here is an example:

Which shapes were the easiest to fit together?

Which shapes were the hardest to fit? Why?

Rectangle Activity from Investigations Page 1

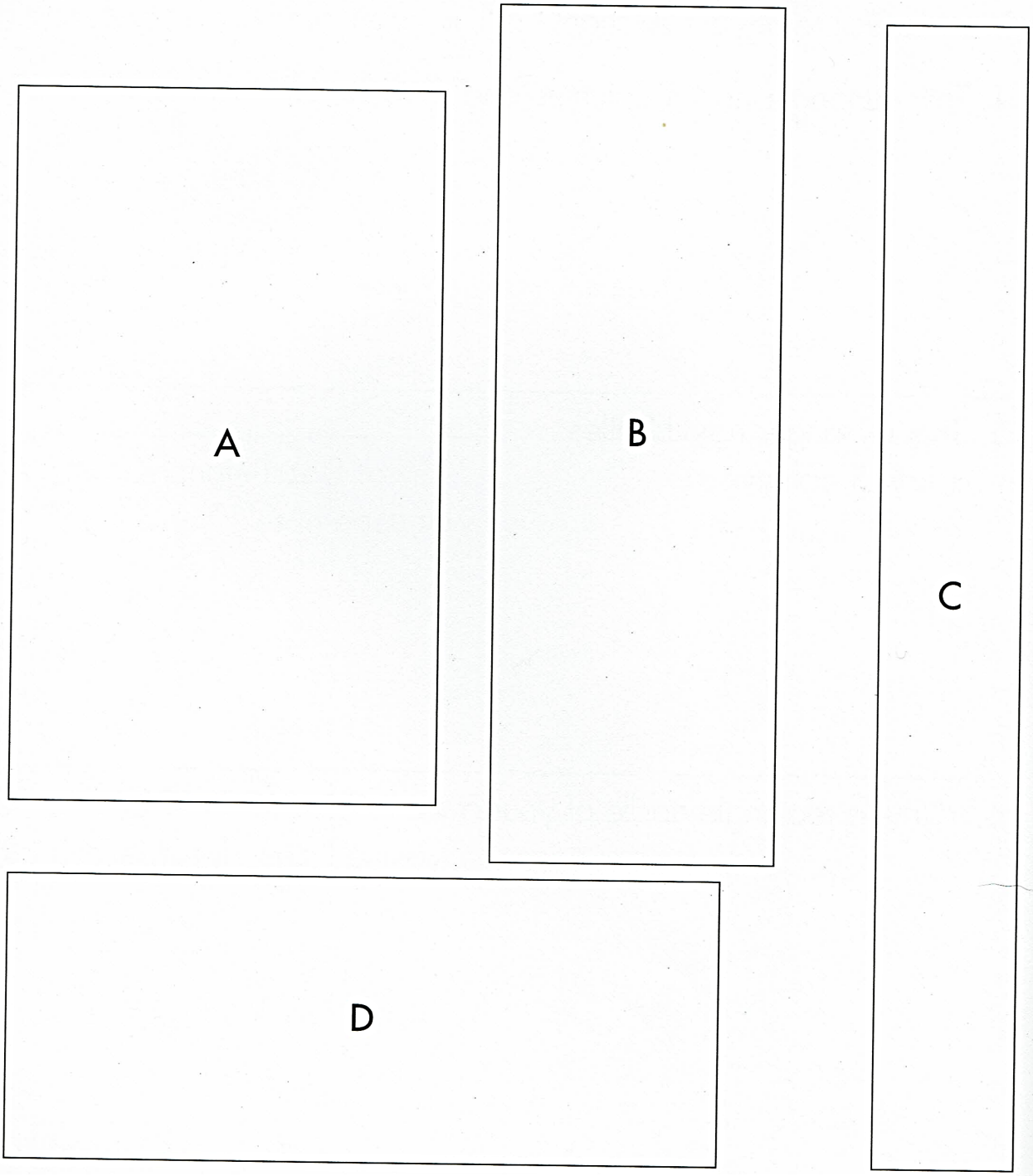

Cut out the rectangles. Which is the smallest? Which is the biggest? Put them in order.

From Investigations Grade 2: Shapes, Blocks and Symmetry © 2012 by Savvas Learning Company LLC, or its affiliates. Used by permission. All Rights Reserved.

Rectangle Activity from Investigations Page 1

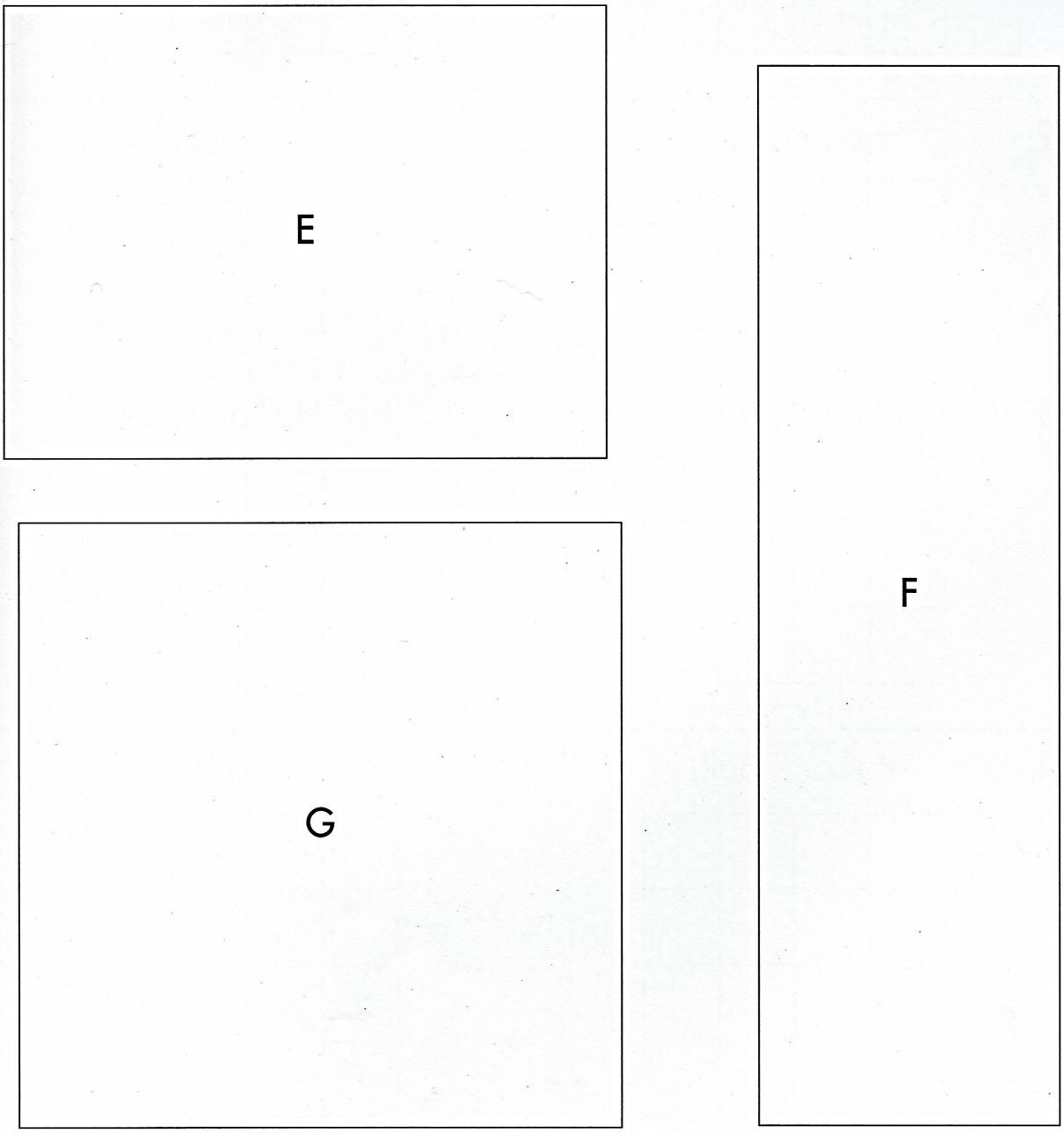

Cut out the rectangles. Which is the smallest? Which is the biggest? Put them in order.

From Investigations Grade 2: Shapes, Blocks and Symmetry © 2012 by Savvas Learning Company LLC, or its affiliates. Used by permission. All Rights Reserved.

Rectangles

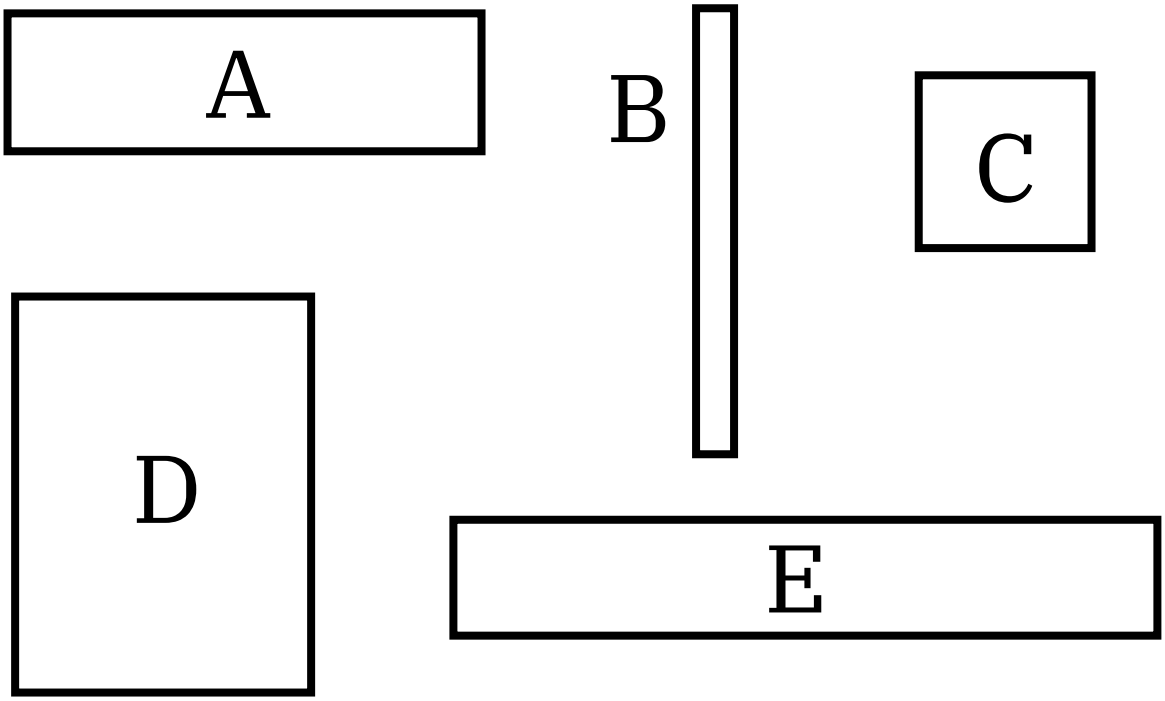

What do these shapes have in common?	What has this shape in real life?
Draw two more rectangles.	Draw two shapes that are NOT rectangles.

Find the Rectangles

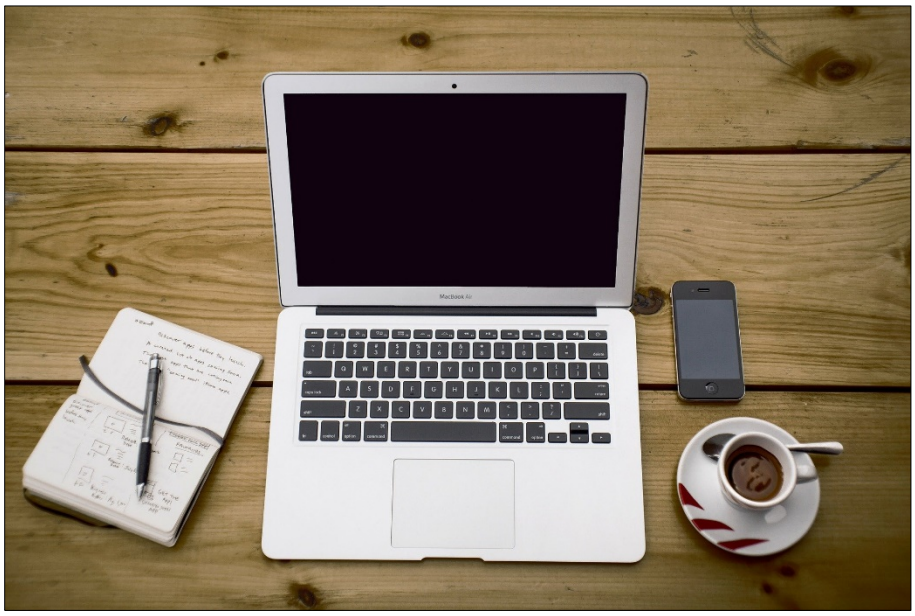

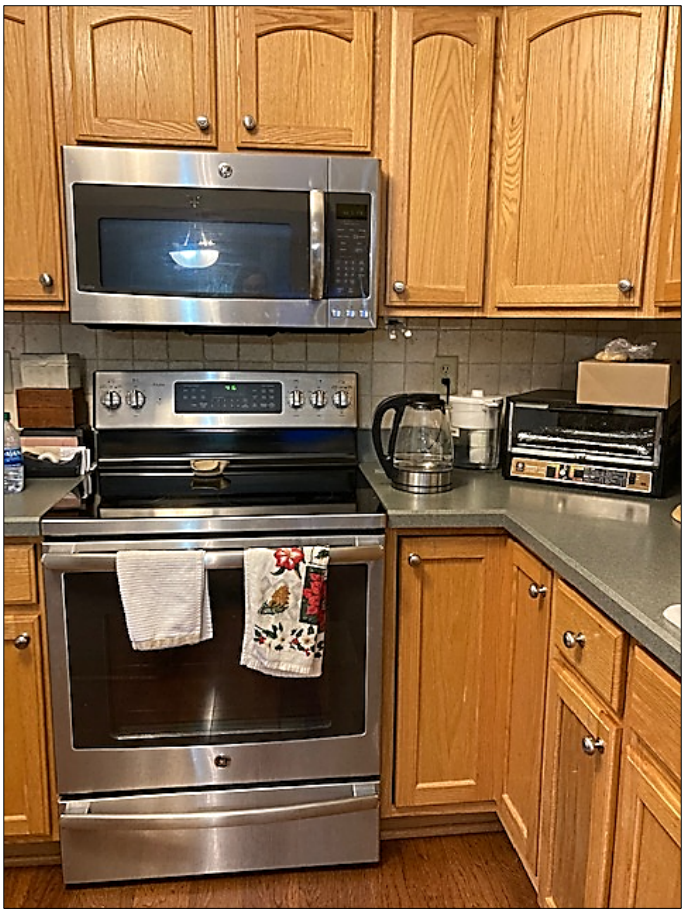

Name _____ **Date** _____

Unit 1: Putting Together and Taking Apart Shapes

Objective	My Progress (Struggling, Learning, Mastery)
I can break a shape into simpler shapes.	
I can put simple shapes together to make a new shape.	
I can identify a rectangle.	

UNIT 2: Finding Half and Understanding Symmetry

Halves and Not Halves

Use 2 colors. Color each rectangle to show halves and not halves.

1. Half-and-Half

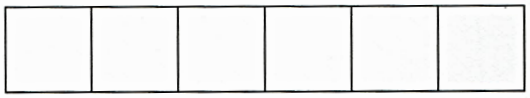

Not Half-and-Half

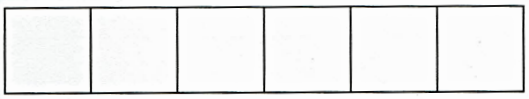

2. Half-and-Half

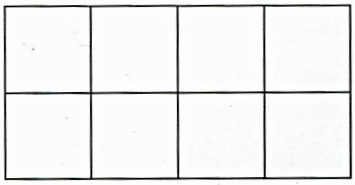

Not Half-and-Half

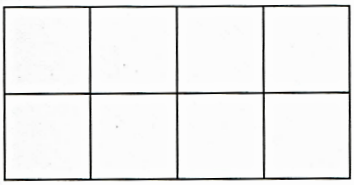

3. Half-and-Half

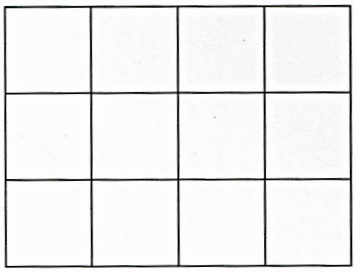

Not Half-and-Half

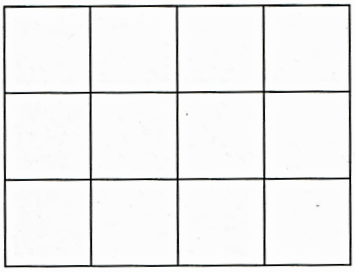

4. Half-and-Half

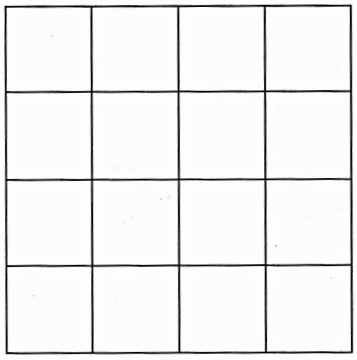

Not Half-and-Half

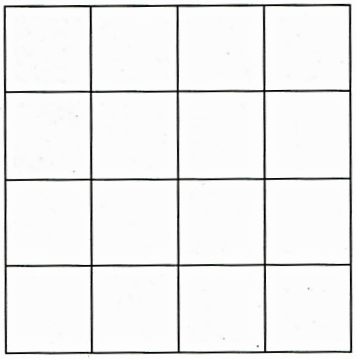

From Investigations Grade 2: Shapes, Blocks and Symmetry © 2012 by Savvas Learning Company LLC, or its affiliates. Used by permission. All Rights Reserved.

Shape Halves

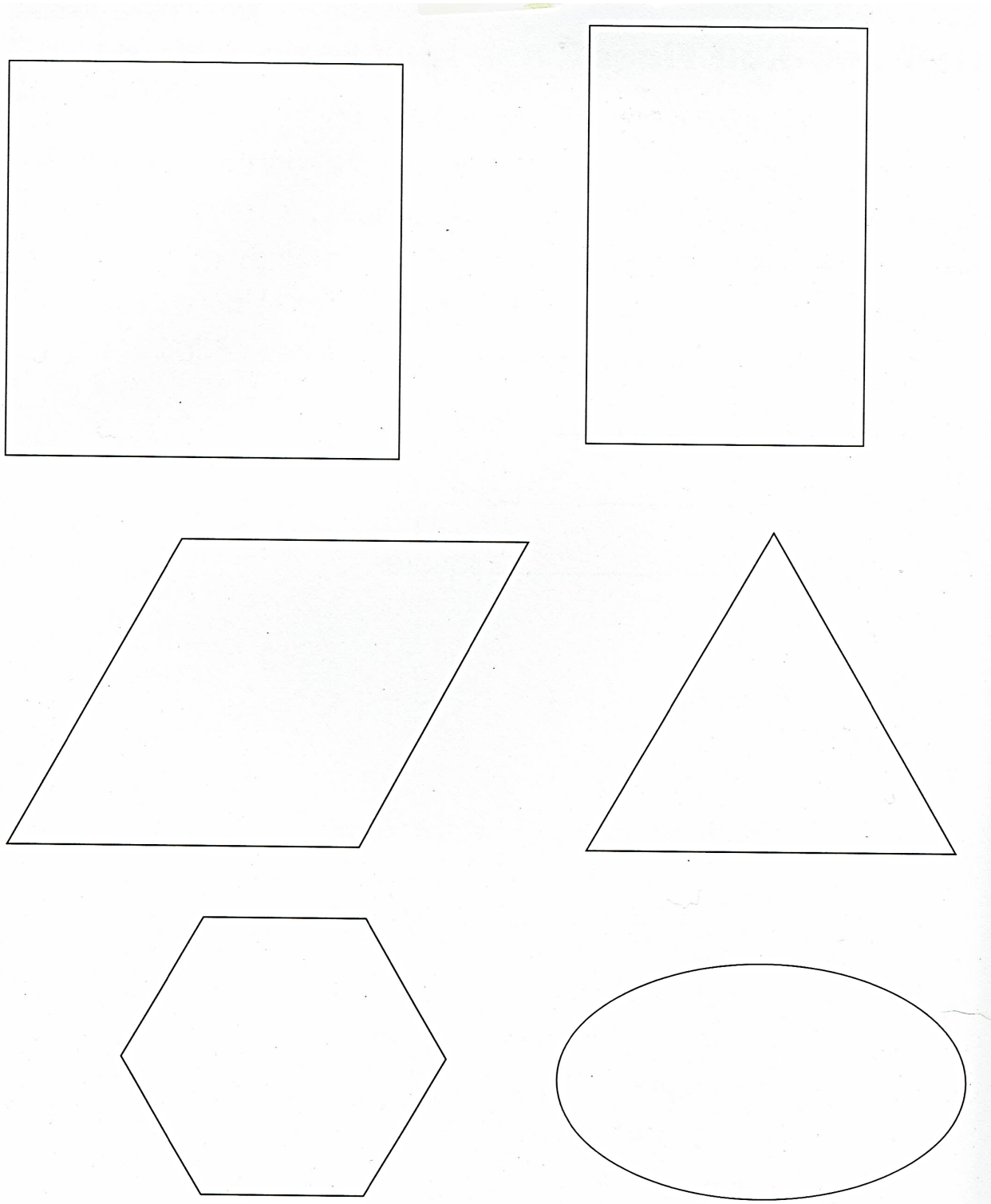

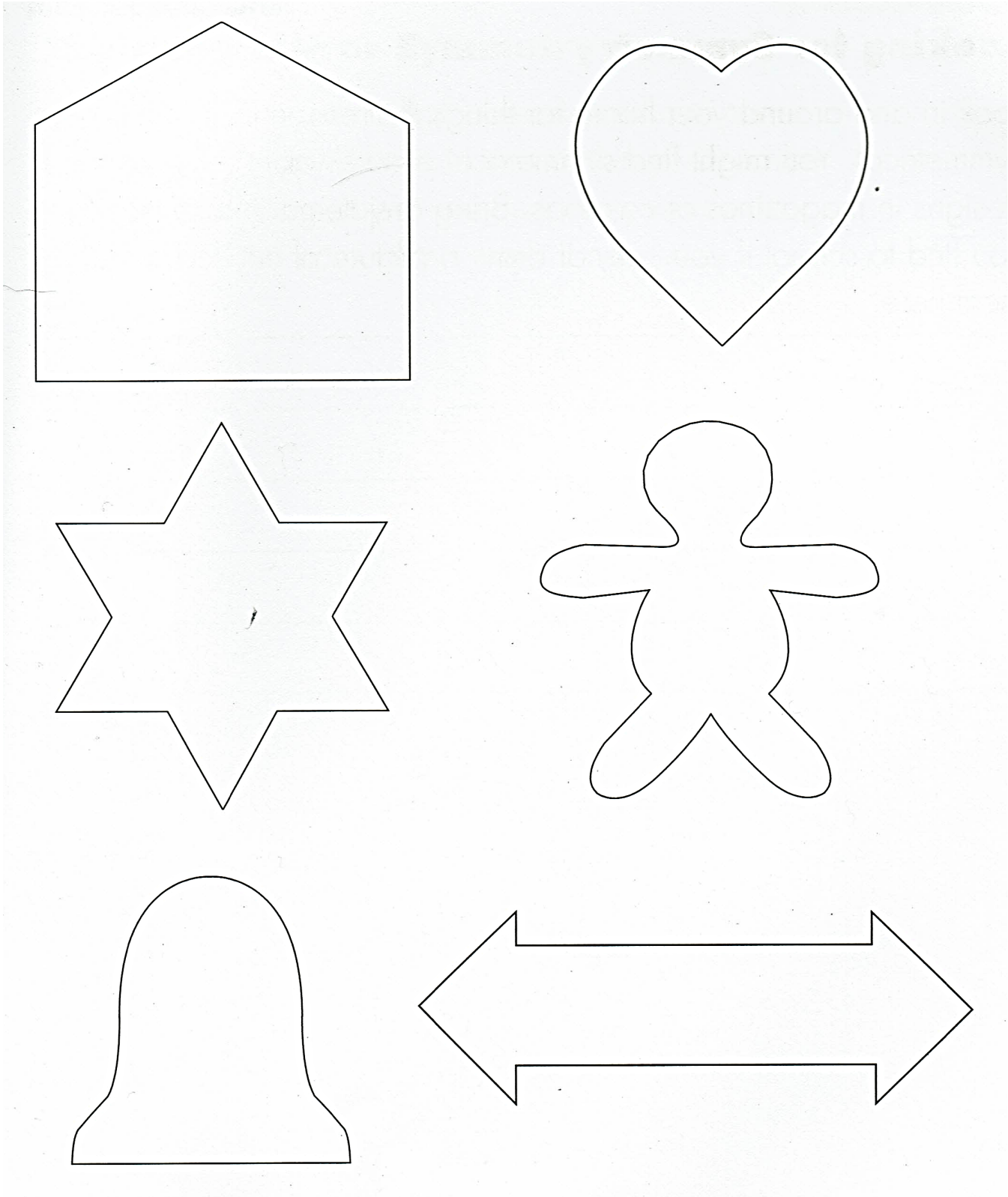

From Investigations Grade 2: Shapes, Blocks and Symmetry © 2012 by Savvas Learning Company LLC, or its affiliates. Used by permission. All Rights Reserved.

From Investigations Grade 2: Shapes, Blocks and Symmetry © 2012 by Savvas Learning Company LLC, or its affiliates. Used by permission. All Rights Reserved.

Making Symmetrical Shapes

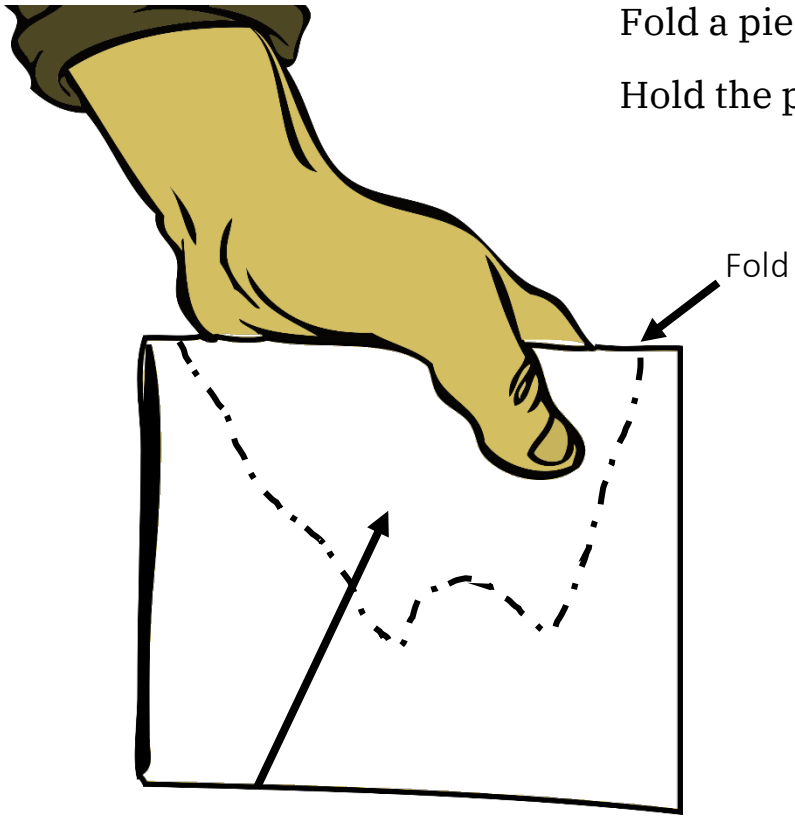

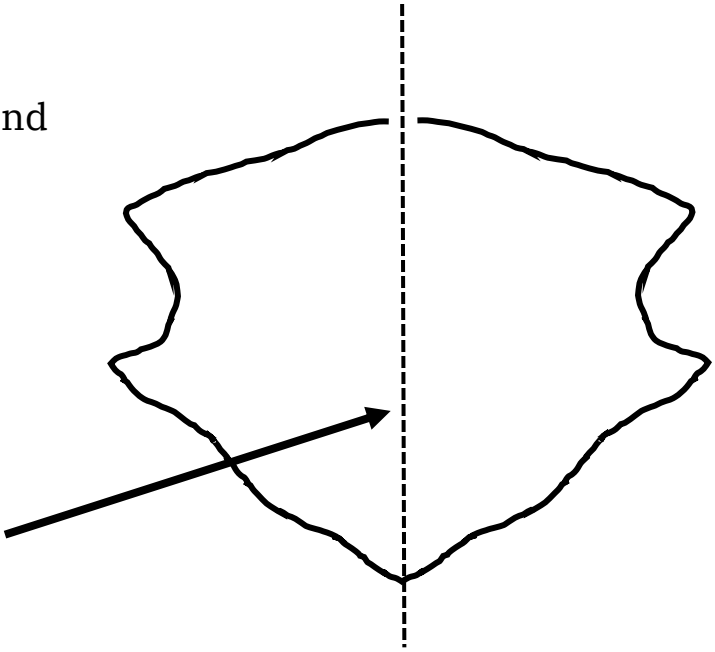

Fold a piece of paper.

Hold the paper on the folded side.

Use scissors to cut the paper around your hand.

Unfold the shape that you cut out.

You have a symmetrical shape.

The fold is the line of symmetry.

Symmetry

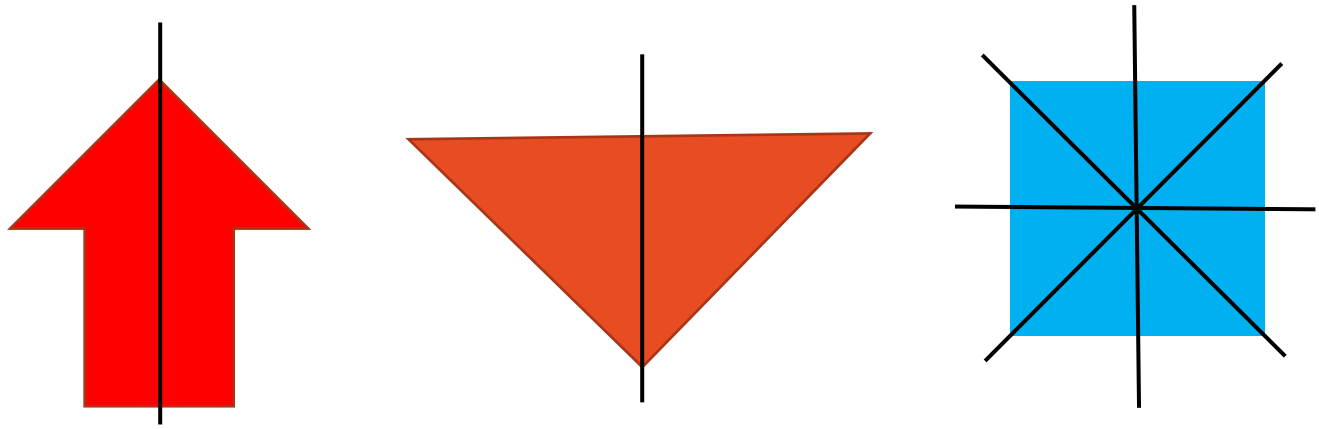

Symmetry is when a shape or image is the same when folded over a line. The line is called a **line of symmetry**. The shape is said to be **symmetrical**.

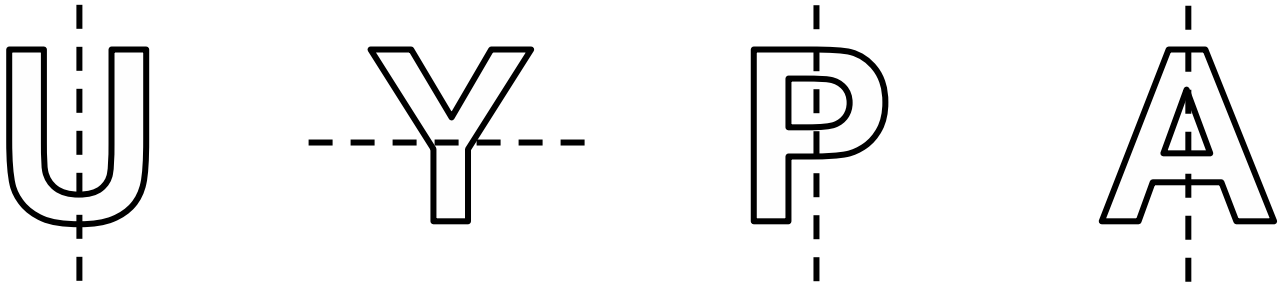

Are the dashed lines below lines of symmetry?

Lines of Symmetry

Is the dashed line a <u>line of symmetry</u>?

1) 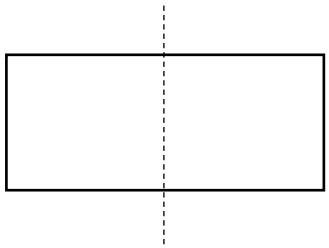	2) 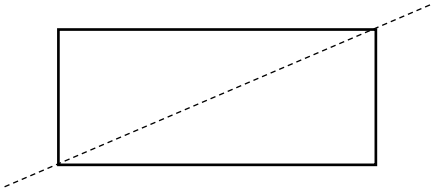
3) 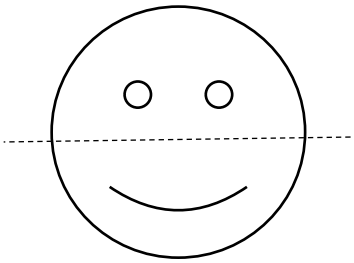	4) 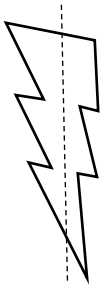
5) 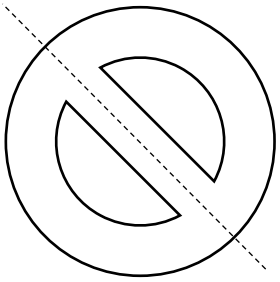	6) 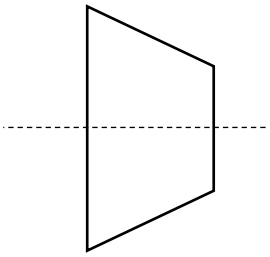
7) 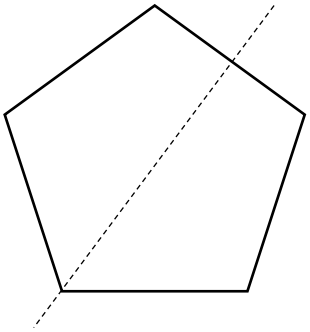	8) 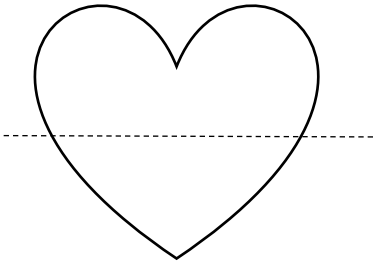

Symmetrical or Not?

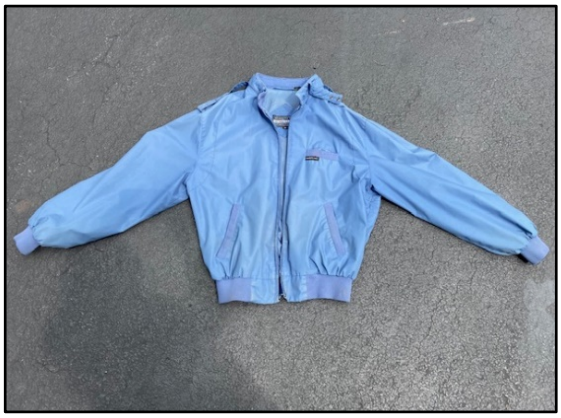

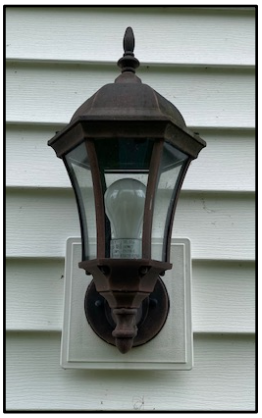

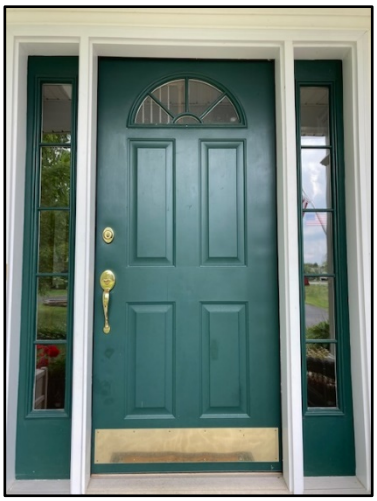

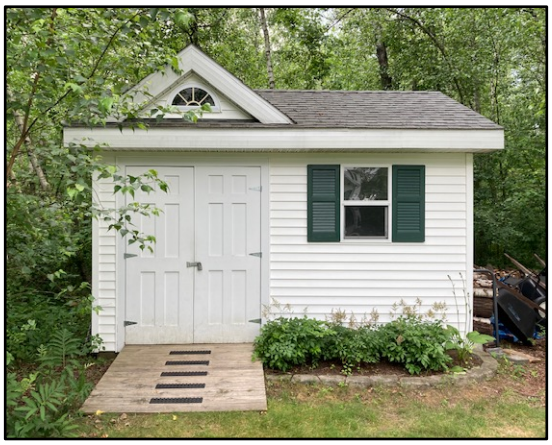

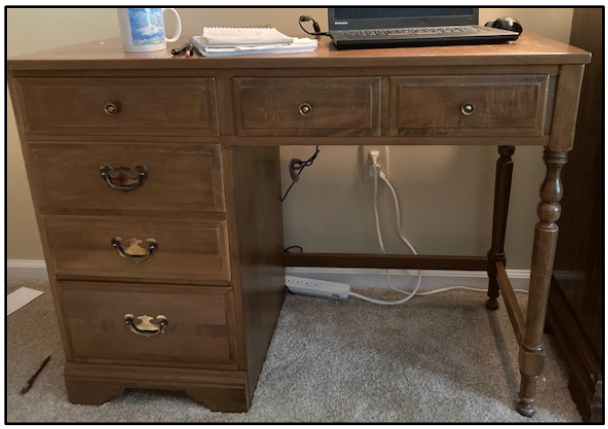

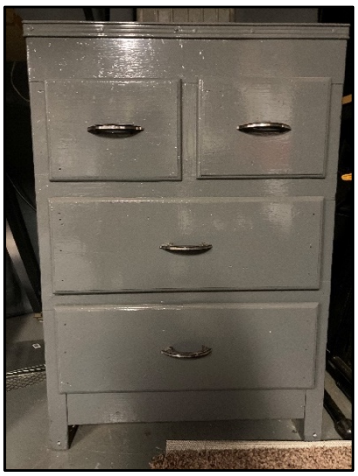

Symmetry in Nature

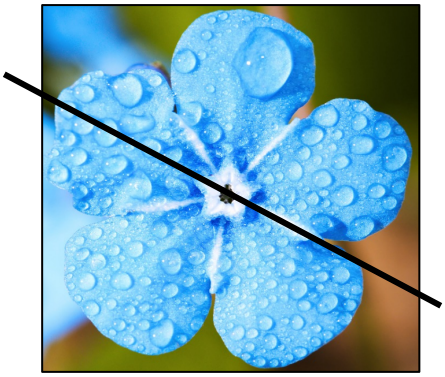

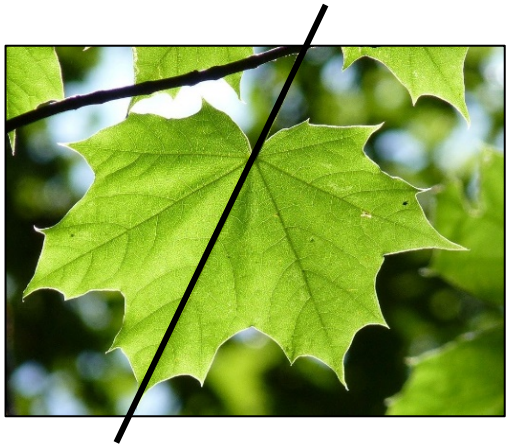

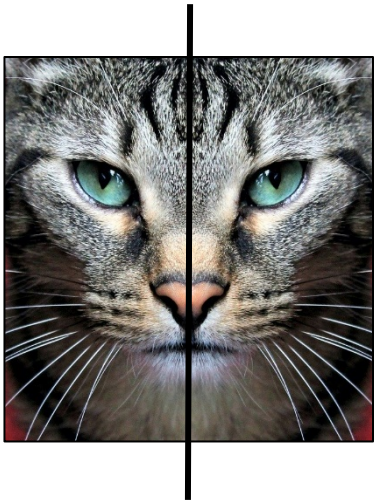

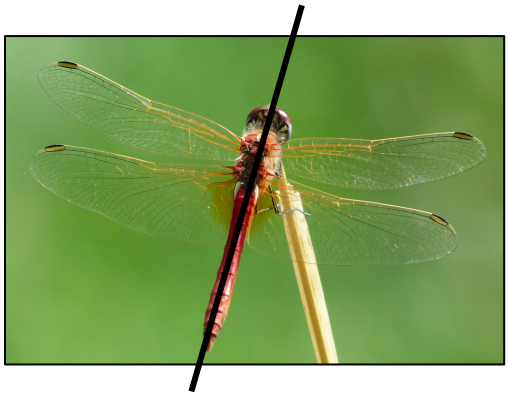

Where else do you see symmetry in nature?

Explain and draw a picture.

Front and Side Views

Is it a line of symmetry? Write **yes** or **no**.

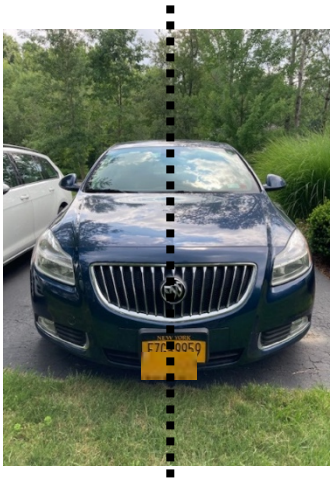

Car

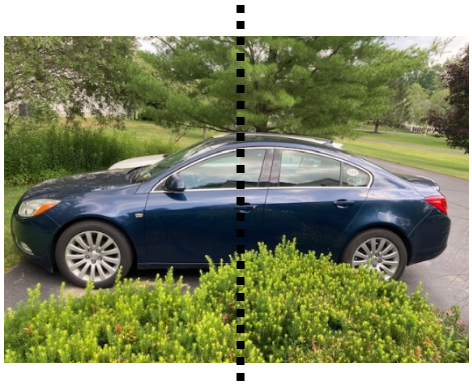

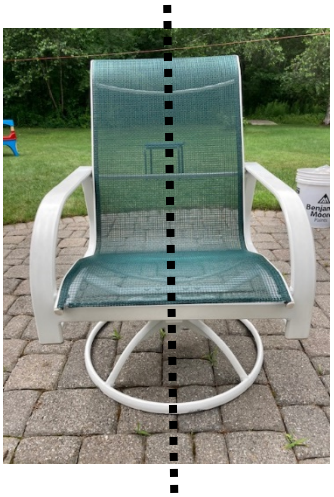

Chair

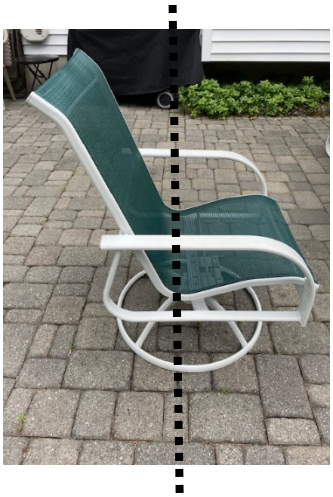

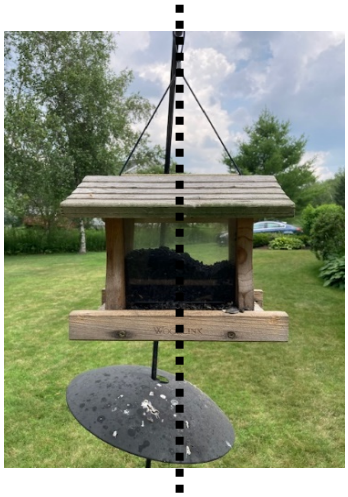

Bird Feeder

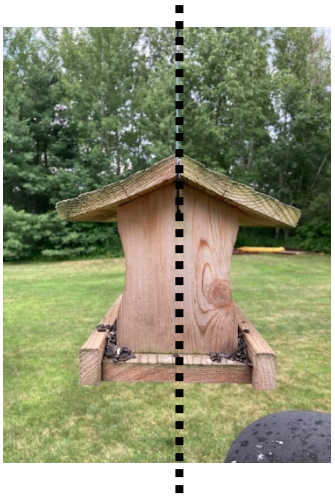

Finish the Shape

Draw the other side of each symmetrical shape.

Example:

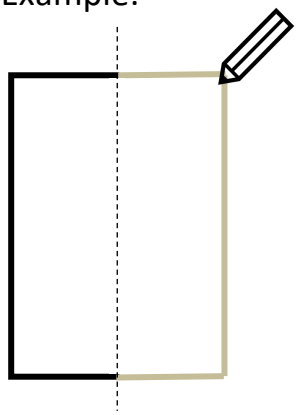

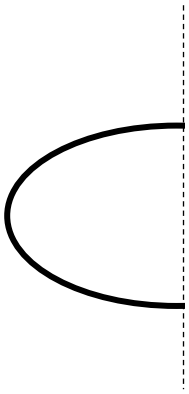

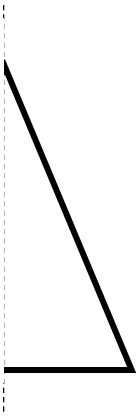

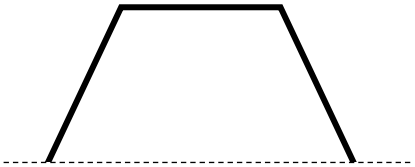

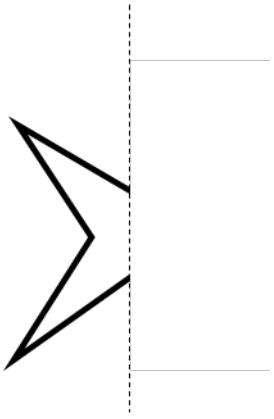

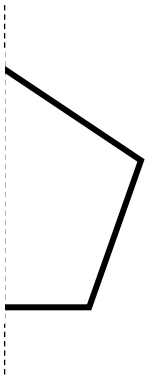

Draw two of your own symmetrical shapes below.

Adinkra Symbols

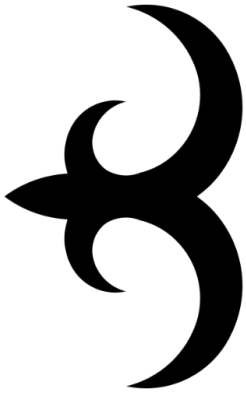

Adinkra symbols are common in Ghana. They are traditional symbols of the Asante culture. Each symbol represents an ideal or belief. There is often a proverb that goes with the symbol. For example, Akokonan (“the leg of the hen”) represents mercy and nurturing. This comes from the proverb, “The hen steps on her chicks but does not hurt them.”

Adinkra symbols are most commonly used in textiles (cloth). The cloth is worn to ceremonies and special events, like funerals. Today, Adinkra symbols are also used in architecture, sculptures, pottery, and even in company logos.

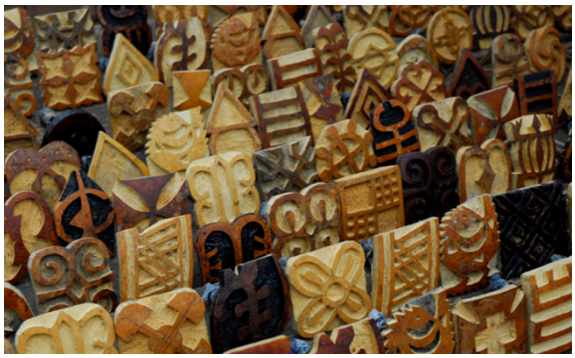

To stamp the cloth, artists carve the symbols into a calabash (a type of gourd that can become very hard). They attach bamboo sticks for grip. The ink is made from the bark of a Badie tree. The cloth is laid out on a table, the stamps are pressed in ink and stamped on the cloth equal distances apart.

Calabash Adinkra stamps
Photo by Dr. Carol Ventura

The above text is adapted from

Barta, J., Eglash, R., & Barkley, C. (2014).Adinkra Symbols. In *Math is a Verb: Activities and Lessons from Cultures Around the World* (pp. 61-62). Reston, VA: National Council of Teachers of Mathematics.

.

Adinkra Stamped Cloth

What do you notice? What do you wonder?

Symmetry in Adinkra Symbols

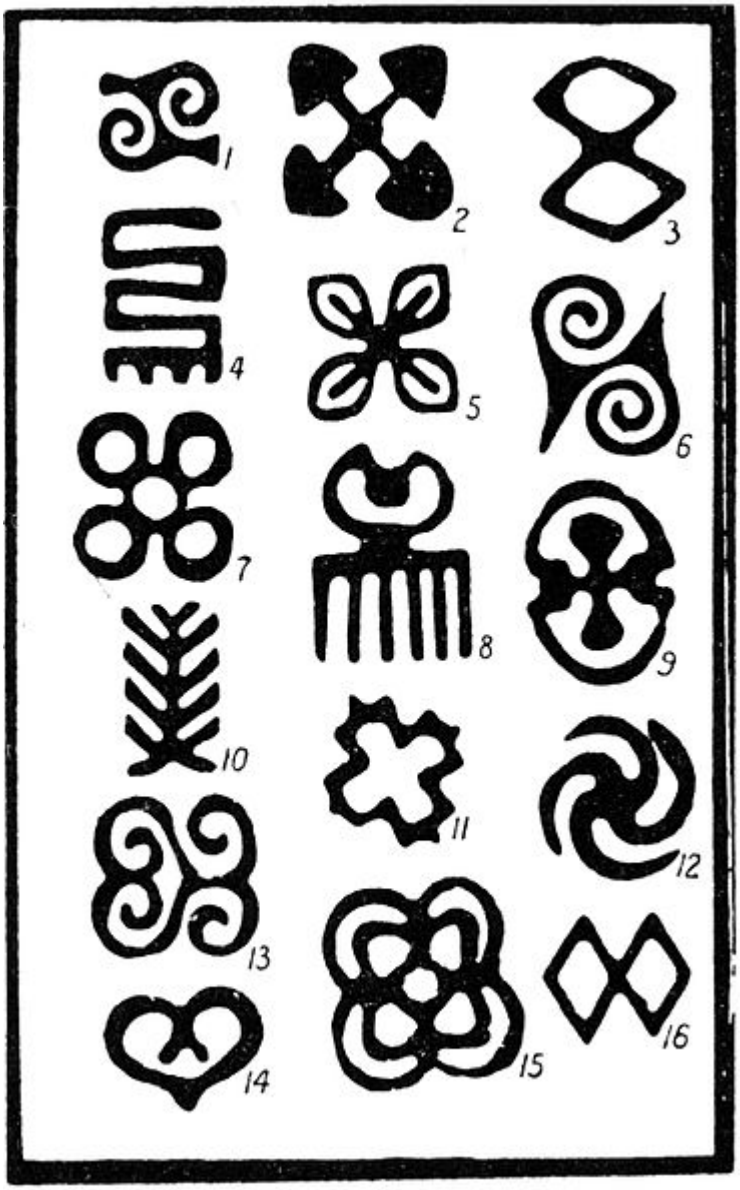

These are some Adinkra symbols. Which symbols have a line of symmetry? Which do not?

Image by Robert Sutherland Rattray

If you are curious, the next page lists the names and meanings of the symbols above.

1. Gyawu Atiko, lit. the back of Gyawu's head. Gyawu was a sub-chief of Bantama who at the annual Odwira ceremony is said to have had his hair shaved in this fashion.

2. Akoma ntoaso, “the joined hearts.”

3. Epa, handcuffs. See also No. 16.

4. Nkyimkyim, the twisted pattern.

5. Nsirewa, cowries (a type of shell)

6. Nsa, from a design of this name found on nsa cloths.

7. Mpuannum, “five tufts (of hair)”

8. Duafe. the wooden comb.

9. Nkuruma kese, lit. dried okros.

10. Aya, the fern; the word also means ' I am not afraid of you ', ' I am independent of you' and the wearer may imply this by wearing it.

11. Aban, a two-storied house, a castle; this design was formerly worn by the King of Asante alone.

12. Nkotimsefuopua, certain attendants on the Queen Mother who dressed their hair in this fashion. It is really a variation of the swastika. (Note: The swastika symbol has been used for thousands of years as a spiritual or religious symbol in cultures all over the world, usually meaning good luck or well-being. In Western cultures, it became a symbol of hate after the Nazis used it in the 1930’s. It does not have this connection in other parts of the world.)

13 and 14 Both called Sankofa, lit. turn back and fetch it.

15. Kuntinkantan, lit. bent and spread out ; nkuntinkantan is used in the sense of ' do not boast, do not be arrogant '.

16. Epa, handcuffs, same as No. 3.

The above text is from

R.S. Rattray. (1927). Religion and Art in Ashanti. Oxford: Clarendon Press.

Name _____ **Date** _____

Unit 2: Finding Half and Understanding Symmetry

Objective	My Progress (Struggling, Learning, Mastery)
I can find half of different types of shapes.	
I can find a line of symmetry in a shape.	

UNIT 3: Right Angles and Parallel Lines

Angles in the Body

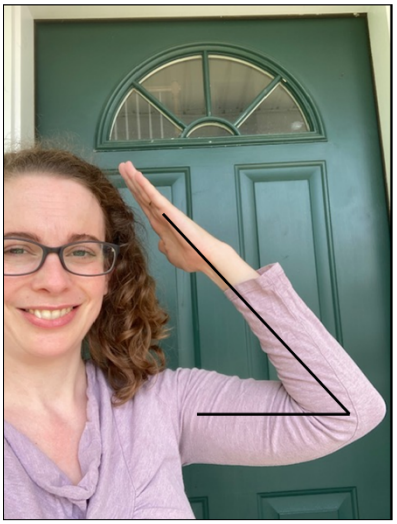

Small

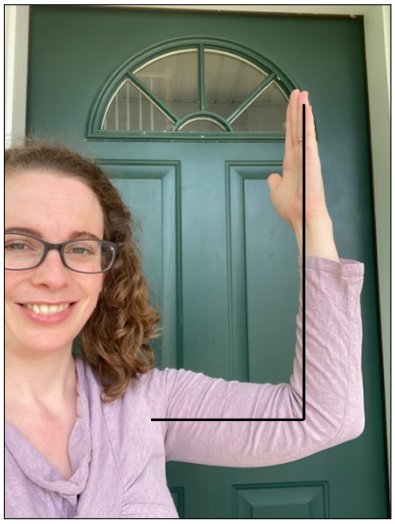

Right

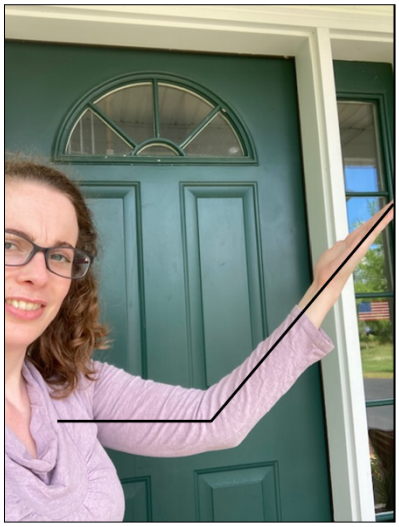

Large

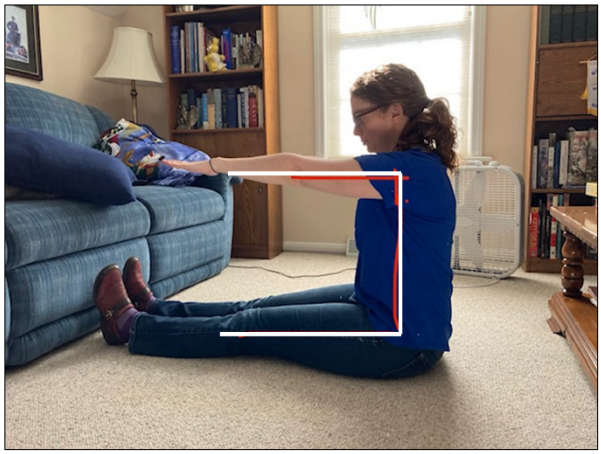

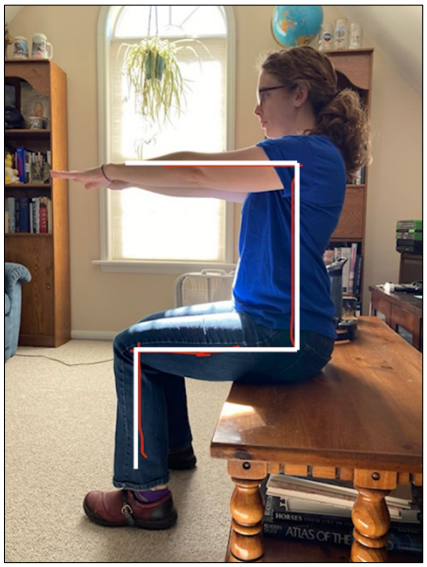

Which joints are making right angles?

Right Angles: Paper Test

A **right angle** looks like the corner of a square.

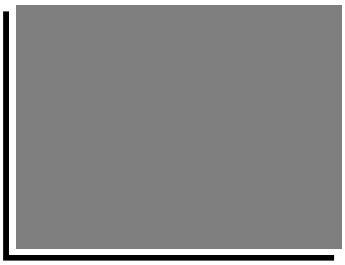

You can check for a right angle because the corner of a piece of paper will fit into it perfectly.

Paper test:

Does the corner of a paper fit?

Yes? It's a right angle!

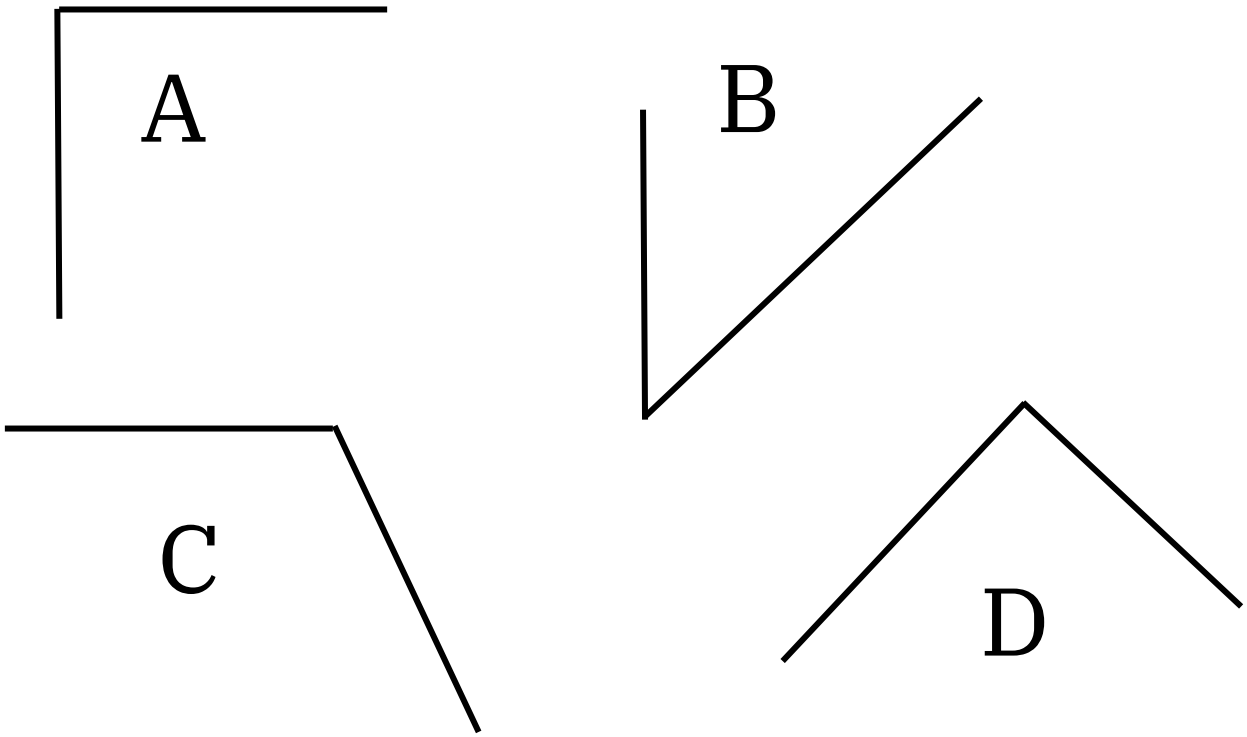

Use the paper test to see if the angles below are right angles.

Trapezoids

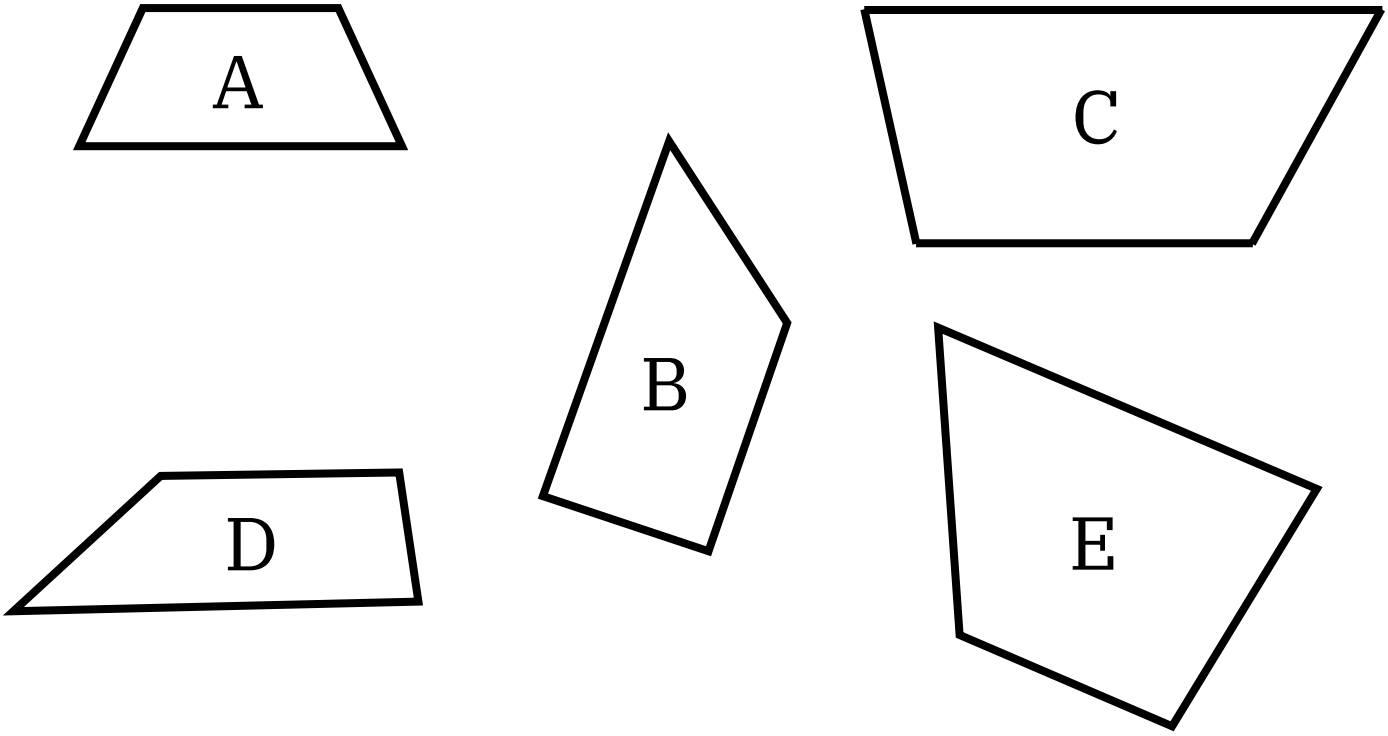

What do these shapes have in common?	What has this shape in real life?
Draw two more trapezoids.	Draw two shapes that are NOT trapezoids.

Trapezoids

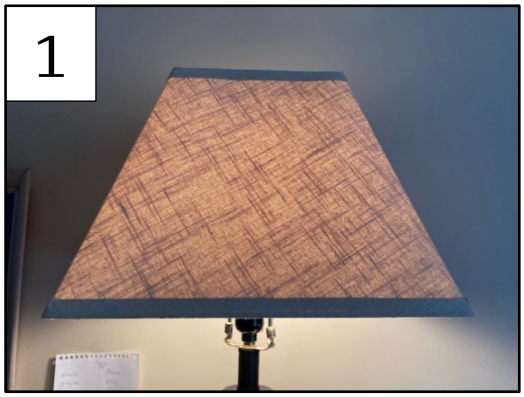

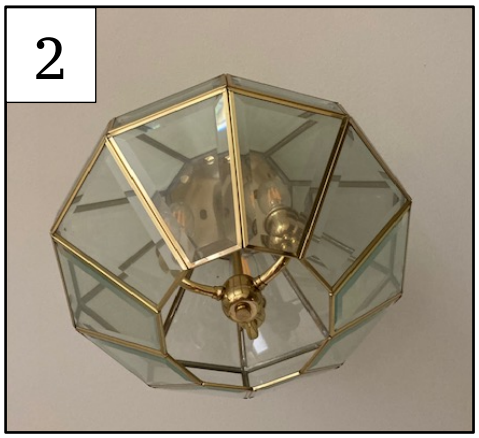

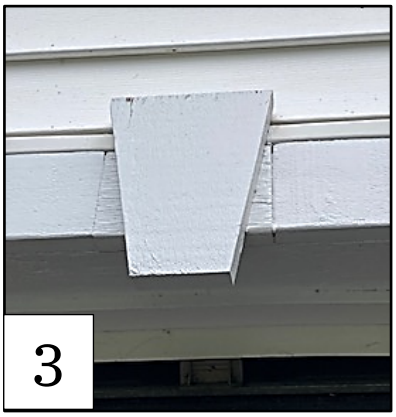

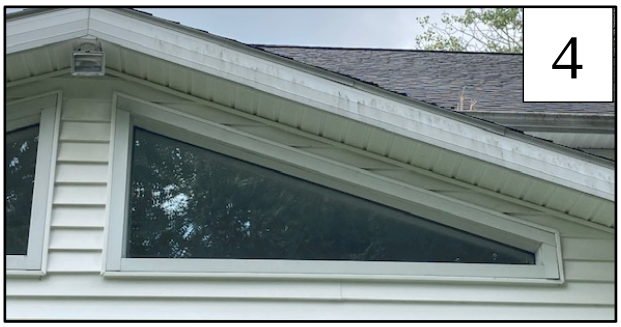

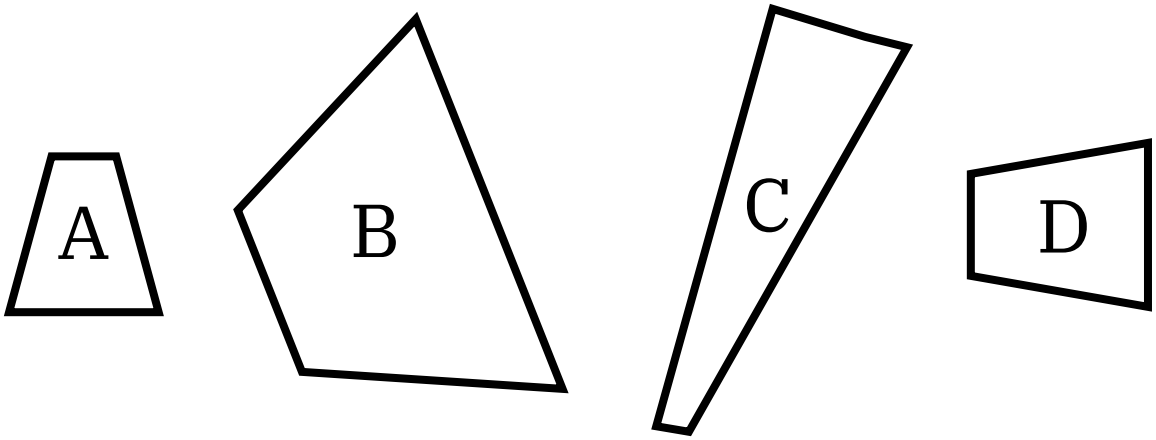

Match each photo to the trapezoid shape seen in the photo.

Parallel or Not?

Parallel lines go the same direction. They are always the same distance apart. They will never meet.

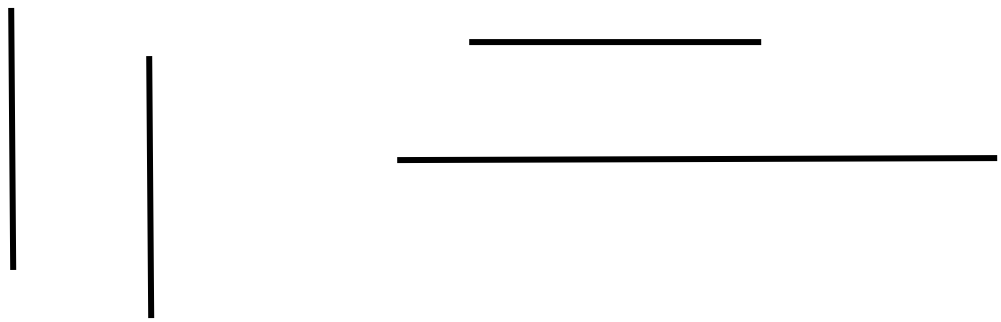

These are examples of parallel lines.

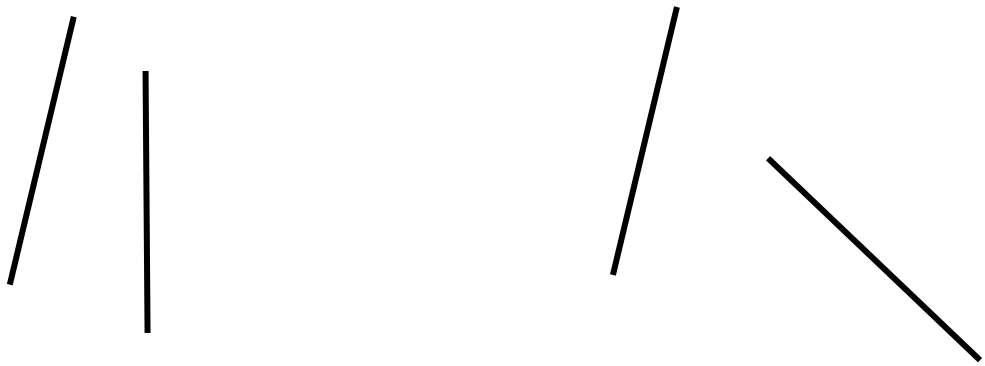

These are examples of lines that are not parallel. If you continued the lines, they would cross.

Checking for Parallel Lines

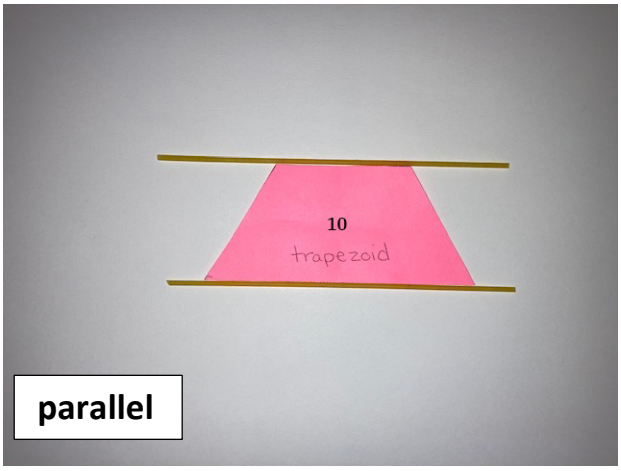

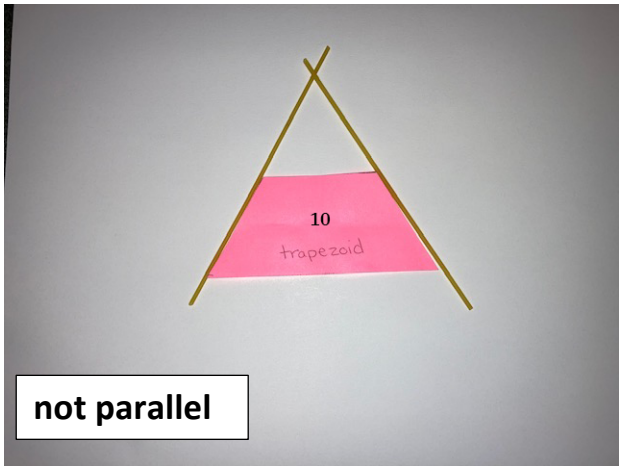

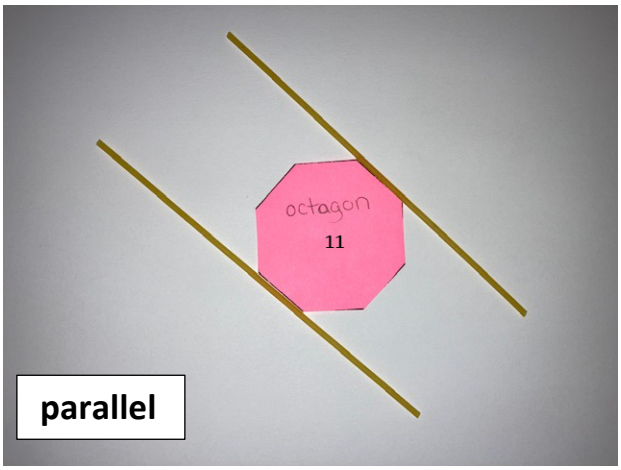

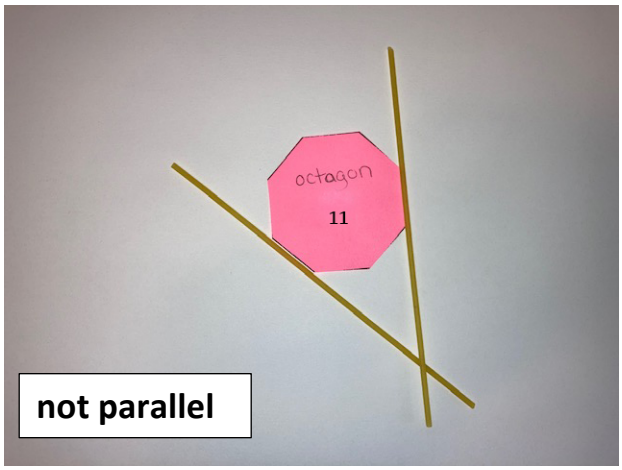

You can use spaghetti, or something else long and skinny, to check if two sides of a shape are parallel.

Parallel

These are pairs of sides that are parallel.

The lines will never cross.

Not Parallel

These are pairs of sides that are not parallel.

The spaghetti shows that the lines, if they continue, will cross.

Parallel Lines

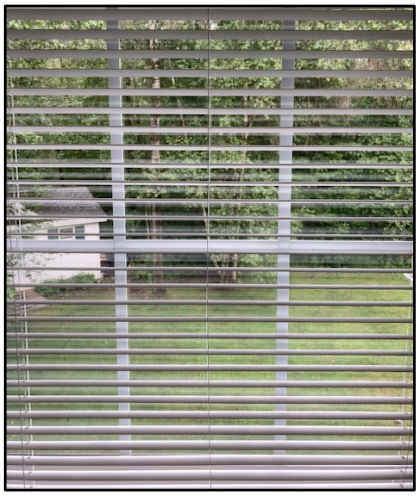

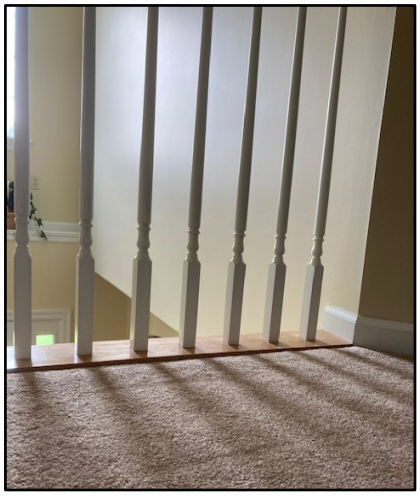

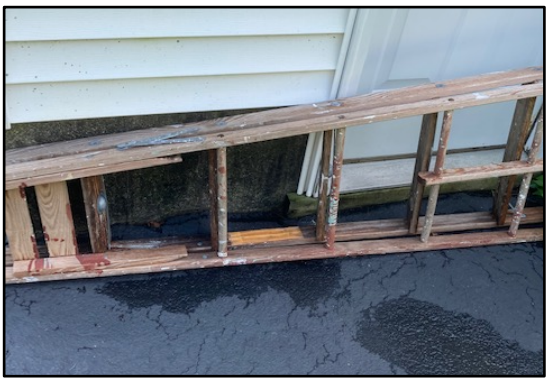

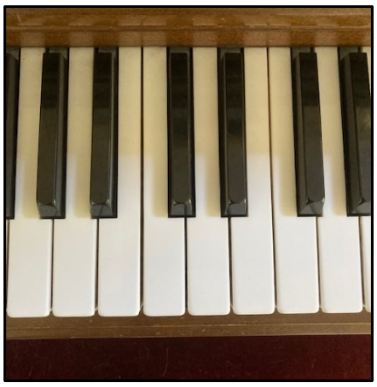

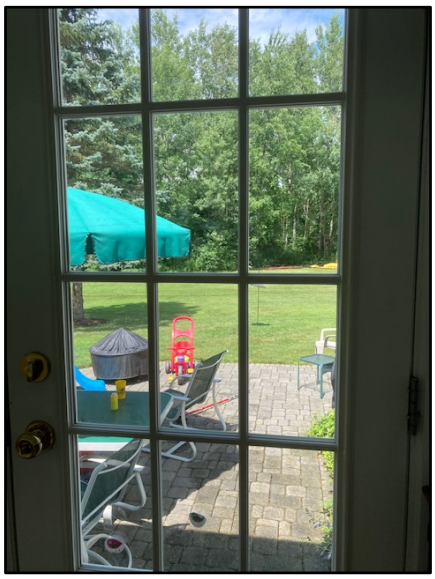

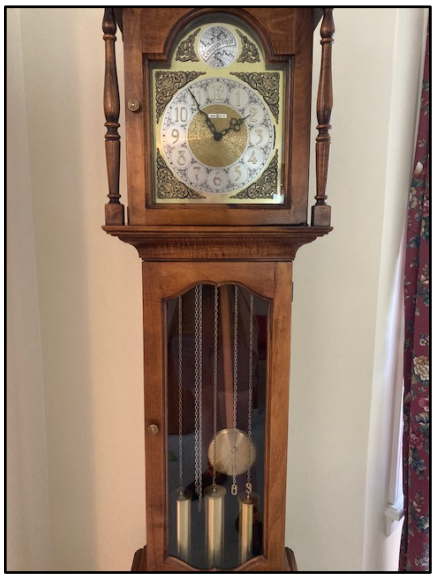

Triangles

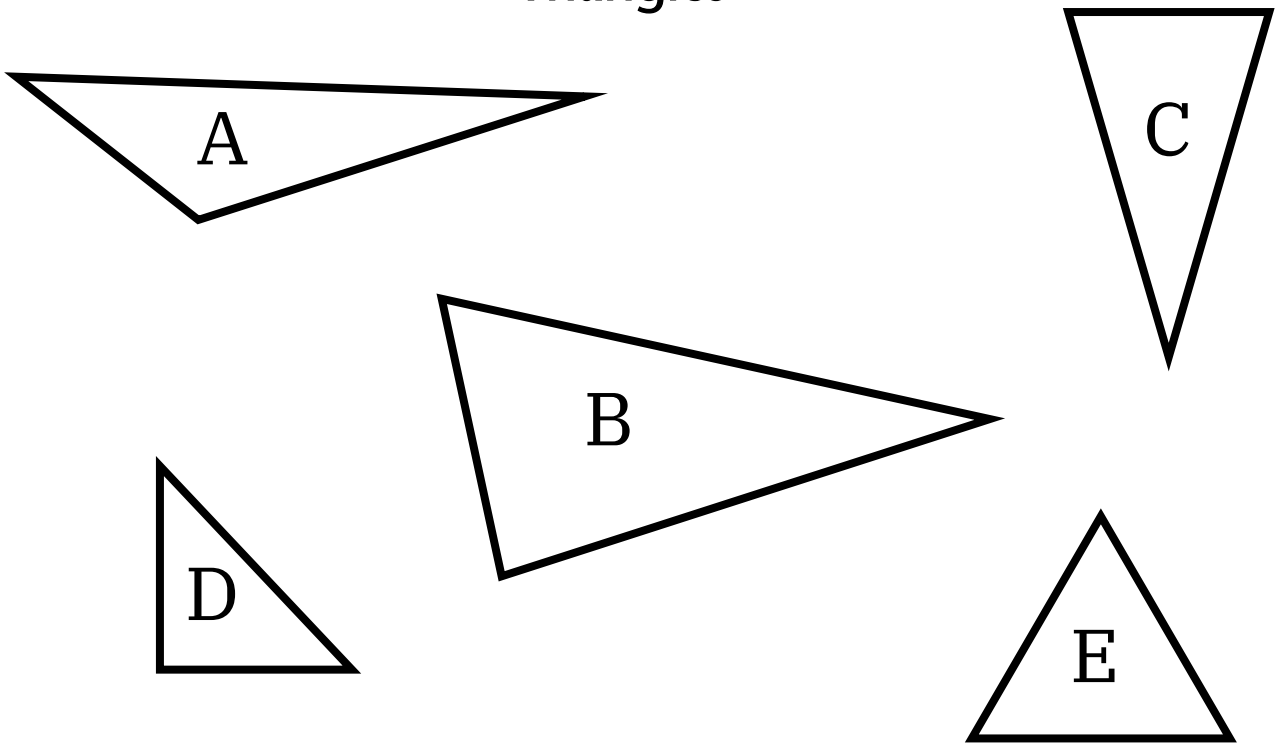

What do these shapes have in common?	What has this shape in real life?
Draw two more triangles.	Draw two shapes that are NOT triangles.

Triangles: Same and Different

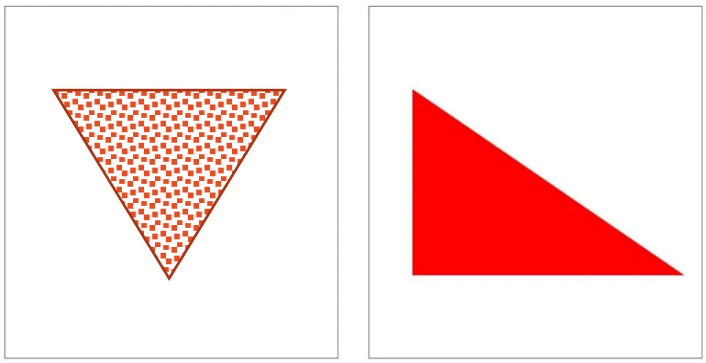

On a piece of paper, make two columns. In one column, list the things that are the same in this picture. In the other column, list the things that are different.

Things that are the same	Things that are different

(Credit: Brian Bushart, https://samedifferentimages.wordpress.com)

How Do You Make Sure the Corners Are Square?

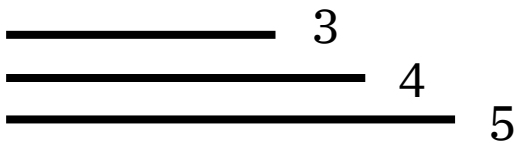

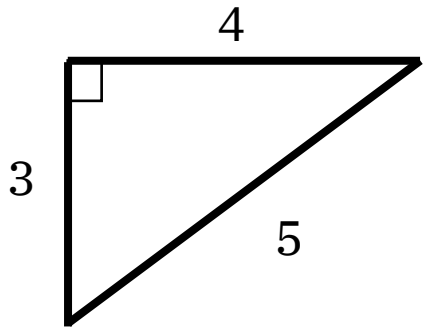

You will need three lengths: one 3 inches long, one 4 inches long, and one 5 inches long (you can also use lengths of 3, 4, and 5 centimeters). Put them together to make a triangle.

Did you notice something about your triangle? It has a right angle! The lengths 3, 4, and 5 will always create a triangle with a right angle (also called a right triangle).

Making a 3-4-5 triangle is a method for making a right angle that has been used for thousands of years. We know it was used by the Babylonians, an ancient civilization in the Middle East, and by the Egyptians in Northern Africa, before it was brought to Greece (and Europe) by Pythagoras around 500 BCE.

Source: https://www.livescience.com/earliest-form-of-pythagorean-triplet

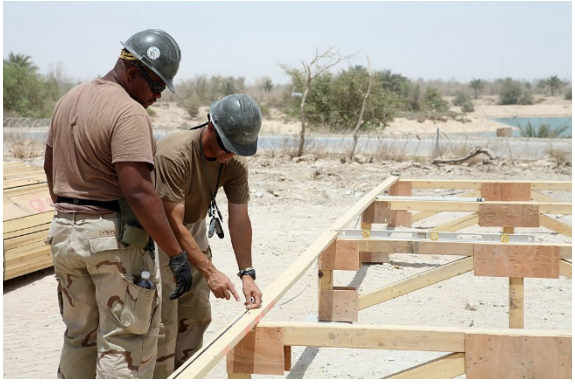

This method is still commonly used by carpenters and construction workers today to check that the angles on a building are right angles.

U.S. Navy photo by Mass Communication Specialist 2nd Class Kenneth W. Robinson

Name _____ **Date** _____

Unit 3: Right Angles and Parallel Lines

Objective	My Progress (Struggling, Learning, Mastery)
I can identify a right angle in a shape.	
I can identify parallel lines in a shape.	
I can identify triangles and trapezoids.	

Review and Extension

Flags: Did You Know?

Flags were originally used on the battlefield. They could be used to identify an army and to signal across a distance.

Later, flags became common on ships. A ship's flag would show which country the ship was from. Like on the battlefield, flags were also used to signal and communicate between ships.

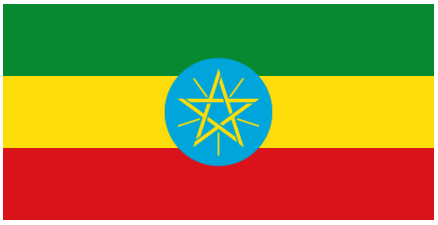

Now flags have become national symbols. Cloth flags like we have today were first used in India and China more than 2000 years ago. A country's flag often uses colors or designs to show its cultural, religious, or political connections to other countries. For example, the flag of Ethiopia uses green, yellow, and red. Since Ethiopia was one of the oldest independent states in Africa, these colors were adopted by many other African countries, and became associated with Pan-Africanism.

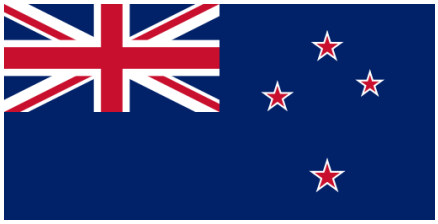

Some flags of former British colonies still have the British "Union Jack" as part of their flag. Not everyone likes having the Union Jack on their flag because of its connections to colonialism. New Zealand actually had a national vote in 2016 to decide if they should keep their current flag or switch to a new flag. Just over half of the voters chose to keep the current flag.

Sources: New World Encyclopedia https://www.newworldencyclopedia.org/entry/flag, Wikipedia https://en.wikipedia.org/wiki/Flag, and New Zealand History https://nzhistory.govt.nz/politics/flags-of-new-zealand)

Choose one of the following questions to discuss with your group:

1. Do you think countries should change their flags if the design has connections to colonialism or other historical oppression? Why or why not?

2. Do you think a vote is a good way to decide on a flag? Why or why not?

Flags

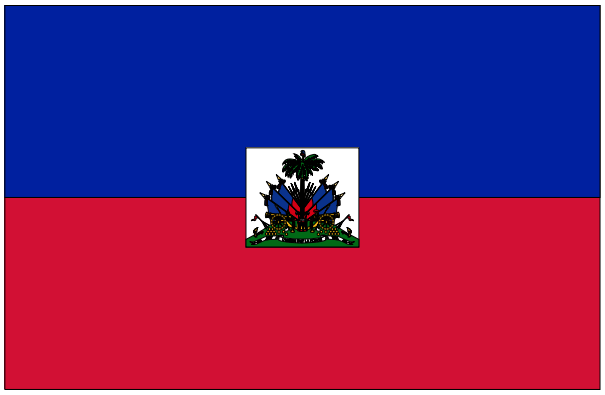

Haiti

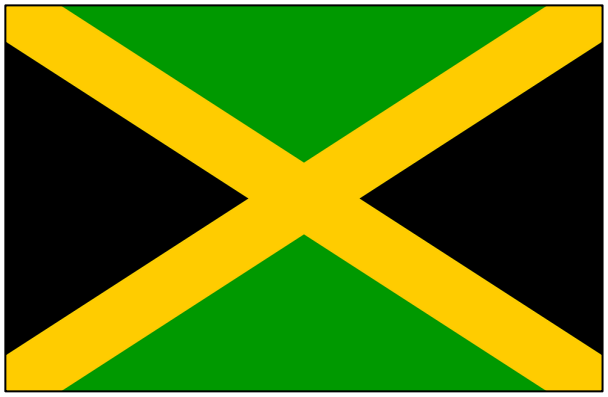

Jamaica

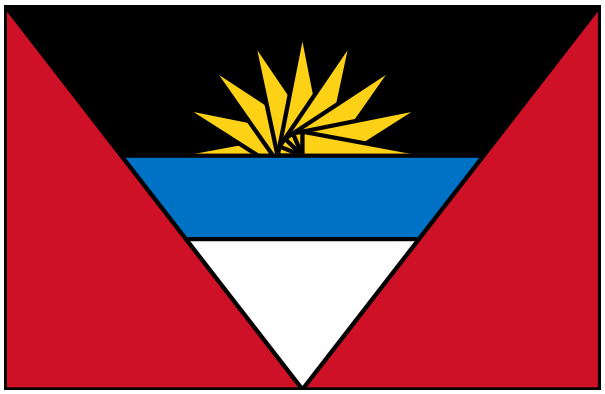

Antigua

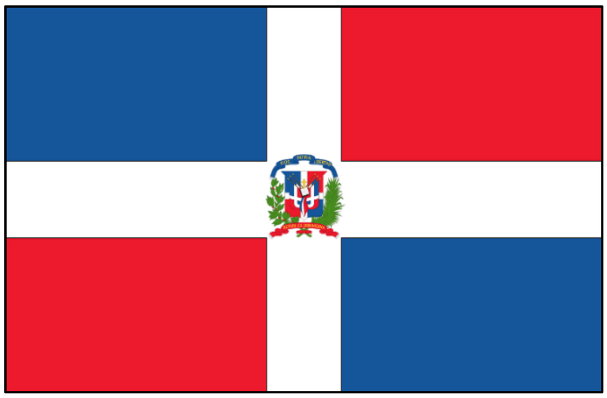

Dominican Republic

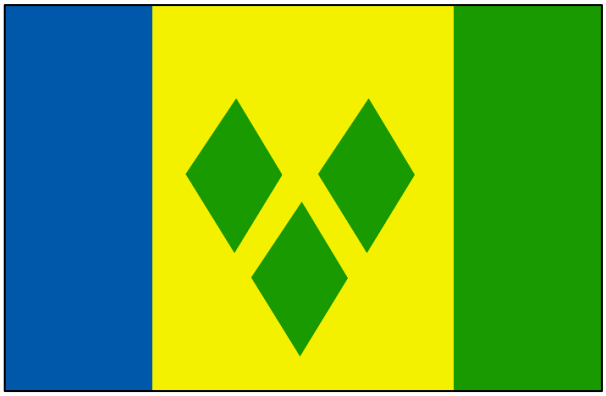

St. Vincent

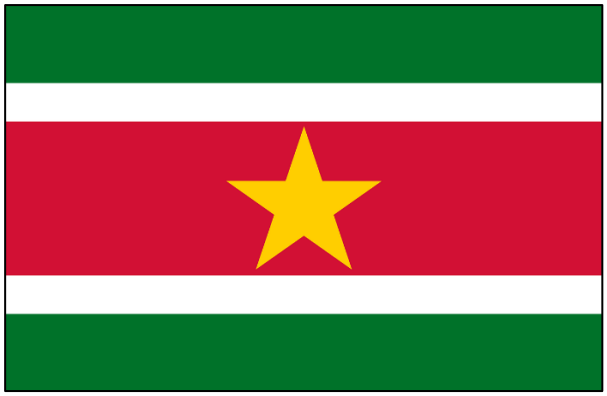

Suriname

U.S. Flag Review

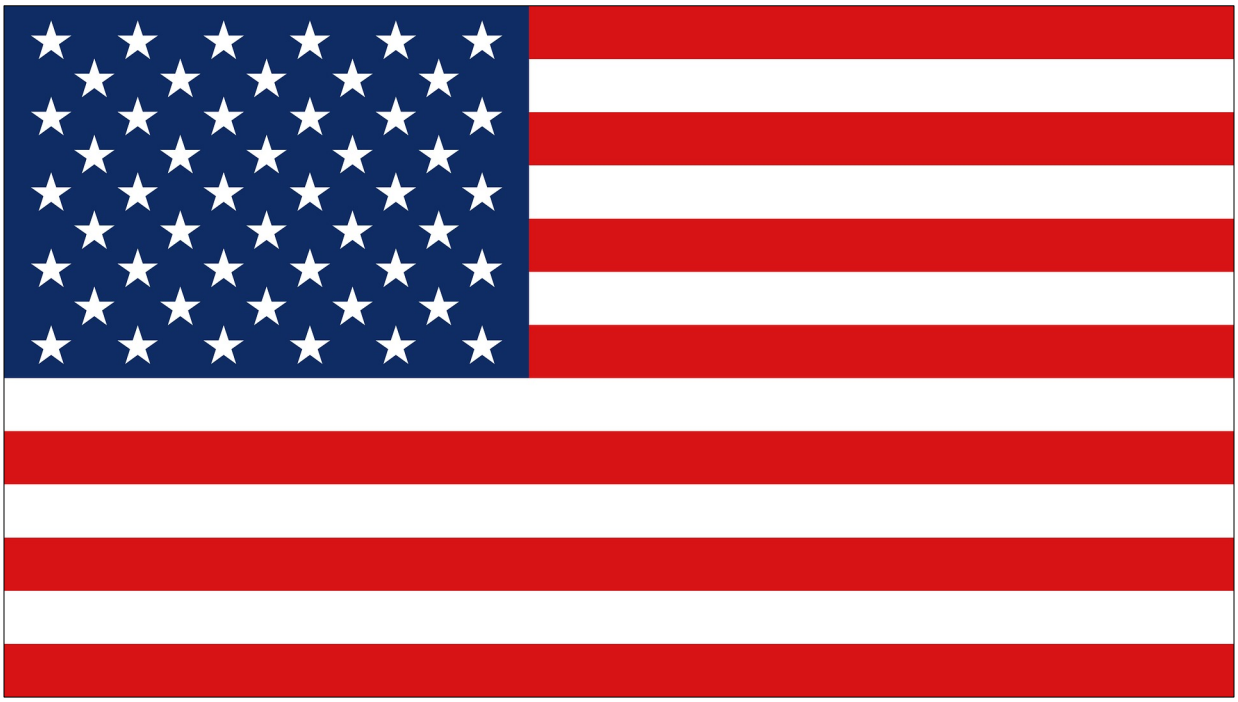

What shapes do you see in this flag?

What types of angles do you see?

Do you see any parallel lines?

Are there any lines of symmetry?

Shapes with More Sides

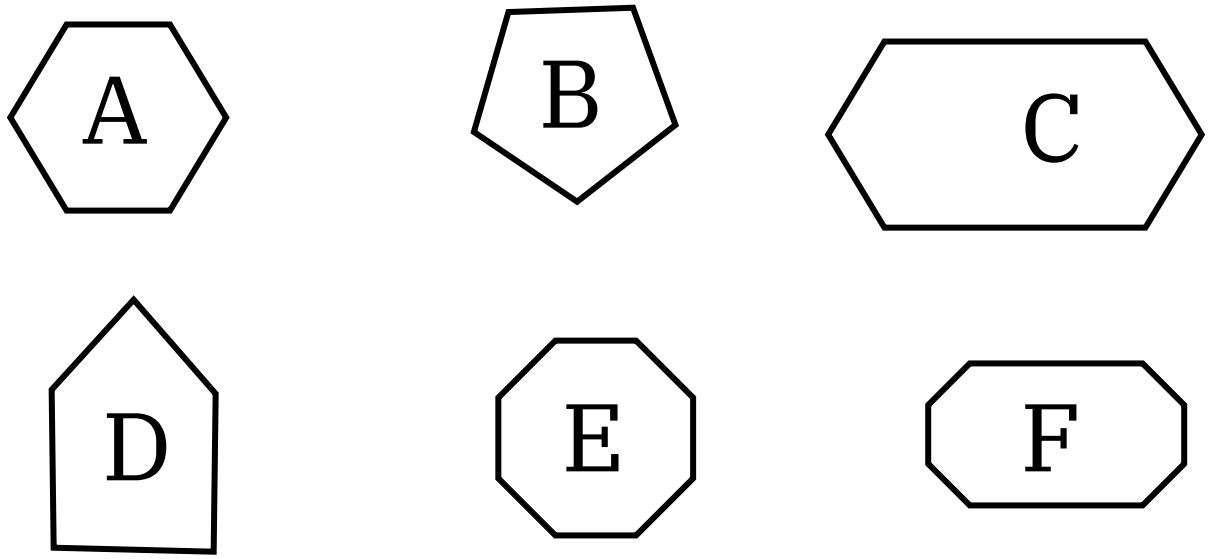

A <u>pentagon</u> has 5 sides and 5 angles. Which of the shapes above are pentagons?	A <u>hexagon</u> has 6 sides and 6 angles. Which of the shapes above are hexagons?	An <u>octagon</u> has 8 sides and 8 angles. Which of the shapes above are octagons?
Where have you seen a pentagon in real life?	Where have you seen a hexagon in real life?	Where have you seen an octagon in real life?

Shapes with More Sides: Examples

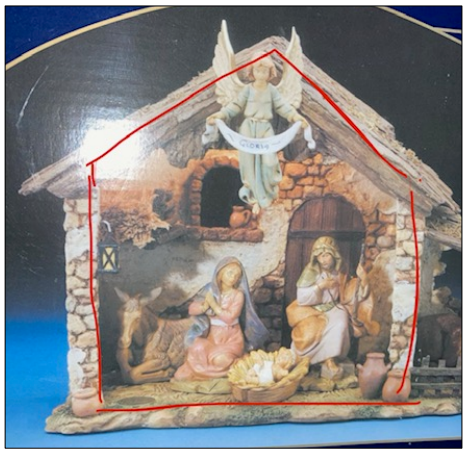

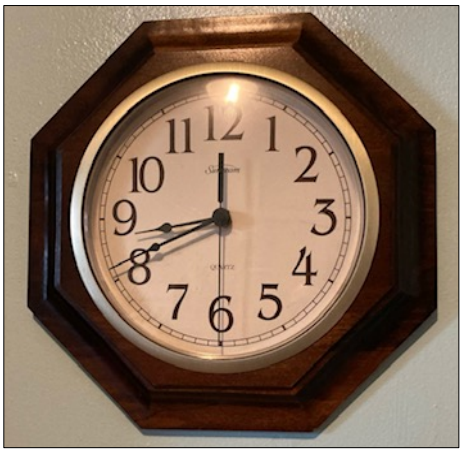

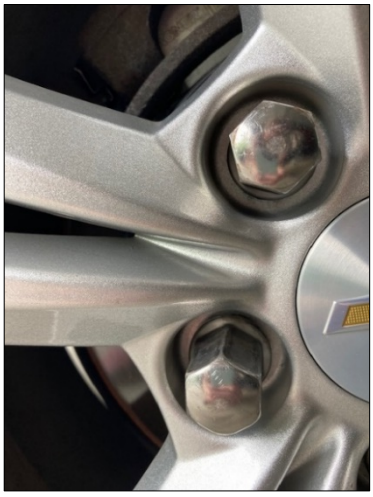

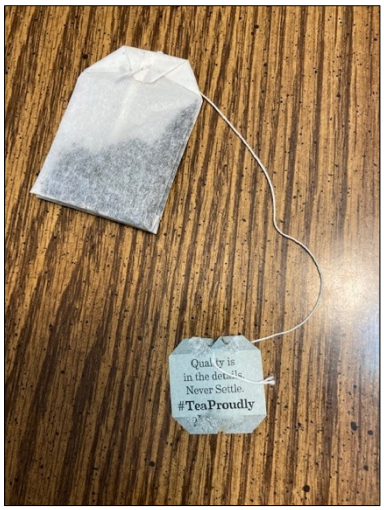

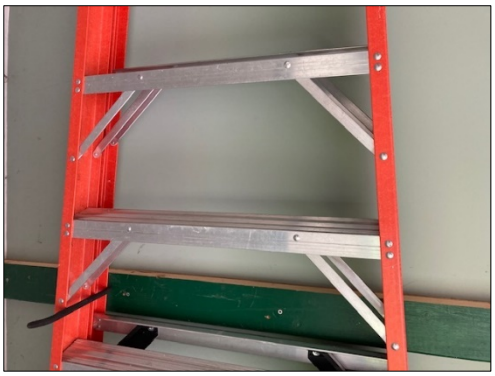

Road Signs

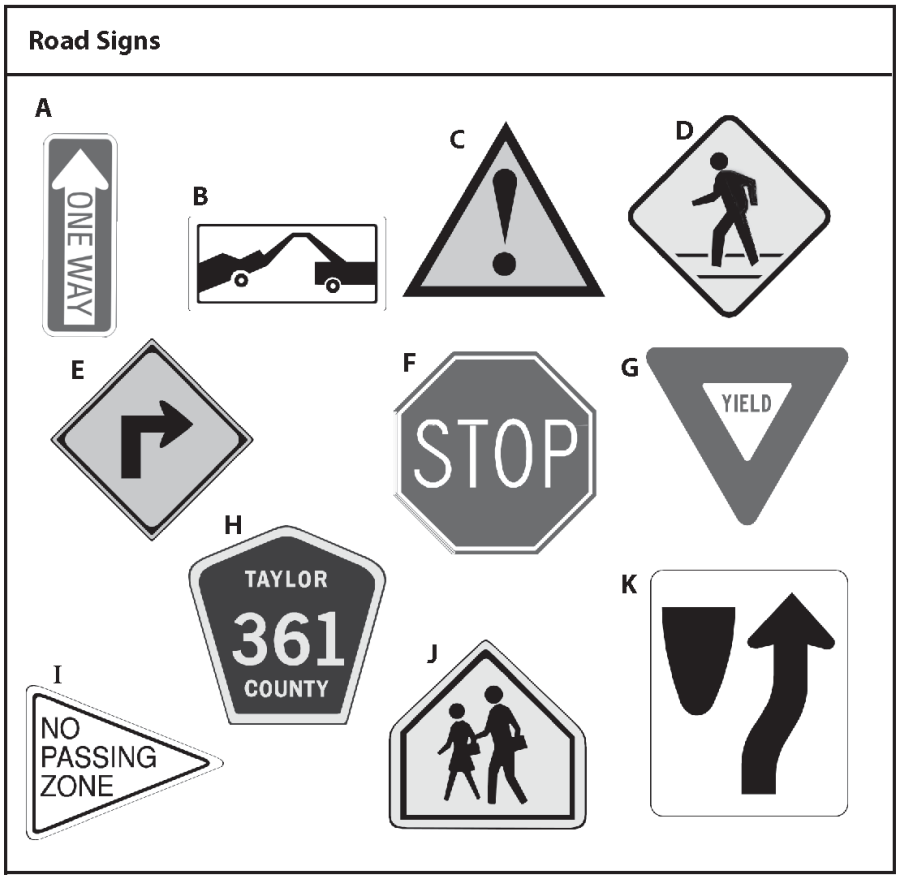

Write the letters of the road signs that have each shape.

Square

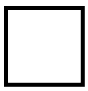

Rectangle

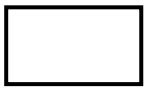

Triangle

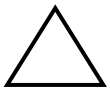

Octagon

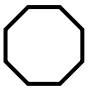

Pentagon

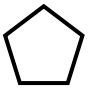

Source: EMPower *Over, Around, and Within*, Student Book, p. 14

Square

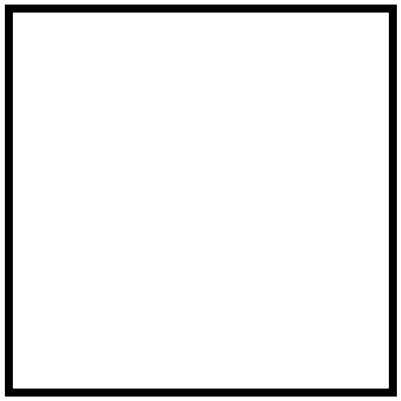

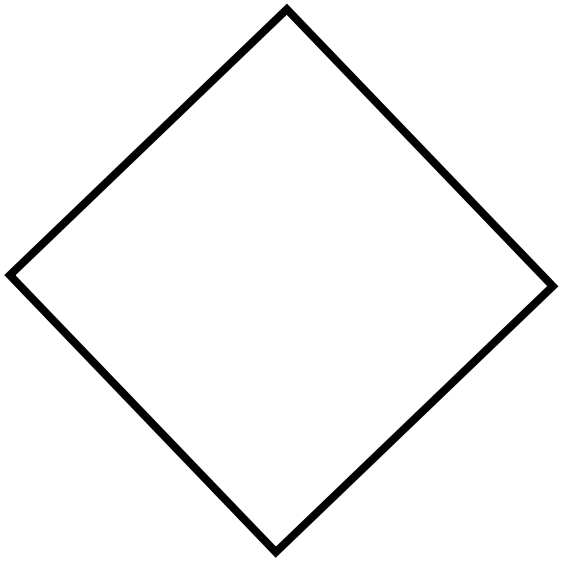

Rhombus

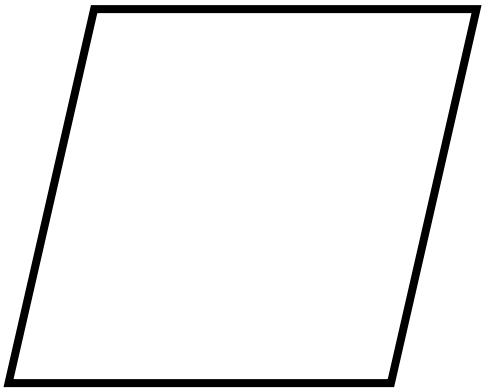

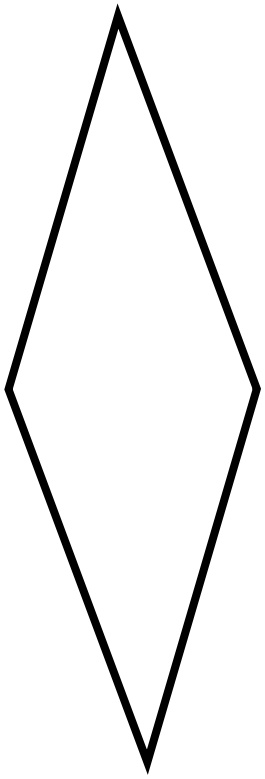

Compare Shapes

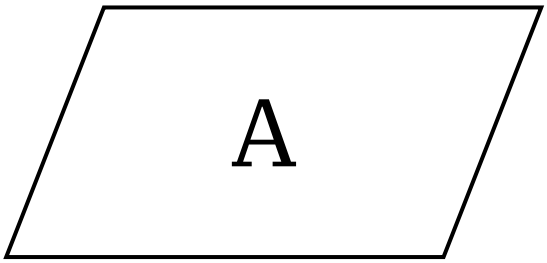

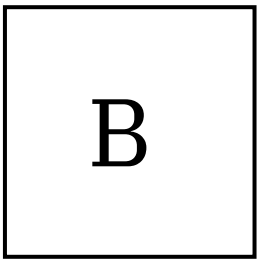

How are these two shapes alike?

How are they different?

How would you describe the angles in each shape?

Source: EMPower *Over, Around, and Within*, Student Book, p. 14

Shape Scavenger Hunt

Look around your home. Where do you see…

Squares	Rectangles
Triangles	Right angles
Parallel Lines	Symmetry

Sort Shapes

Study Strategy

1.

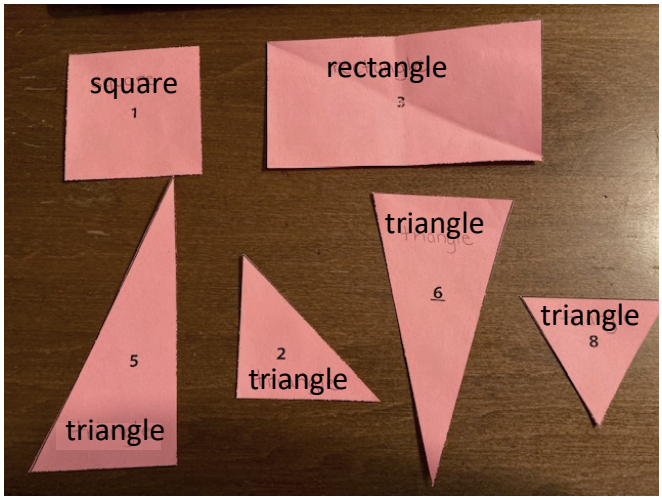

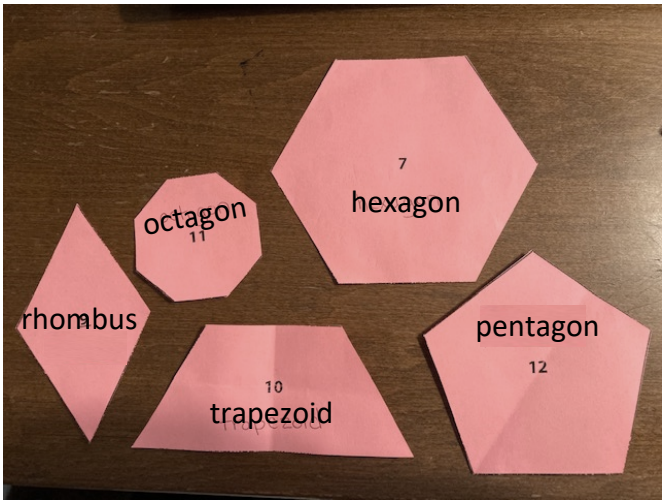

Label the shapes in your Shape Set with the name of each shape.

2.

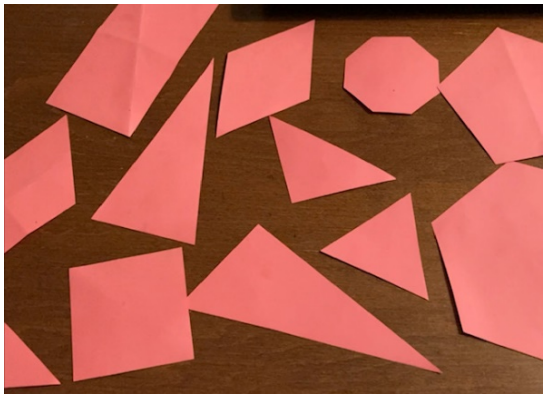

Turn the shapes over so that the names are facing down.

   Can you find the

   - triangles?
   - square?
   - rectangles?
   - trapezoid?
   - rhombus?

3.

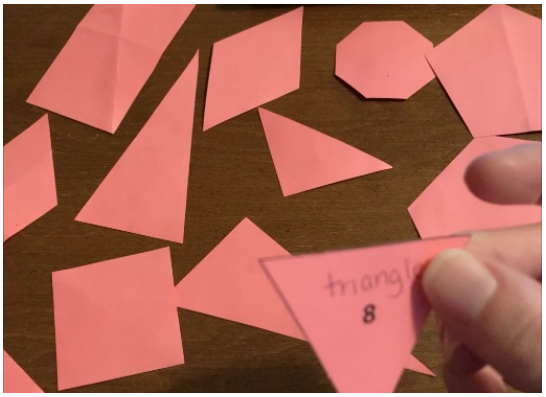

Check each one by flipping it over to see if you are correct.

Common Shapes Review

	Name of shape	Describe it	Where do you see this shape?
A	Square 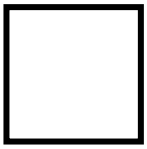		
B	Rectangle 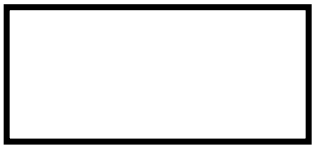		
C	Triangle 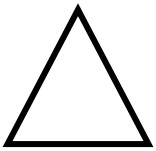		
D	Trapezoid 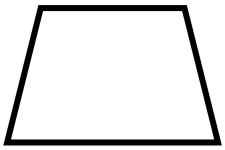		

	Name of Shape	Describe it	Where do you see this shape?
E	Pentagon 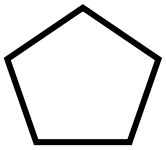		
F	Rhombus 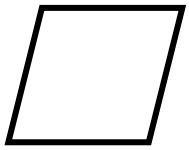		
G	Hexagon 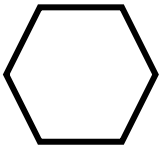		
H	Octagon 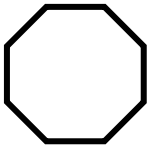		

Is It a Rectangle?

A rectangle is a shape with four sides and four right angles.

The opposite sides are equal length.

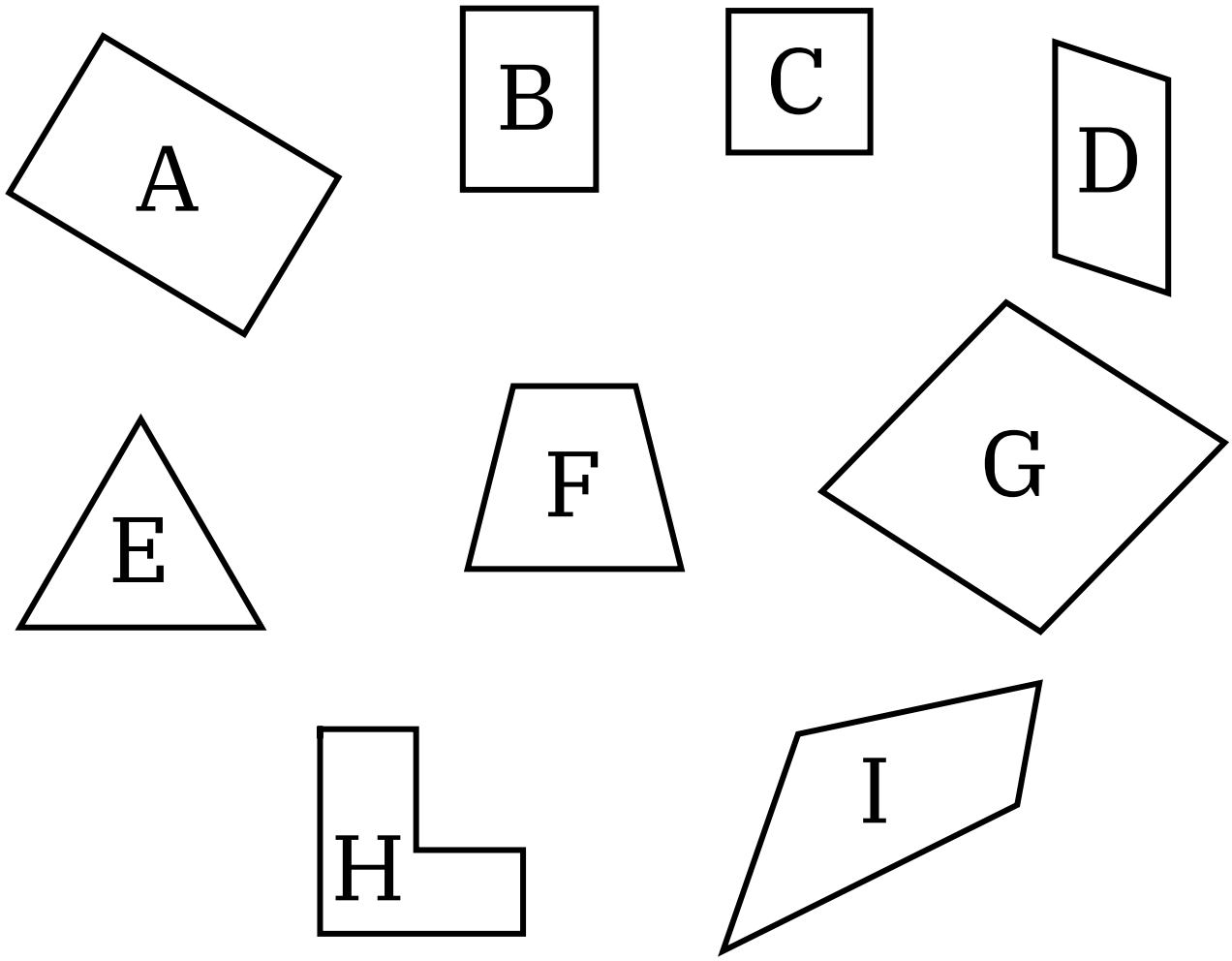

For each shape, decide if it is a rectangle. Check three things:

1. Does it have four sides?
2. Does it have four right angles?
3. Are the opposite sides equal length?

Design Challenge

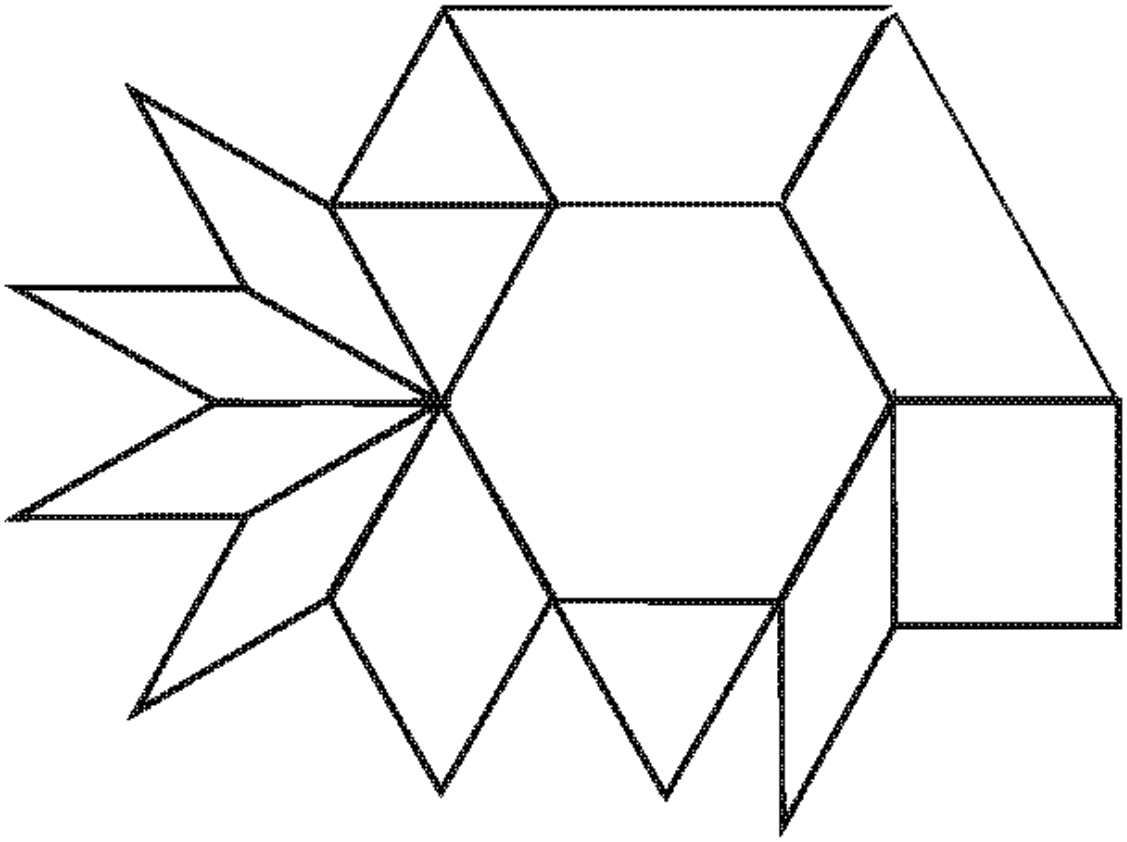

Source: EMPower *Over, Around, and Within*, Student Book, p. 18

Geometry Quiz

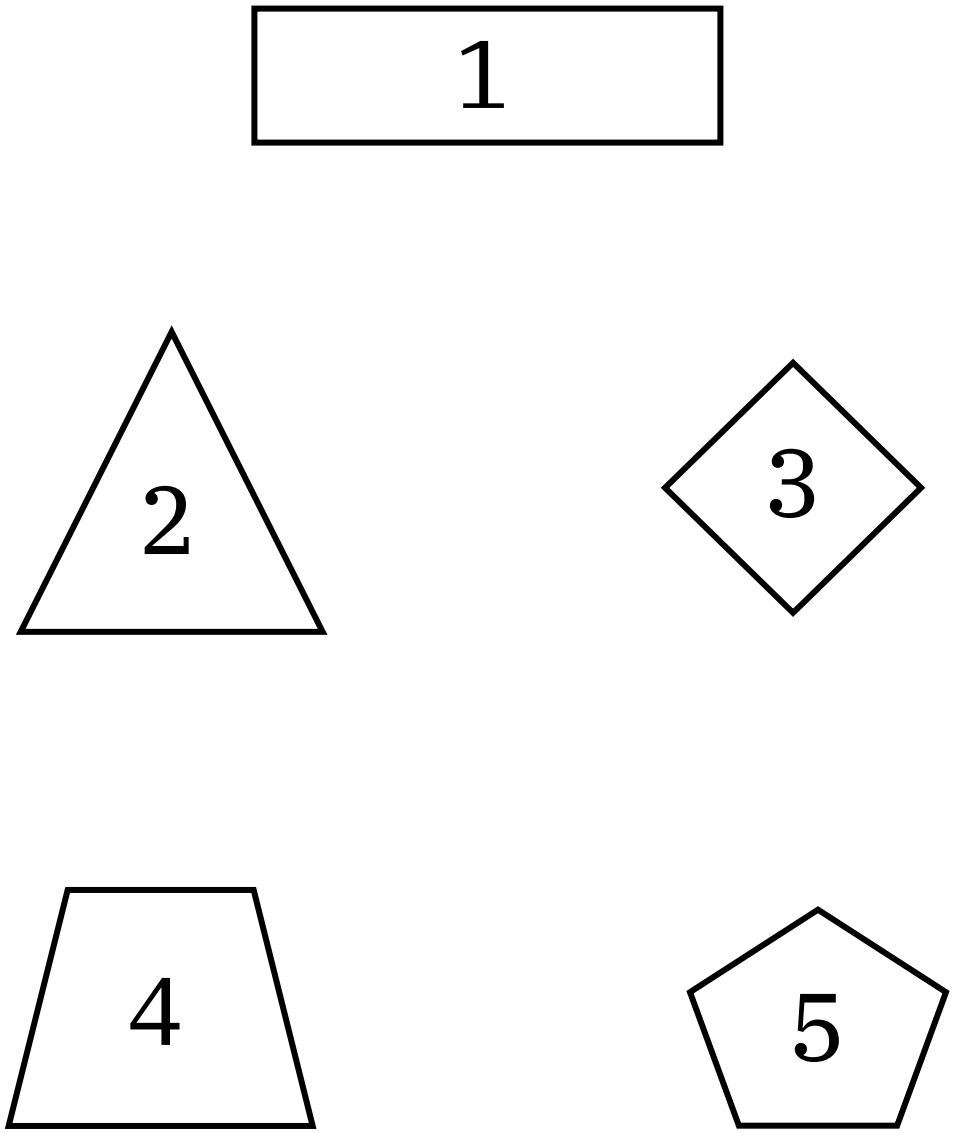

Square Dot Paper – Large

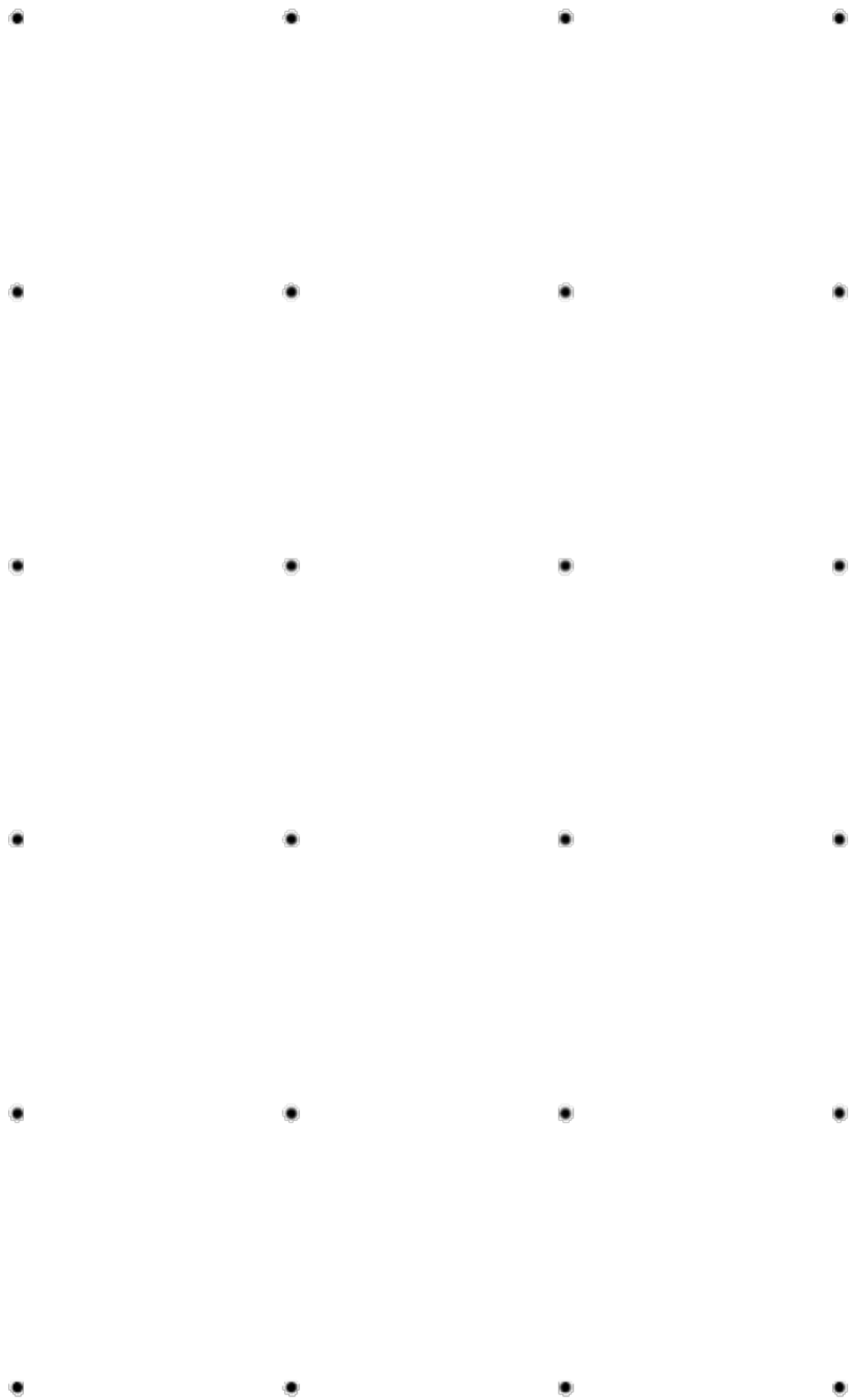

Square Dot Paper – Large

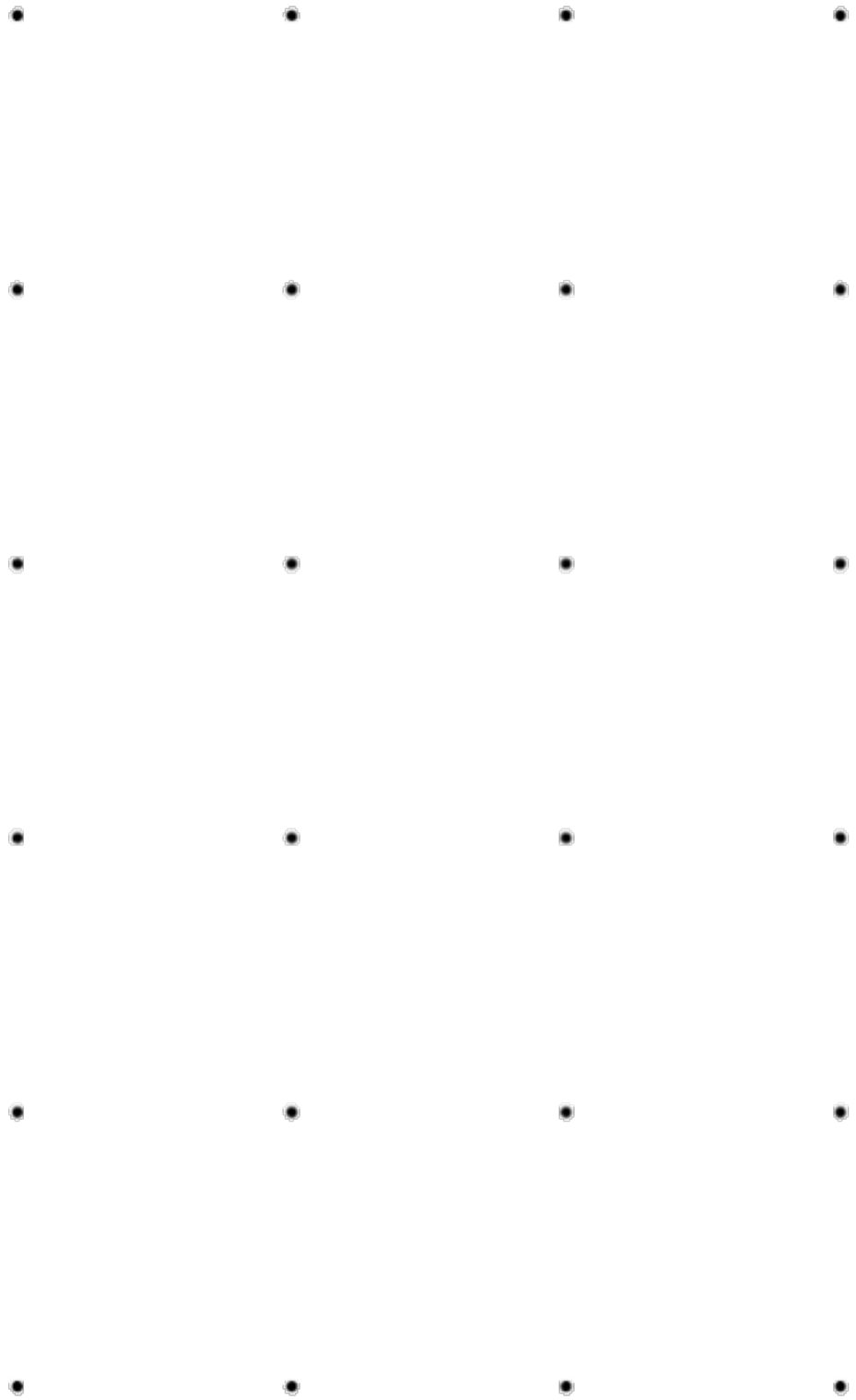

Square Dot Paper – Small

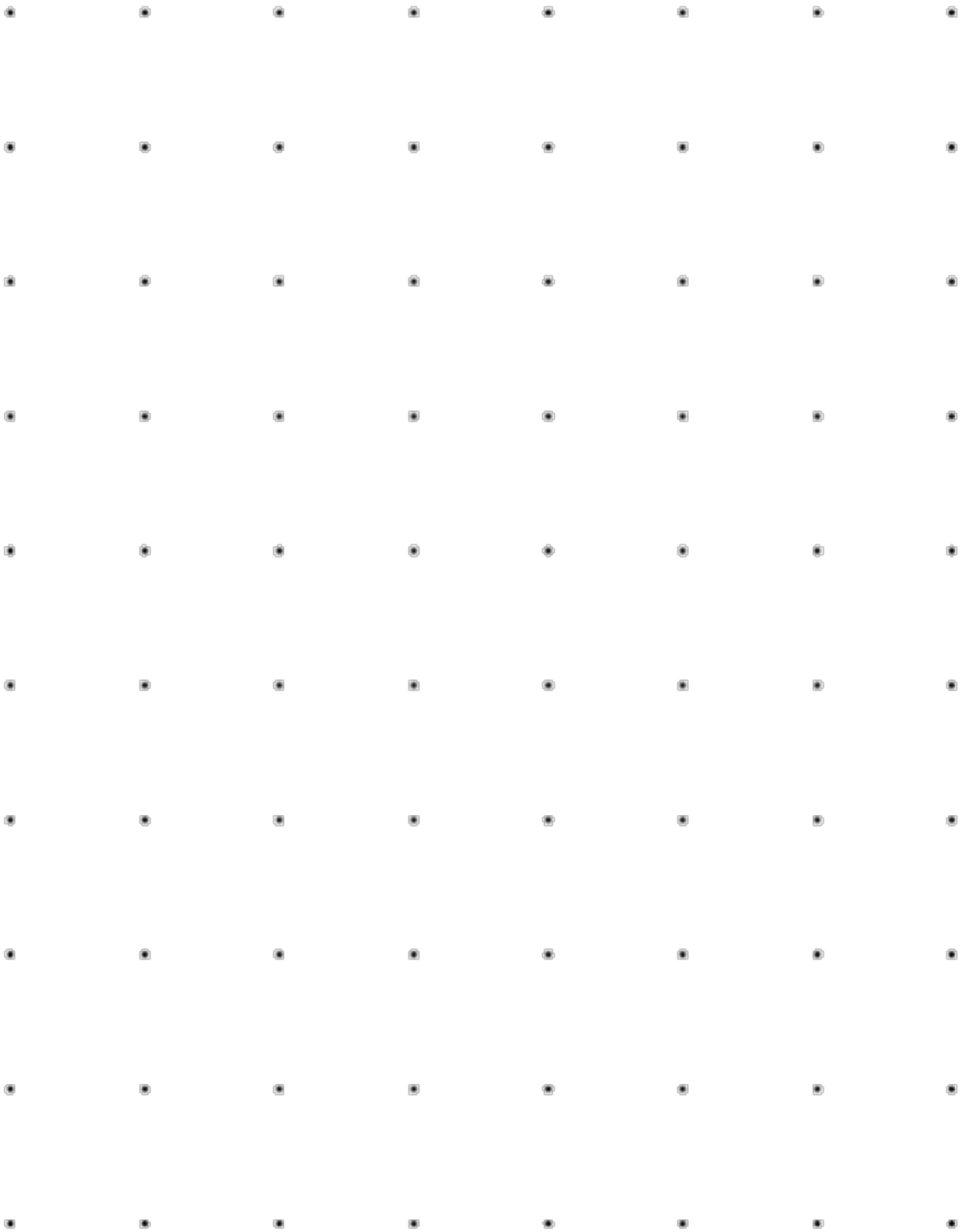

Square Dot Paper – Small

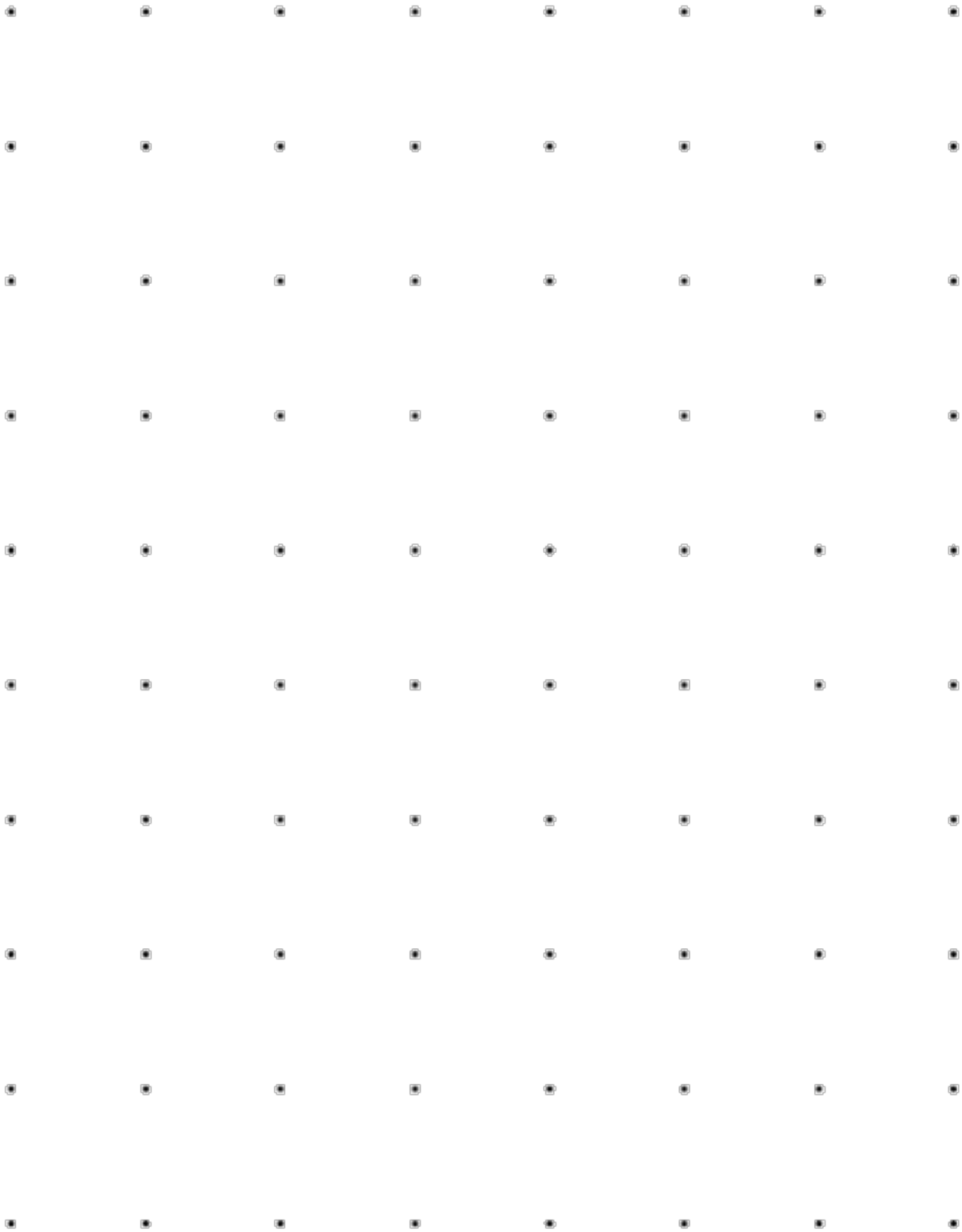

Triangle Dot Paper – Large

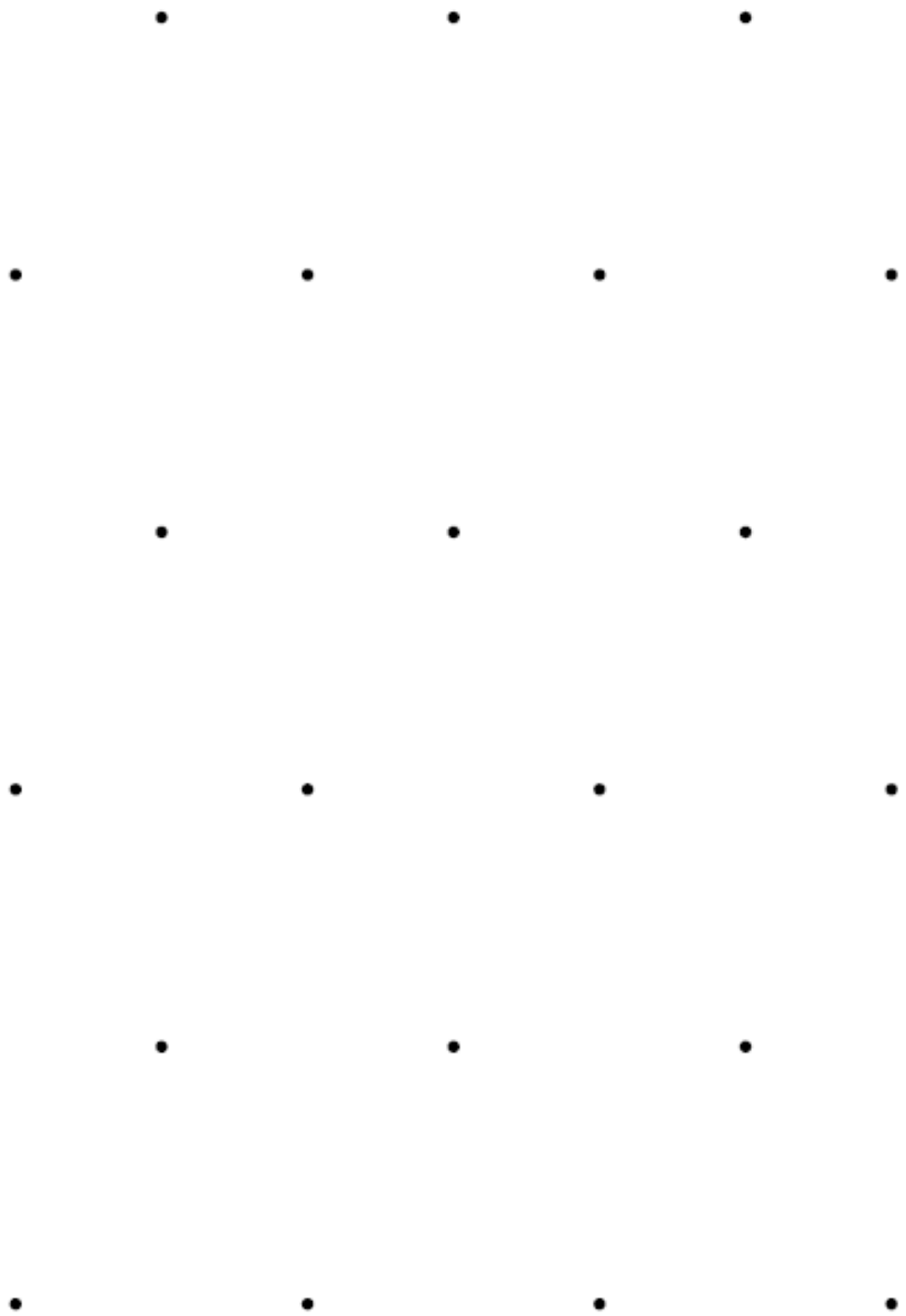

Triangle Dot Paper – Large

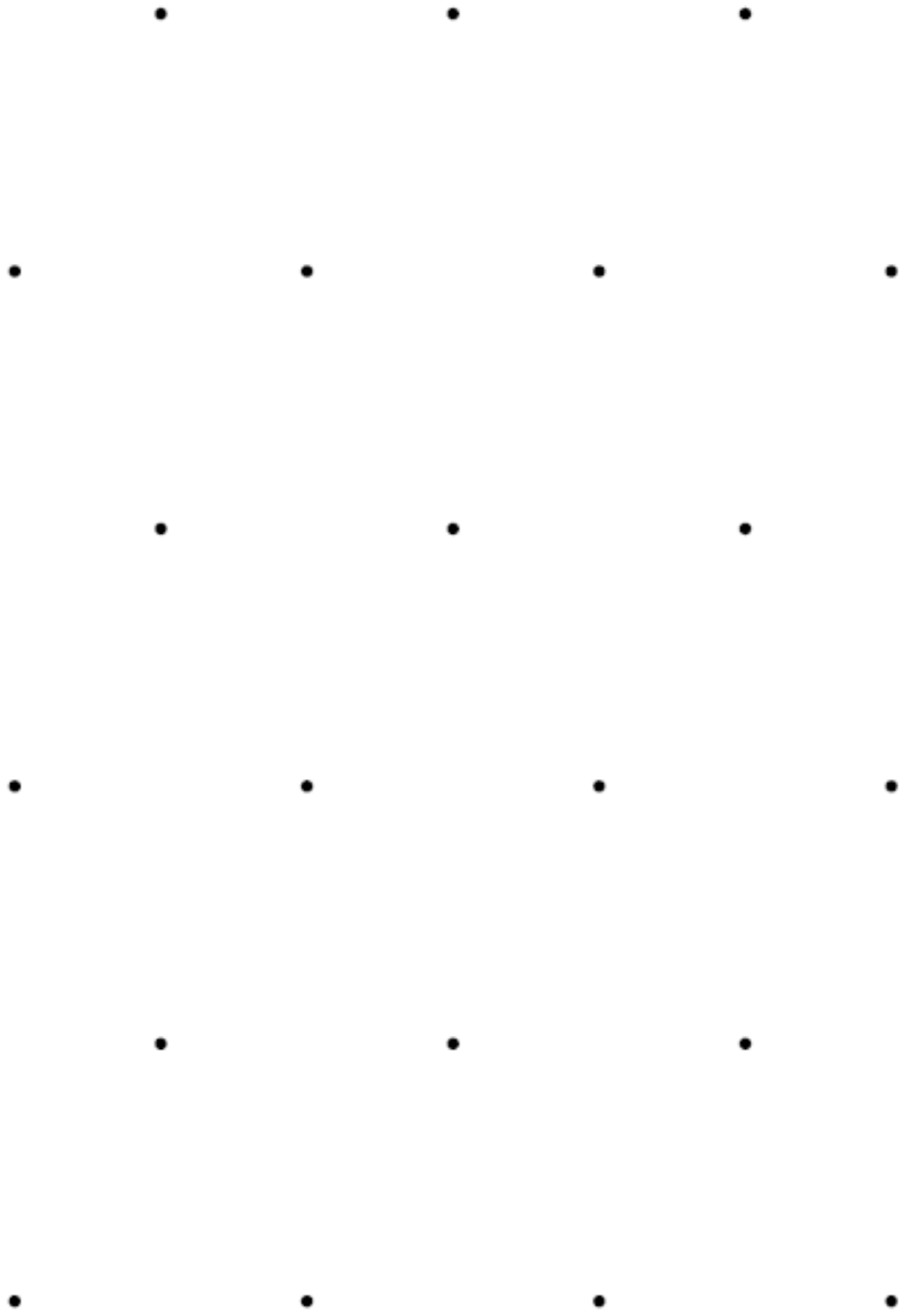

Triangle Dot Paper – Small

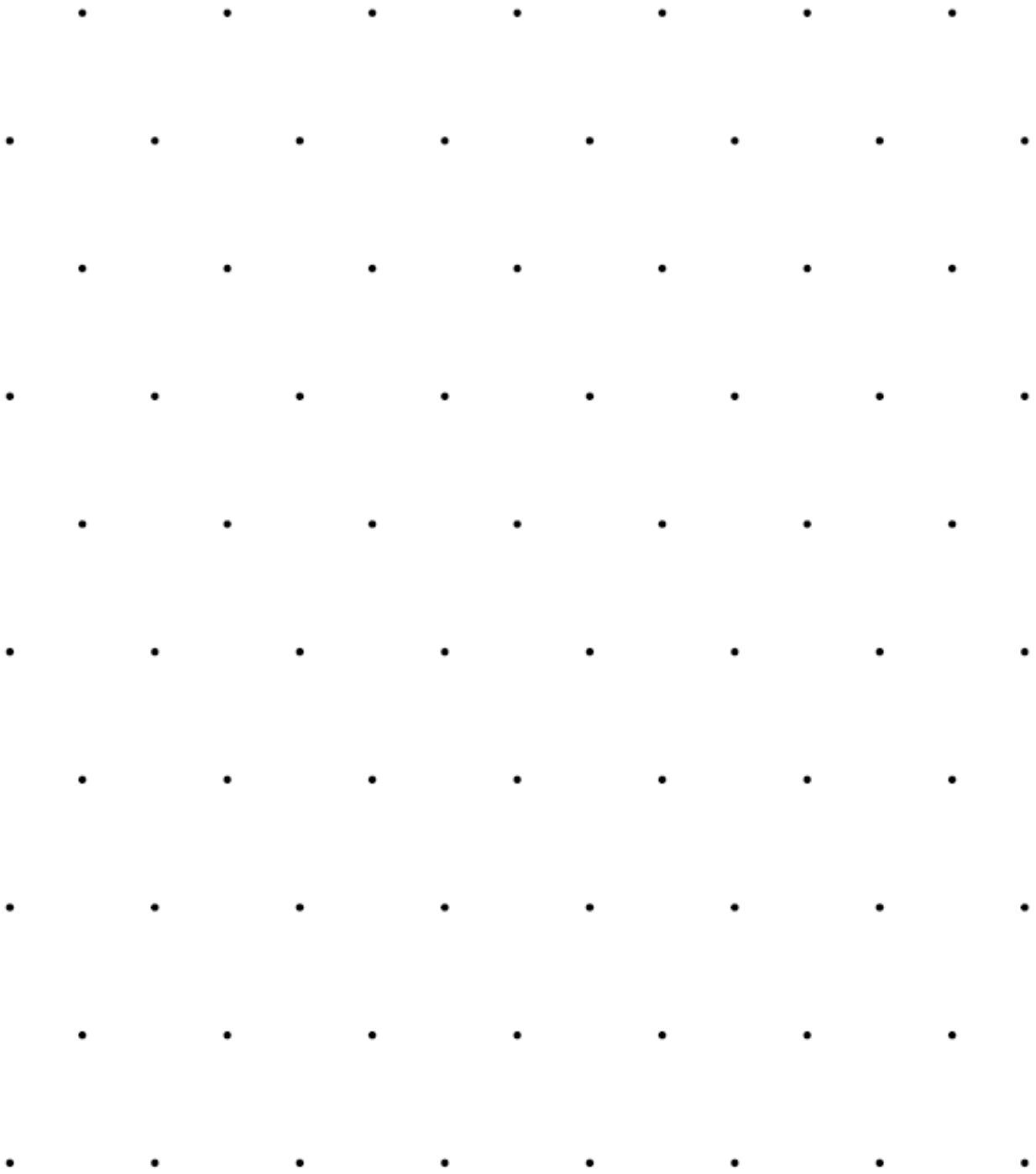

Triangle Dot Paper – Small

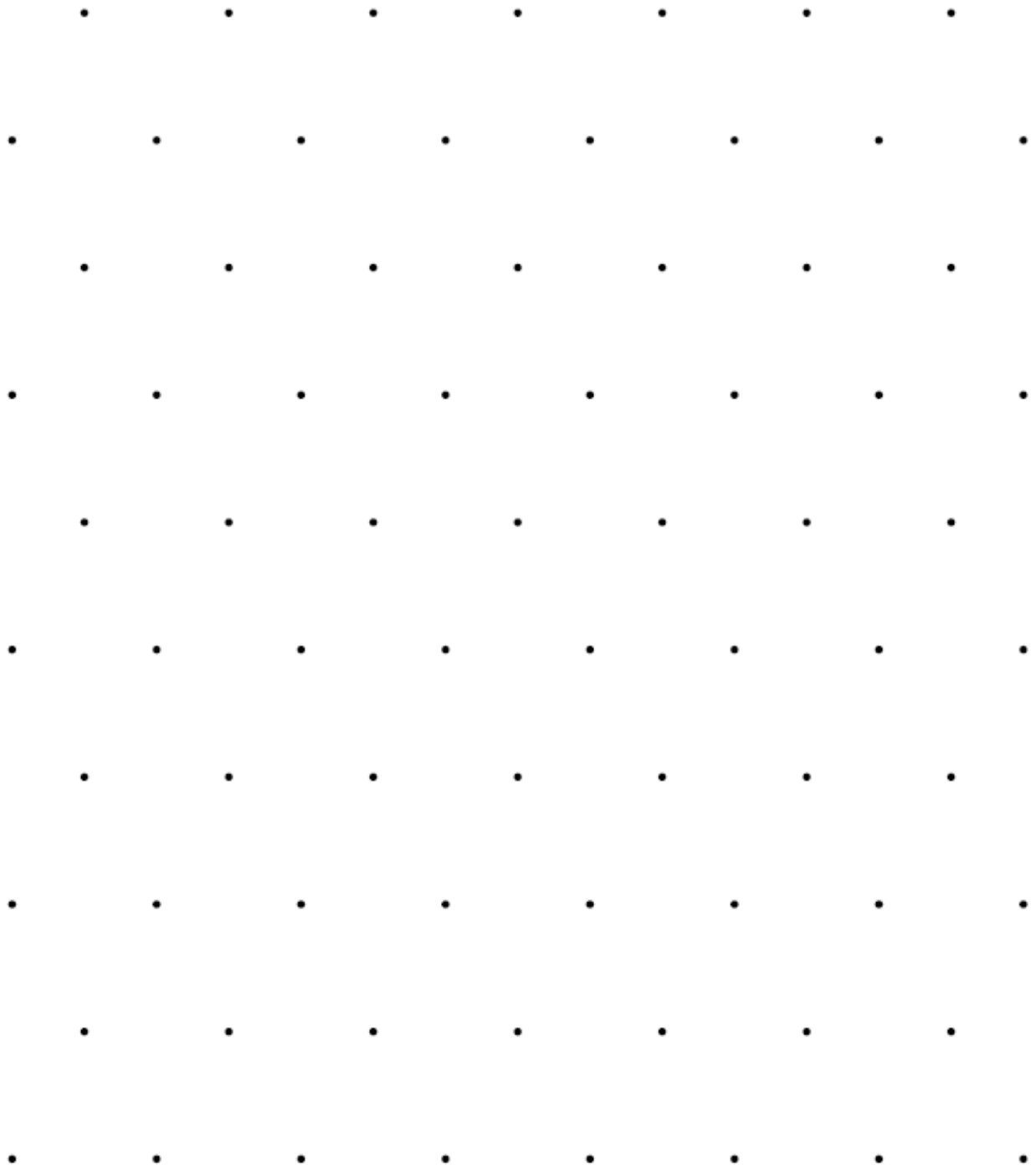